Homework and Remembering

HOUGHTON MIFFLIN HARCOURT

MATH Expressions

Common Core

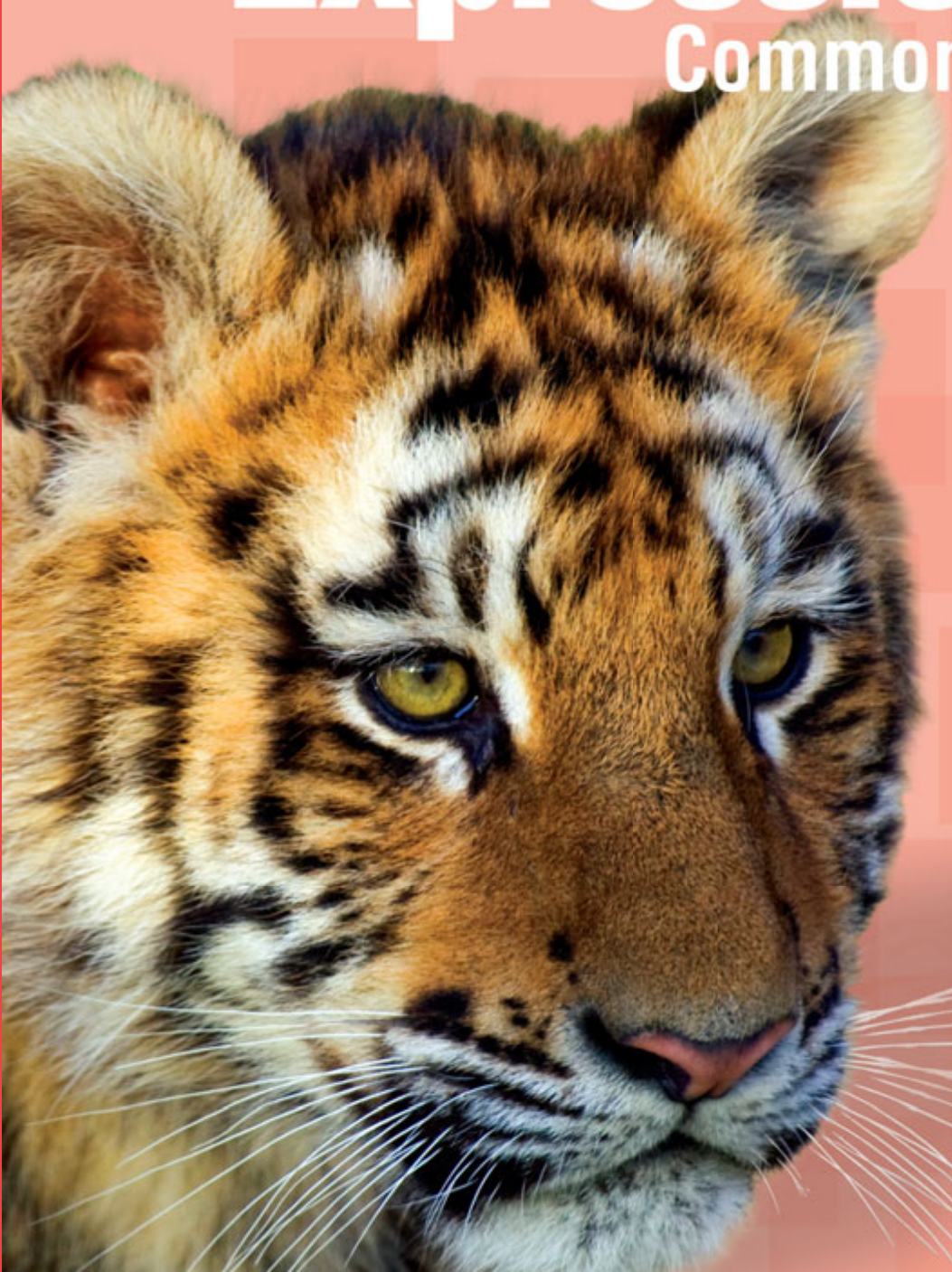

GRADE 2

Volume 1

Cover Credit: (Tiger) ©Matteo Colombo/Getty Images

Copyright © by Houghton Mifflin Harcourt Publishing Company

All rights reserved. No part of this work may be reproduced or transmitted in any form or by any means, electronic or mechanical, including photocopying or recording, or by any information storage and retrieval system, without the prior written permission of the copyright owner unless such copying is expressly permitted by federal copyright law. Requests for permission to make copies of any part of the work should be addressed to Houghton Mifflin Harcourt Publishing Company, Attn: Contracts, Copyrights, and Licensing, 9400 South Park Center Loop, Orlando, Florida 32819-8647.

Printed in the U.S.A.

ISBN: 978-0-547-82421-5

1 2 3 4 5 6 7 8 9 10 XXXX 21 20 19 18 17 16 15 14 13 12

4500000000 B C D E F G

If you have received these materials as examination copies free of charge, Houghton Mifflin Harcourt Publishing Company retains title to the materials and they may not be resold. Resale of examination copies is strictly prohibited.

Possession of this publication in print format does not entitle users to convert this publication, or any portion of it, into electronic format.

1-1 Homework

Name _____

1.

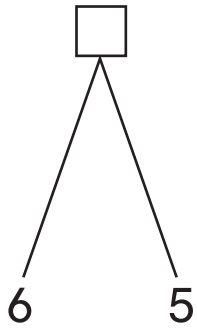

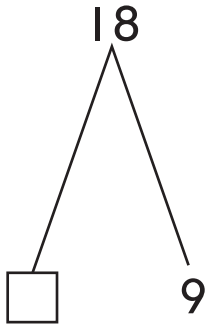

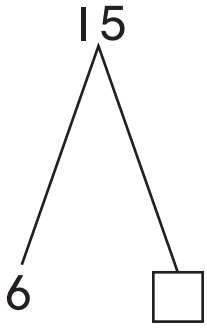

Write two equations for each Math Mountain.

_____ _____ _____

_____ _____ _____

2. Draw a Math Mountain and write one more equation.

$5 + 8 = \square$ $17 - 8 = \square$ $7 + \square = 12$

_____ _____ _____

© Houghton Mifflin Harcourt Publishing Company

1-1 Name

Remembering

Add.

1. $4 + 5 =$ ☐ $0 + 8 =$ ☐ $3 + 2 =$ ☐

2. $1 + 7 =$ ☐ $7 + 2 =$ ☐ $2 + 1 =$ ☐

3. $6 + 7 =$ ☐ $2 + 9 =$ ☐ $7 + 7 =$ ☐

4. $8 + 9 =$ ☐ $4 + 7 =$ ☐ $1 + 9 =$ ☐

Subtract.

5. $8 - 5 =$ ☐ $5 - 5 =$ ☐ $4 - 1 =$ ☐

6. $6 - 2 =$ ☐ $9 - 6 =$ ☐ $5 - 3 =$ ☐

7. $14 - 7 =$ ☐ $5 - 0 =$ ☐ $18 - 9 =$ ☐

8. $16 - 9 =$ ☐ $14 - 6 =$ ☐ $15 - 8 =$ ☐

9. **Stretch Your Thinking** The yard sale records got wet. Write the numbers that should be in the table.

Item	Number Sold Each Day		
	Saturday	Sunday	Total
Birdhouse	1	6	
Potholder	4		9
Picture Frame	2		10

© Houghton Mifflin Harcourt Publishing Company

1-2 Name

Homework

1.

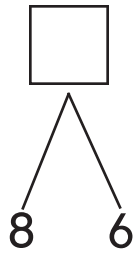

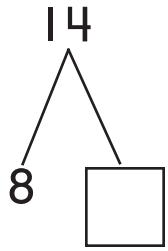

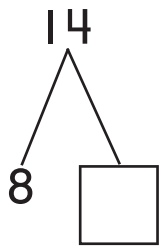

Complete the Math Mountains and equations.

$8 + 6 = \square$ $\quad$ $8 + \square = 14$ $\quad$ $14 - 8 = \square$

2. **Create and Solve** Write and solve a word problem for one of the equations above.

3. **Draw a Picture and Explain** Draw two different Math Mountains with a total of 12. Explain why you can make two different Math Mountains.

© Houghton Mifflin Harcourt Publishing Company

1-2 Name

Remembering

Add.

1. $2 + 6 =$ ☐ $5 + 1 =$ ☐ $8 + 1 =$ ☐

2. $8 + 7 =$ ☐ $7 + 5 =$ ☐ $8 + 8 =$ ☐

Subtract.

3. $9 - 3 =$ ☐ $4 - 2 =$ ☐ $8 - 1 =$ ☐

4. $12 - 8 =$ ☐ $16 - 9 =$ ☐ $15 - 8 =$ ☐

5.

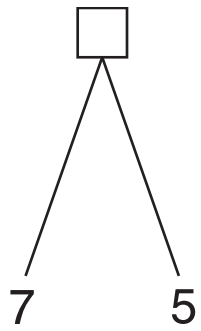

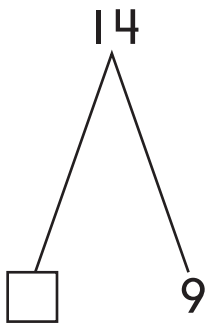

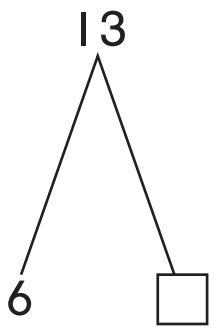

Write two equations for each Math Mountain.

_____ _____ _____

_____ _____ _____

6.

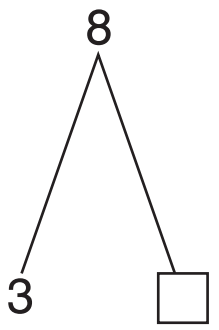

Stretch Your Thinking Write four equations for this Math Mountain.

_____ _____

_____ _____

© Houghton Mifflin Harcourt Publishing Company

1-3

Homework

Name _____

Make a ten to find the total.

1. $3 + 8 =$ ☐ $4 + 8 =$ ☐ $4 + 9 =$ ☐

2. $8 + 6 =$ ☐ $9 + 5 =$ ☐ $8 + 5 =$ ☐

3. $6 + 7 =$ ☐ $7 + 7 =$ ☐ $7 + 5 =$ ☐

4. $2 + 9 =$ ☐ $5 + 7 =$ ☐ $9 + 2 =$ ☐

5. $3 + 9 =$ ☐ $8 + 9 =$ ☐ $4 + 7 =$ ☐

6. $9 + 8 =$ ☐ $7 + 6 =$ ☐ $5 + 9 =$ ☐

7. $6 + 9 =$ ☐ $6 + 6 =$ ☐ $5 + 6 =$ ☐

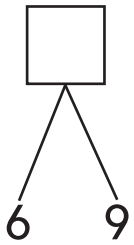

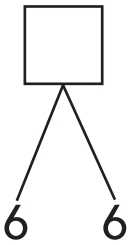

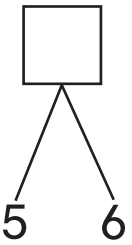

8. **Critical Thinking** Explain how to make a ten to find $8 + 6$.

_____

_____

© Houghton Mifflin Harcourt Publishing Company

1-3 Name

Remembering

Add.

1.

4	5	7	8	7	9
+ 7	+ 6	+ 8	+ 6	+ 7	+ 5

Subtract.

2.

13	12	17	14	15	16
− 8	− 7	− 9	− 6	− 7	− 8

3.

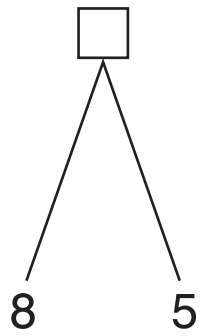

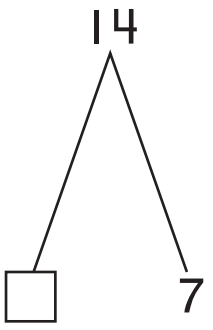

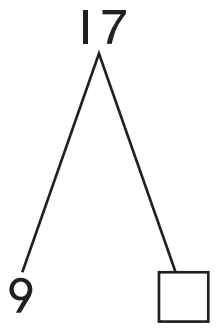

Write two equations for each Math Mountain.

_____ _____ _____

_____ _____ _____

4. **Stretch Your Thinking** Write four different Math Mountains with a total of 11.

© Houghton Mifflin Harcourt Publishing Company

1-4 **Homework** Name _____

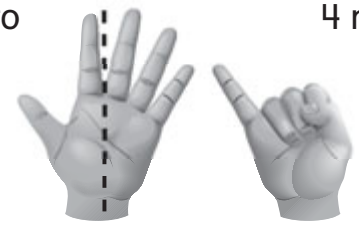

$8 + \boxed{6} = 14$ **or** $14 - 8 = \boxed{6}$

Already **8** 9 10 + 4 more

6

or **8** + 2 + 4 = 14

or **8** 10 + 4

Already **8**

2 more to 10

4 more to 14

Find the unknown addend (unknown partner).

1. $5 + \square = 12$	$15 - 8 = \square$	$8 + \square = 16$
2. $7 + \square = 16$	$13 - 4 = \square$	$9 + \square = 12$
3. $3 + \square = 12$	$11 - 2 = \square$	$7 + \square = 13$
4. $9 + \square = 15$	$14 - 8 = \square$	$17 - 9 = \square$
5. $8 + \square = 12$	$16 - 8 = \square$	$16 - 7 = \square$
6. $5 + \square = 13$	$18 - 9 = \square$	$12 - 7 = \square$
7. $4 + \square = 12$	$11 - 4 = \square$	$12 - 9 = \square$

8. Explain Your Thinking Choose one equation above. Explain how you can make a ten to find the partner.

_____

© Houghton Mifflin Harcourt Publishing Company

1-4 Name _____

Remembering

Add.

1.

6	7	8	9	6	5
+ 9	+ 6	+ 8	+ 7	+ 8	+ 8

Subtract.

2.

11	15	18	13	16	14
− 3	− 8	− 9	− 4	− 9	− 7

3.

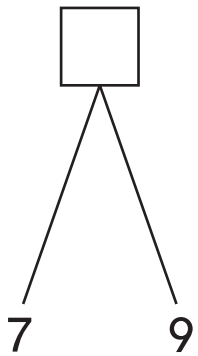

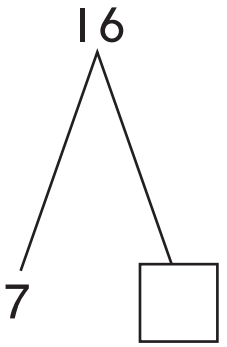

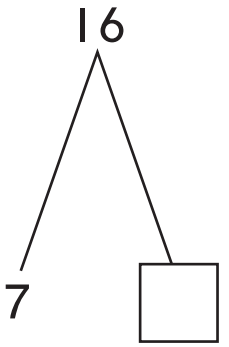

Complete the Math Mountains and equations.

7 + 9 = ☐ 7 + ☐ = 16 16 − 7 = ☐

Make a ten to find the total.

4. 4 + 8 = ☐ 8 + 9 = ☐ 8 + 8 = ☐

5. **Stretch Your Thinking** Which problem is easiest to solve using the make-a-ten strategy? Explain why.

4 + 5 = ☐ 6 + 5 = ☐ 9 + 5 = ☐

_____

_____

© Houghton Mifflin Harcourt Publishing Company

1-5

Homework

Name _____

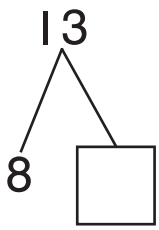

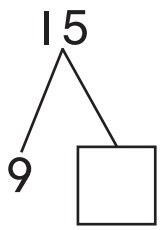

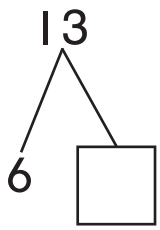

Write the unknown addend (partner).

1. $6 + \square = 15$	$17 - 8 = \square$	$3 + \square = 11$
2. $9 + \square = 17$	$12 - 6 = \square$	$9 + \square = 12$
3. $5 + \square = 11$	$12 - 4 = \square$	$7 + \square = 12$
4. $8 + \square = 13$	$15 - 7 = \square$	$5 + \square = 14$
5. $7 + \square = 11$	$15 - 8 = \square$	$13 - 7 = \square$
6. $9 + \square = 14$	$13 - 5 = \square$	$11 - 6 = \square$
7. $5 + \square = 12$	$12 - 3 = \square$	$11 - 2 = \square$
8. $8 + \square = 13$	$15 - 9 = \square$	$13 - 6 = \square$

9.

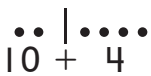

Critical Thinking Explain how the math drawing can help you solve $8 + \square = 14$.

Already **8**

_____

_____

© Houghton Mifflin Harcourt Publishing Company

Name _____

Remembering

Add.

1.

8	6	7	7	6	8
+ 5	+ 5	+ 7	+ 8	+ 7	+ 9

Subtract.

2.

16	15	18	12	11	13
− 8	− 9	− 9	− 8	− 7	− 5

3.

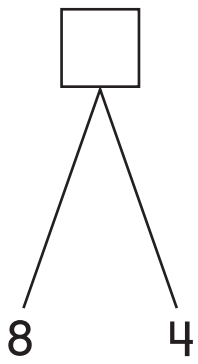

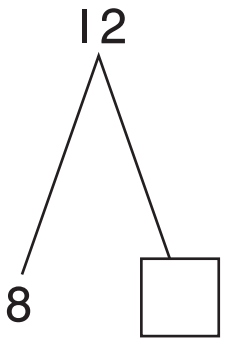

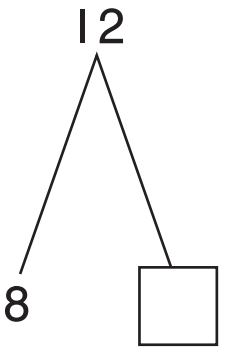

Complete the Math Mountains and equations.

$8 + 4 = \square$ $\quad$ $8 + \square = 12$ $\quad$ $12 - 8 = \square$

Find the unknown addend (unknown partner).

4. $5 + \square = 11$ $\quad$ $13 - 9 = \square$ $\quad$ $5 + \square = 13$

5. **Stretch Your Thinking** Draw a picture to help you solve $7 + \square = 12$.

© Houghton Mifflin Harcourt Publishing Company

1-6

Homework

Name _____

Draw lines to make pairs.
Write odd or even.

1. 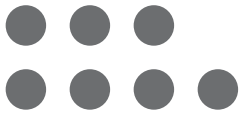

_____

2. 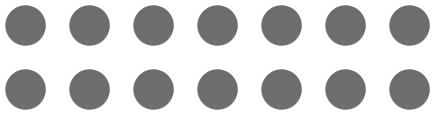

_____

3. 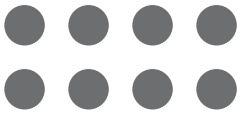

_____

4. 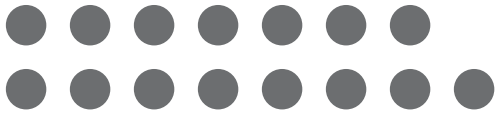

_____

Complete the addition doubles equation.

5. ☐ + ☐ = 18

6. ☐ + ☐ = 6

7. ☐ + ☐ = 10

8. ☐ + ☐ = 4

9. ☐ + ☐ = 8

10. ☐ + ☐ = 14

11. ☐ + ☐ = 16

12. ☐ + ☐ = 12

© Houghton Mifflin Harcourt Publishing Company

1-6 Name _____

Remembering

Add.

1.

7	6	9	7	6	3
+ 8	+ 5	+ 2	+ 5	+ 8	+ 8

Subtract.

2.

13	15	17	16	18	11
− 4	− 8	− 9	− 7	− 9	− 3

3. Draw a Math Mountain and write one more equation.

9 + 6 = ☐ 4 + 6 = ☐ 8 + 7 = ☐

_____ _____ _____

Make a ten to find the total.

4. 5 + 8 = ☐ 8 + 4 = ☐ 5 + 6 = ☐

5. **Stretch Your Thinking** Draw a Math Mountain that only uses two different numbers. Explain why.

_____

_____

© Houghton Mifflin Harcourt Publishing Company

1-7

Homework

Name _____

Add. Use doubles.

1. $7 + 5 = \square$ $7 + 7 = \square$ $8 + 9 = \square$

2. $9 + 9 = \square$ $9 + 11 = \square$ $8 + 8 = \square$

3. $8 + 7 = \square$ $6 + 5 = \square$ $7 + 8 = \square$

4. $6 + 4 = \square$ $7 + 9 = \square$ $9 + 7 = \square$

5. $7 + 6 = \square$ $5 + 5 = \square$ $6 + 8 = \square$

6. $6 + 6 = \square$ $6 + 7 = \square$ $8 + 6 = \square$

7. $8 + 10 = \square$ $5 + 6 = \square$ $9 + 10 = \square$

8. $9 + 8 = \square$ $10 + 9 = \square$ $5 + 7 = \square$

© Houghton Mifflin Harcourt Publishing Company

1-7 Name

Remembering

Add.

1.

4	8	7	9	6	8
+ 5	+ 3	+ 8	+ 0	+ 9	+ 5

Subtract.

2.

14	11	18	10	7	15
− 6	− 5	− 9	− 5	− 5	− 6

3. Complete the Math Mountains and equations.

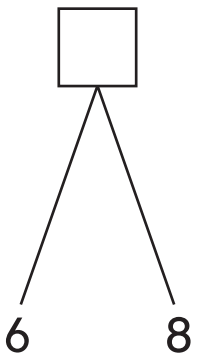

$6 + 8 = \square$

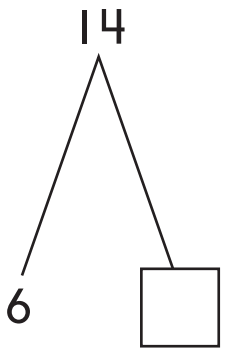

$6 + \square = 14$

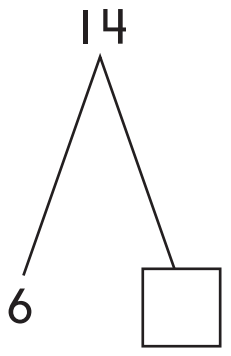

$14 - 6 = \square$

Write the unknown addend (partner).

4. $6 + \square = 12$ $15 - 7 = \square$ $7 + \square = 16$

5. **Stretch Your Thinking** You have a stack of pennies. Without counting the pennies, how can you know if there is an odd or even number of them?

_____

_____

_____

© Houghton Mifflin Harcourt Publishing Company

1-8 **Homework** Name _____

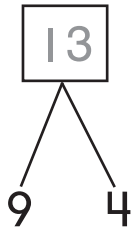

$9 + 4 = \boxed{13}$

$$\begin{array}{r} 9 \\ +\ 4 \\ \hline 13 \end{array}$$

I find the total.

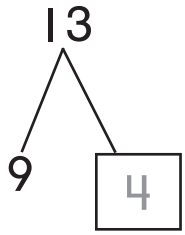

$13 - 9 = \boxed{4}$

$$\begin{array}{r} 13 \\ -\ 9 \\ \hline 4 \end{array}$$

I find a partner.

Find the total or partner.

1. $\begin{array}{r} 5 \\ +\ 6 \\ \hline \end{array}$ $\begin{array}{r} 9 \\ +\ 8 \\ \hline \end{array}$ $\begin{array}{r} 8 \\ +\ 3 \\ \hline \end{array}$ $\begin{array}{r} 9 \\ +\ 4 \\ \hline \end{array}$ $\begin{array}{r} 6 \\ +\ 6 \\ \hline \end{array}$ $\begin{array}{r} 8 \\ +\ 6 \\ \hline \end{array}$

2. $\begin{array}{r} 11 \\ -\ 9 \\ \hline \end{array}$ $\begin{array}{r} 14 \\ -\ 6 \\ \hline \end{array}$ $\begin{array}{r} 11 \\ -\ 4 \\ \hline \end{array}$ $\begin{array}{r} 13 \\ -\ 5 \\ \hline \end{array}$ $\begin{array}{r} 12 \\ -\ 3 \\ \hline \end{array}$ $\begin{array}{r} 16 \\ -\ 9 \\ \hline \end{array}$

3. $\begin{array}{r} 16 \\ -\ 8 \\ \hline \end{array}$ $\begin{array}{r} 15 \\ -\ 7 \\ \hline \end{array}$ $\begin{array}{r} 12 \\ -\ 5 \\ \hline \end{array}$ $\begin{array}{r} 11 \\ -\ 2 \\ \hline \end{array}$ $\begin{array}{r} 17 \\ -\ 9 \\ \hline \end{array}$ $\begin{array}{r} 14 \\ -\ 7 \\ \hline \end{array}$

4. Draw a Math Mountain to solve.

$16 - 7 = \square$

© Houghton Mifflin Harcourt Publishing Company

1-8 Name

Remembering

Add.

1.

4	8	9	7	8	5
+ 9	+ 8	+ 8	+ 2	+ 9	+ 9

Subtract.

2.

15	11	16	9	14	8
− 8	− 3	− 7	− 6	− 8	− 8

3. Draw a Math Mountain and write one more equation.

5 + 6 = ☐ 9 + 7 = ☐ 8 + 4 = ☐

_____ _____ _____

Complete the addition doubles equation.

4. ☐ + ☐ = 18 5. ☐ + ☐ = 12

6. **Stretch Your Thinking** Suppose you cannot remember the answer to 15 − 8 = ☐. What could you do to solve?

_____

_____

© Houghton Mifflin Harcourt Publishing Company

1-9

Homework

Name _____

Add in any order. Write the total.

1. $9 + 1 + 4 =$ ☐
2. $6 + 9 + 1 =$ ☐
3. $8 + 9 + 1 =$ ☐
4. $7 + 8 + 2 =$ ☐
5. $7 + 5 + 3 =$ ☐
6. $8 + 8 + 2 =$ ☐
7. $1 + 4 + 8 =$ ☐
8. $5 + 6 + 7 =$ ☐
9. $4 + 3 + 8 =$ ☐
10. $2 + 7 + 6 =$ ☐
11. $9 + 9 + 2 =$ ☐
12. $6 + 3 + 7 =$ ☐
13. $4 + 3 + 2 + 4 =$ ☐
14. $6 + 4 + 5 + 5 =$ ☐
15. $8 + 3 + 1 + 7 =$ ☐
16. $1 + 7 + 2 + 4 =$ ☐
17. $3 + 7 + 9 + 3 =$ ☐
18. $7 + 6 + 3 + 4 =$ ☐
19. $8 + 3 + 9 + 3 =$ ☐
20. $1 + 8 + 9 + 4 =$ ☐

© Houghton Mifflin Harcourt Publishing Company

1-9 Name

Remembering

Add.

1.

7	8	9	4	3	5
+ 9	+ 5	+ 6	+ 2	+ 9	+ 1

Subtract.

2.

17	12	13	5	11	18
− 8	− 5	− 7	− 5	− 2	− 9

Make a ten to find the total.

3. 9 + 6 = ☐ 8 + 8 = ☐ 8 + 3 = ☐

4. 5 + 7 = ☐ 6 + 8 = ☐ 4 + 9 = ☐

Find the total or partner.

5.

4	8	9	5	4	6
+ 8	+ 7	+ 5	+ 6	+ 4	+ 9

6.

16	11	14	15	11	13
− 9	− 5	− 7	− 9	− 4	− 9

7. **Stretch Your Thinking** Explain a way you could add 3 + 4 + 7 + 6.

_____

_____

© Houghton Mifflin Harcourt Publishing Company

1-10

Homework

Name _____

Make a drawing. Write an equation. Solve the problem.

Show your work.

1.

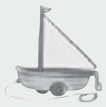

Brad has 14 toy boats. 5 of them float away. How many does he have now?

boat

☐ _____

label

2.

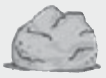

Moses collects 17 rocks. He gives some of them away. Now he has 9 rocks left. How many does he give away?

rock

☐ _____

label

3.

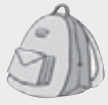

Claire has 9 markers in her backpack. Some fall out on the way home. Now she has only 5 markers. How many markers fall out of her backpack?

backpack

☐ _____

label

4.

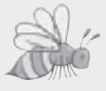

A honeybee visits 7 flowers in the garden. Then it visits 5 more. How many flowers does the honeybee visit in all?

honeybee

☐ _____

label

© Houghton Mifflin Harcourt Publishing Company

Name _____

Remembering

1.

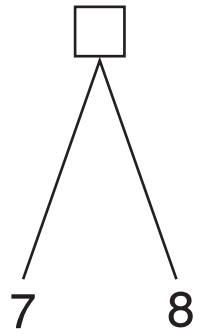

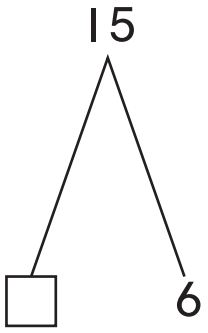

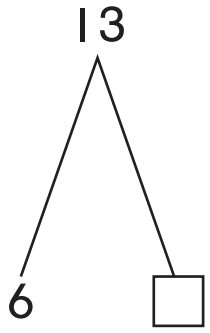

Write two equations for each Math Mountain.

_____ _____ _____

_____ _____ _____

Write the unknown addend (partner).

2. $5 + \square = 11$ $13 - 8 = \square$ $15 - 6 = \square$

Add in any order. Write the total.

3. $5 + 3 + 5 = \square$ $7 + 8 + 3 = \square$ $2 + 9 + 7 = \square$

---

4. $8 + 2 + 3 + 4 = \square$ $2 + 6 + 6 + 8 = \square$

5.

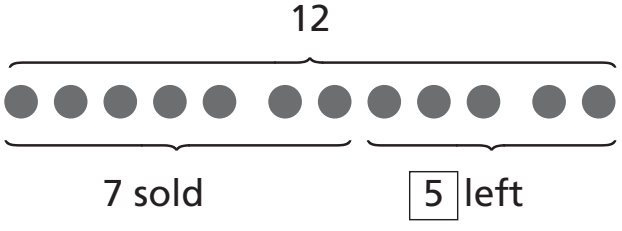

Stretch Your Thinking Write a word problem to match this drawing.

_____

_____

© Houghton Mifflin Harcourt Publishing Company

1-11

Homework

Name _____

Make a drawing. Write an equation.
Solve the problem.

Show your work.

1.

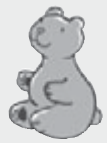

In the morning, Nick makes 8 animals out of clay. In the afternoon, he makes some more clay animals. Altogether, he makes 15 clay animals. How many did he make in the afternoon?

clay animal

☐ _____
label

2.

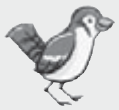

Carrie sees some birds in a tree. 8 fly away. 5 are left. How many birds were in the tree in the beginning?

bird

☐ _____
label

3.

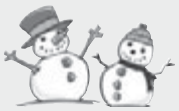

Leon and his friends made 12 snowmen. The next day, Leon sees that some of them have melted. Only 9 snowmen are left. How many melted?

snowmen

☐ _____
label

4.

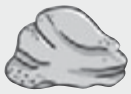

3 lizards sit on a rock in the sun. Then 9 more come out and sit on the rock. How many lizards are on the rock now?

rock

☐ _____
label

© Houghton Mifflin Harcourt Publishing Company

Name _____

Remembering

Add. Use doubles.

1. 8 + 6 = ☐ 7 + 8 = ☐ 5 + 6 = ☐

2. 7 + 6 = ☐ 11 + 9 = ☐ 8 + 9 = ☐

3.

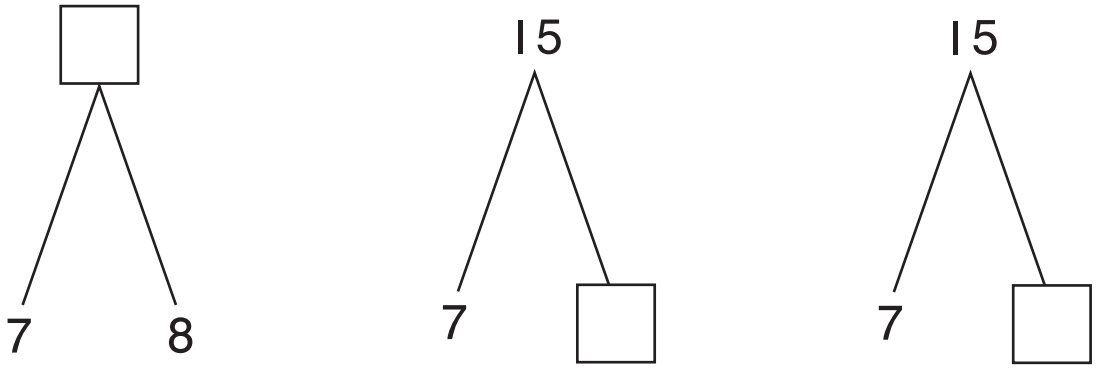

Complete the Math Mountains and equations.

7 + 8 = ☐ 7 + ☐ = 15 15 − 7 = ☐

Make a ten to find the total.

4. 5 + 9 = ☐ 5 + 8 = ☐ 3 + 9 = ☐

5. 8 + 6 = ☐ 4 + 7 = ☐ 9 + 7 = ☐

6.

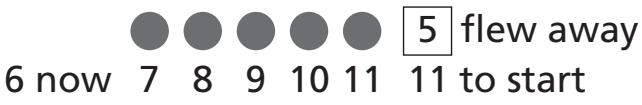

Stretch Your Thinking Write a word problem to match this drawing.

_____

_____

© Houghton Mifflin Harcourt Publishing Company

1-12

Homework

Name _____

Make a drawing. Write an equation.
Solve the problem.

Show your work.

1.

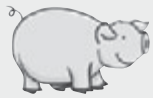

There are some pigs on Mr. Smith's farm. 8 of them are eating corn. The other 7 are drinking water. How many pigs are on Mr. Smith's farm?

pig

☐ _____

label

2.

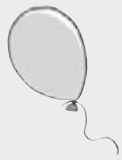

Wendy buys 3 blue balloons and some red balloons for a party. She buys 11 balloons. How many red balloons does she buy?

balloon

☐ _____

label

3.

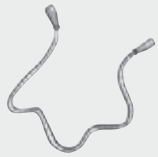

There are 14 children at the park. 7 of them are on the swings. The rest are jumping rope. How many are jumping rope?

jump rope

☐ _____

label

4.

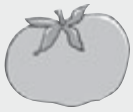

Sean buys 9 red tomatoes and 6 green tomatoes. How many tomatoes does he buy?

tomato

☐ _____

label

© Houghton Mifflin Harcourt Publishing Company

1-12 Name

Remembering

Draw lines to make pairs. Write odd or even.

1. ● ● ● ●
   ● ● ● ● ●

   _____

2. ● ● ● ● ● ● ● ●
   ● ● ● ● ● ● ● ●

   _____

3. ● ● ● ● ● ● ●
   ● ● ● ● ● ● ● ●

   _____

4. ● ● ● ● ● ●
   ● ● ● ● ● ●

   _____

Add. Use doubles.

5. 7 + 8 = ☐ 9 + 8 = ☐ 5 + 4 = ☐

6. 8 + 6 = ☐ 5 + 3 = ☐ 6 + 7 = ☐

Find the total or partner.

7.

4	5	9	7	3	2
+ 8	+ 8	+ 9	+ 6	+ 9	+ 9

8.

16	12	15	14	12	8
− 8	− 3	− 7	− 5	− 7	− 2

9. **Stretch Your Thinking** Write a word problem that uses doubles and solve.

_____

_____

© Houghton Mifflin Harcourt Publishing Company

1-13

Homework

Name _____

Make a drawing. Write an equation. Solve the problem.

Show your work.

1.

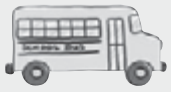

One bus has 6 girls and 7 boys on it.
How many children are on the bus?

bus

☐ _____

label

2.

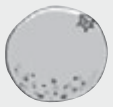

Pang buys some oranges. Bill buys 6 pears. Pang and Bill buy 13 pieces of fruit. How many oranges does Pang buy?

orange

☐ _____

label

3.

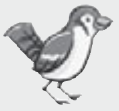

Davant has 16 birds. He has 7 parrots. The rest are canaries. How many canaries does Davant have?

canary

☐ _____

label

4.

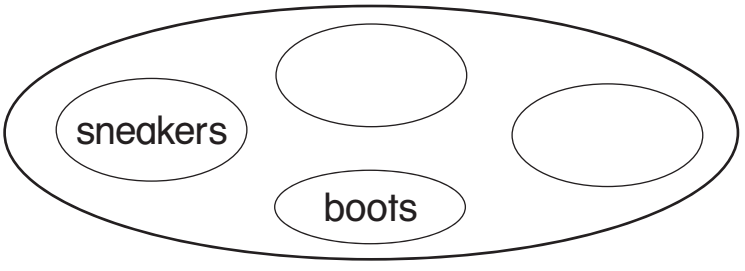

Complete the diagram by adding at least two things in the circle.
Write the group name.

_____

Group Name

© Houghton Mifflin Harcourt Publishing Company

1-13 Name _____

Remembering

Make a ten to find the total.

1. $9 + 5 = \square$ $4 + 9 = \square$ $8 + 5 = \square$

2. $8 + 6 = \square$ $7 + 7 = \square$ $4 + 8 = \square$

Find the unknown addend (unknown partner).

3. $7 + \square = 13$ $17 - 8 = \square$ $9 - 7 = \square$

Make a drawing. Write an equation. Solve the problem. **Show your work.**

4. Jim has a box of crayons. He pulls out 8 crayons. 7 are left. How many crayons were in the box to start?

$\square$ _____
label

5. Tanya has 9 tulips in a vase. She adds 5 more tulips to the vase. How many tulips are in the vase now?

$\square$ _____
label

6. **Stretch Your Thinking** Write an addition and a subtraction equation you could use to solve this problem: Jill has 6 pens. Ian has some pens. Together they have 14 pens. How many pens does Ian have?

_____ _____

© Houghton Mifflin Harcourt Publishing Company

1-14

Homework

Name _____

Make a matching drawing or draw comparison bars.
Solve the problem.

Show your work.

1.

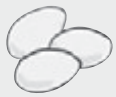

Peter has 13 eggs. Joe has 4 fewer eggs than Peter. How many eggs does Joe have?

eggs

☐ _____

label

2.

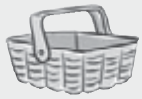

I want to give each of my 14 friends an apple. I have 8 apples in my basket. How many more apples do I need to pick to give each friend an apple?

basket

☐ _____

label

3.

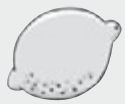

Lë has 5 lemons. Tina has 7 more lemons than Lë. How many lemons does Tina have?

lemon

☐ _____

label

Write Your Own Complete this word problem.
Draw comparison bars and solve.

4. I have 12 _____.

My friend has _____ fewer

_____ than I have. How many

_____ does my friend have?

☐ _____

label

© Houghton Mifflin Harcourt Publishing Company

1-14 Name

Remembering

1.

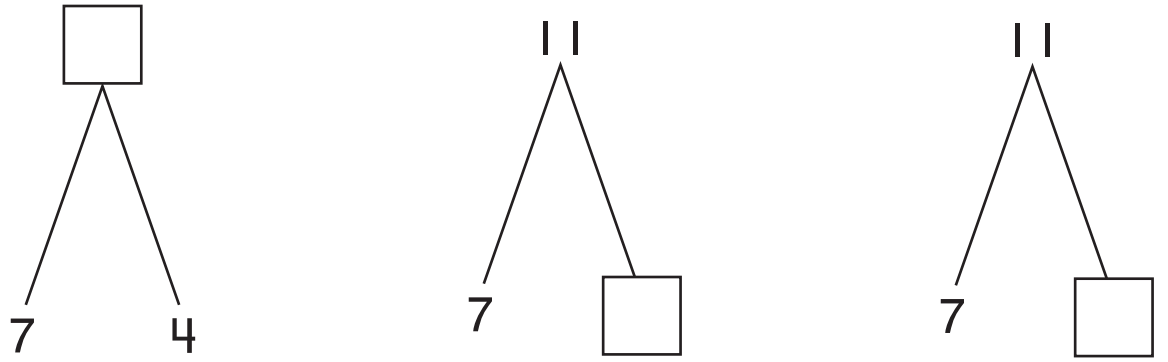

Complete the Math Mountains and equations.

$7 + 4 = \square$ $\quad$ $7 + \square = 11$ $\quad$ $11 - 7 = \square$

Find the unknown addend (unknown partner).

2. $7 + \square = 15$ $\quad$ $13 - \square = 5$ $\quad$ $9 + \square = 15$

3. $3 + \square = 9$ $\quad$ $13 - \square = 6$ $\quad$ $8 + \square = 11$

Make a drawing. Write an equation.
Solve the problem. **Show your work.**

4. A table has 16 glasses on it. 7 of the glasses are large. The rest are small. How many glasses are small?

$\square$ _____
label

5.

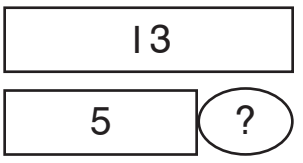

Stretch Your Thinking Write a word problem to match this comparison bar drawing and solve.

_____

_____

© Houghton Mifflin Harcourt Publishing Company

1-15 **Homework**

Name _____

Make a drawing. Write an equation.
Solve the problem.

Show your work.

1.

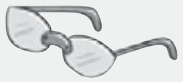

Parker and Natu go to the store to buy sunglasses. Parker pays $9 for his sunglasses. Natu pays $6 more than Parker. How much does Natu pay for his sunglasses?

sunglasses

☐ _____
label

2.

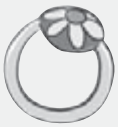

A small ball costs 8 cents. A ring costs 8 more cents than the small ball. How many cents does a ring cost?

ring

☐ _____
label

3.

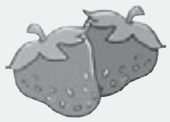

If Jared gives away 4 strawberries, he will have as many strawberries as Phil. Jared has 11 strawberries. How many strawberries does Phil have?

strawberries

☐ _____
label

4.

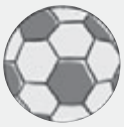

Andrew has 11 soccer balls. William has 3 soccer balls. How many fewer soccer balls does William have than Andrew?

soccer ball

☐ _____
label

© Houghton Mifflin Harcourt Publishing Company

Name _____

Remembering

Add.

1.

5	9	8	2	6	8
+ 6	+ 3	+ 3	+ 9	+ 6	+ 6

Make a drawing. Write an equation. Solve the problem.

Show your work.

2. Jamie has some grapes on her plate. Tom has 9 grapes. Together, Jamie and Tom have 14 grapes. How many grapes does Jamie have?

☐ _____

label

3.

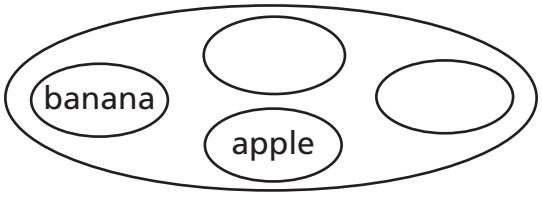

Complete the diagram by adding at least two things in the circle. Write the group name.

_____

Group Name

4. Stretch Your Thinking Write a word problem that would have the top comparison bar with a question mark in it. Then solve using a comparison bar drawing.

_____

_____

_____

© Houghton Mifflin Harcourt Publishing Company

1-16 **Homework**

Name _____

Make a drawing. Write an equation.
Solve the problem.

Show your work.

1.

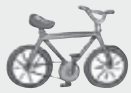

Susan rides her bicycle for 14 blocks. Awan rides his bicycle for 8 blocks. How many fewer blocks does Awan ride than Susan?

bicycle

☐ _____

label

2.

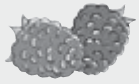

Eden has 7 blackberries. Her father gives her 9 more. How many blackberries does Eden have now?

blackberries

☐ _____

label

3.

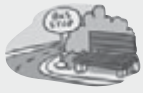

There were 9 children on the bus. At the first bus stop, some children get off. 7 children are still on the bus. How many children got off at the first bus stop?

bus stop

☐ _____

label

4.

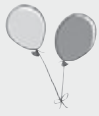

The clown has 12 red balloons. He has 4 blue balloons. How many more red balloons than blue balloons does he have?

balloons

☐ _____

label

© Houghton Mifflin Harcourt Publishing Company

1-16 Name _____

Remembering

1. Draw a Math Mountain and write one more equation.

$8 + 9 = \square$ $6 + 7 = \square$ $5 + 8 = \square$

_____ _____ _____

Complete the addition doubles equation.

2. $\square + \square = 12$ $\square + \square = 18$

Find the total or partner.

3.

3	6	8	7	1	4
+ 7	+ 8	+ 9	+ 7	+ 9	+ 9

4.

16	14	13	16	12	9
− 9	− 5	− 7	− 8	− 4	− 5

5. **Stretch Your Thinking** Write a word problem that you could use a Math Mountain drawing to solve. Then solve it.

_____

_____

© Houghton Mifflin Harcourt Publishing Company

1-17

Homework

Name _____

Cross out the extra information or write hidden or missing information. Then solve the problem.

Show your work.

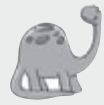

dinosaur

1. Joel has 9 dinosaur cards and 8 bird cards. His friend Peja has 6 dinosaur cards. How many dinosaur cards do the two friends have altogether?

_____

☐ _____

label

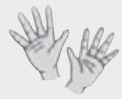

hands

2. I have a ring for each finger of both hands. I want to buy 4 more rings. How many rings will I have then?

_____

☐ _____

label

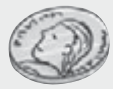

coin

3. Erica had 6 coins in her coin collection. She goes to a coin show and buys some more coins. How many coins does she have now?

_____

☐ _____

label

© Houghton Mifflin Harcourt Publishing Company

1-17 Name

Remembering

Add in any order. Write the total.

1. $7 + 3 + 5 = \square$ $8 + 4 + 8 = \square$

2. $4 + 2 + 8 = \square$ $1 + 6 + 9 = \square$

3. $6 + 2 + 4 + 4 = \square$ $2 + 6 + 4 + 8 = \square$

Make a drawing. Write an equation. Solve the problem. **Show your work.**

4. Ryan has 8 stickers. His friend gives him 7 more. How many stickers does Ryan have now?

$\square$ _____

label

5. The top shelf has a display of 12 pictures. The bottom shelf has 7 pictures. How many fewer pictures are on the bottom shelf than are on the top shelf?

$\square$ _____

label

6. **Stretch Your Thinking** Why can a problem with extra information be difficult to solve?

_____

_____

© Houghton Mifflin Harcourt Publishing Company

1-18 Homework

Name _____

Draw comparison bars. Write an equation.
Solve the problem.

Show your work.

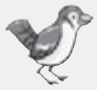

bird

1. Morgan sees 15 birds on a bird-watching trip. She sees 6 more birds than Shari. How many birds does Shari see?

☐ _____
label

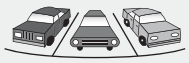

parking lot

2. There are 5 fewer trucks than cars in the parking lot. If there are 8 trucks, how many cars are there?

☐ _____
label

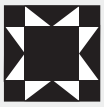

quilt

3. Anh makes 12 quilts. Krista makes 7 fewer quilts than Anh. How many quilts does Krista make?

☐ _____
label

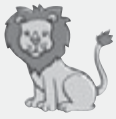

lion

4. There are 8 fewer tigers than lions at the zoo. There are 8 tigers at the zoo. How many lions does the zoo have?

☐ _____
label

© Houghton Mifflin Harcourt Publishing Company

1-18 Name

Remembering

Find the unknown addend (unknown partner).

1. $3 + \square = 12$ $14 - \square = 8$ $15 - 6 = \square$

2. $4 + \square = 13$ $15 - \square = 7$ $14 - 7 = \square$

Solve the word problems. **Show your work.**

3. There are 13 dancers in the front row. 7 dancers are in the back row. How many fewer dancers are in the back row than are in the front row?

$\square$ _____
label

4. There are 8 birds in the red cage. The blue cage has 4 more birds than the red cage. How many birds are in the blue cage?

$\square$ _____
label

5. Stretch Your Thinking When would you use a drawing of comparison bars for a word problem?

_____

_____

_____

© Houghton Mifflin Harcourt Publishing Company

1-19

Homework

Name _____

Think about the first-step question. Then solve the problem.

Show your work.

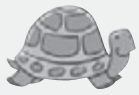

turtle

1. Bessie counts 5 fish, 3 turtles, and some frogs. She counts 14 animals altogether. How many frogs does Bessie count?

☐ _____

label

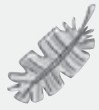

feather

2. Amy has 6 more blue feathers than white feathers. She has 2 more green feathers than blue feathers. Amy has 4 white feathers. How many green feathers does Amy have?

☐ _____

label

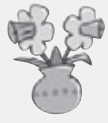

vase

3. Mr. Green puts 5 tulips and some roses in a vase. There are 14 flowers in the vase. Then Mrs. Green adds 2 more roses to the vase. How many roses are in the vase now?

☐ _____

label

© Houghton Mifflin Harcourt Publishing Company

1-19 Name _____

Remembering

Subtract.

1. 17 − 9 = ___ 14 − 6 = ___ 16 − 7 = ___ 15 − 8 = ___ 11 − 6 = ___ 14 − 8 = ___

Add. Use doubles.

2. 4 + 3 = ☐ 7 + 8 = ☐ 6 + 4 = ☐

3. 7 + 6 = ☐ 5 + 7 = ☐ 8 + 9 = ☐

Make a drawing. Write an equation. Solve the problem. **Show your work.**

4. Tom has 12 coins. 9 of them are quarters. The rest are pennies. How many pennies does Tom have?

☐ _____
label

5. Erica has 15 stickers. Sharon has 9 stickers. How many fewer stickers does Sharon have than Erica?

☐ _____
label

6. **Stretch Your Thinking** Are all two-step word problems solved the same way? Explain.

_____

_____

© Houghton Mifflin Harcourt Publishing Company

1-20

Homework

Name _____

Make a drawing. Write an equation.
Solve the problem.

Show your work.

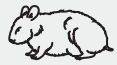

hamster

1. Malia has 8 hamsters. That is 6 fewer than Sasha has. How many hamsters does Sasha have?

☐ _____

label

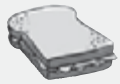

sandwich

2. Han brings some sandwiches to a picnic. He gives 6 sandwiches to his friends. Now he has 6 sandwiches left. How many sandwiches did Han bring to the picnic?

☐ _____

label

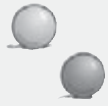

marbles

3. 15 children are playing marbles. 9 are boys and the rest are girls. Then 5 more girls join them. How many girls are playing marbles now?

☐ _____

label

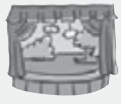

theater

4. Mike and 3 friends go to the theater. There are 9 other children at the theater. How many children are at the theater altogether?

☐ _____

label

© Houghton Mifflin Harcourt Publishing Company

Name _____

Remembering

Make a ten to find the total.

1. 8 + 7 = ☐ 2 + 9 = ☐ 7 + 5 = ☐

2. 7 + 4 = ☐ 3 + 8 = ☐ 8 + 4 = ☐

Add in any order. Write the total.

3. 5 + 3 + 7 = ☐ 9 + 8 + 1 = ☐

4. 5 + 4 + 5 + 2 = ☐ 8 + 2 + 9 + 4 = ☐

Find the total or partner.

5.

5	6	7	6	8	2
+ 7	+ 9	+ 9	+ 6	+ 4	+ 9

6.

11	17	14	15	12	16
− 4	− 9	− 8	− 8	− 3	− 9

7. **Stretch Your Thinking** Write a problem that can be solved with addition or subtraction. Then solve it.

_____

_____

_____

_____

© Houghton Mifflin Harcourt Publishing Company

1-21 Homework

Name _____

Mrs. Wise and her three children went to the apple orchard.
The table shows the number of apples each picked.

Apples Picked

Name	Number
Mrs. Wise	6
Michelle	4
George	3
Jen	4

Use the table to solve each story problem. **Show your work.**

1. What was the total number of apples they picked?

☐ _____
label

2. Two children picked the same number of apples.
Who were the children?

_____

How many apples did those two children pick in all?

☐ _____
label

3. Use the information in the table to write your own problem. Solve the problem.

_____

_____

☐ _____
label

© Houghton Mifflin Harcourt Publishing Company

Name _____

Remembering

1.

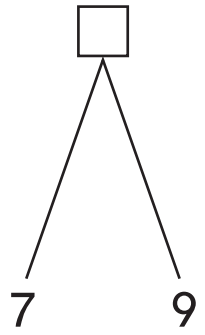

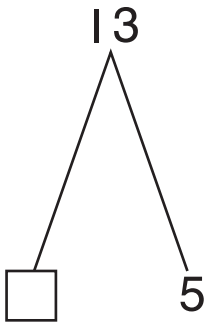

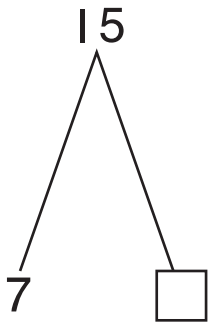

Write two equations for each Math Mountain.

_____ _____ _____

_____ _____ _____

Write the unknown addend (partner).

2. $6 + \square = 11$ $\quad 18 - 9 = \square$ $\quad 5 + \square = 13$

Solve the word problem. **Show your work.**

3. Don has 5 more pencils than crayons. He has 3 more markers than pencils. Don has 7 crayons. How many markers does Don have?

$\square$ _____

label

4. **Stretch Your Thinking** Fifteen children voted for their favorite color. The votes for red and blue together were double the votes for green and yellow together. How did the children vote?

_____

Favorite Color Votes	
Color	**Votes**
Red	
Blue	
Green	
Yellow	

© Houghton Mifflin Harcourt Publishing Company

2-1

Homework

Name _____

1. Write the numbers going down to see the tens.

1	11			41			71		
2									92
3						63			
				44			74		
		25							95
					56				
			37						
	18							88	
						69			
10	20			50					100

2. What number comes after 100? _____

3. What number comes next? _____

© Houghton Mifflin Harcourt Publishing Company

2-1 Name

Remembering

1.

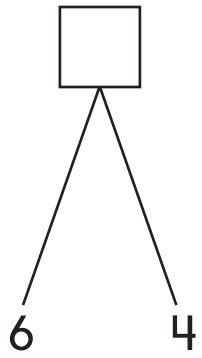

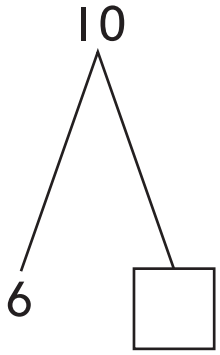

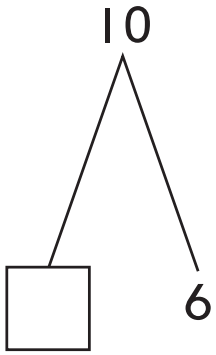

Complete the Math Mountains and equations.

$6 + 4 = \square$ $6 + \square = 10$ $10 - 6 = \square$

Make a ten to find the total.

2. $5 + 7 = \square$ $8 + 5 = \square$ $4 + 9 = \square$

3. $2 + 9 = \square$ $3 + 8 = \square$ $6 + 8 = \square$

4. $7 + 9 = \square$ $5 + 6 = \square$ $4 + 8 = \square$

5. $9 + 9 = \square$ $7 + 6 = \square$ $6 + 6 = \square$

6. **Stretch Your Thinking** Add 2 tens to 100. What is the number? Explain your thinking.

_____

© Houghton Mifflin Harcourt Publishing Company

2-2

Homework

Name _____

Add.

1. 50 + 40 = _____ 80 + 10 = _____ 60 + 20 = _____

5 + 4 = _____ 8 + 1 = _____ 6 + 2 = _____

2. 10 + 70 = _____ 30 + 70 = _____ 40 + 30 = _____

1 + 7 = _____ 3 + 7 = _____ 4 + 3 = _____

3. 30 + 60 = _____ 20 + 80 = _____ 50 + 40 = _____

3 + 6 = _____ 2 + 8 = _____ 5 + 4 = _____

4. 50 + 30 = _____ 70 + 20 = _____ 40 + 60 = _____

5 + 3 = _____ 7 + 2 = _____ 4 + 6 = _____

5. 90 + 10 = _____ 50 + 20 = _____ 20 + 30 = _____

9 + 1 = _____ 5 + 2 = _____ 2 + 3 = _____

6. 30 + 10 = _____ 50 + 30 = _____ 40 + 20 = _____

3 + 1 = _____ 5 + 3 = _____ 4 + 2 = _____

© Houghton Mifflin Harcourt Publishing Company

2-2 Name

Remembering

Make a ten to find the total.

1. $8 + 4 = \square$ $5 + 9 = \square$ $6 + 8 = \square$

2. $5 + 9 = \square$ $6 + 7 = \square$ $3 + 8 = \square$

3. $2 + 9 = \square$ $7 + 5 = \square$ $6 + 9 = \square$

4. $9 + 9 = \square$ $4 + 8 = \square$ $8 + 8 = \square$

Find the unknown addend (unknown partner).

5. $3 + \square = 12$ $8 + \square = 13$ $15 - 7 = \square$

6. $6 + \square = 12$ $4 + \square = 13$ $18 - 9 = \square$

7. $7 + \square = 14$ $9 + \square = 17$ $16 - 9 = \square$

8. **Stretch Your Thinking** Draw hundred boxes, ten sticks, and circles to show a number between 100 and 200. What number did you show?

_____

© Houghton Mifflin Harcourt Publishing Company

2-3

Homework

Name _____

Draw the number using hundred boxes, ten sticks, and circles. Then write the expanded form.

1.	2.	3.
176	143	184
100 + 70 + 6	___ + ___ + ___	___ + ___ + ___

What number is shown?

H = Hundreds, T = Tens, O = Ones

4. 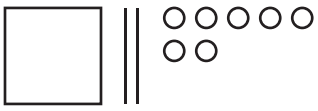

1 H 2 T 7 O

127 = 100 + 20 + 7

5. 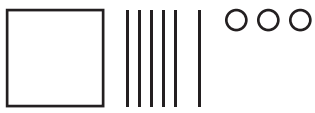

___ H ___ T ___ O

___ = ___ + ___ + ___

6. 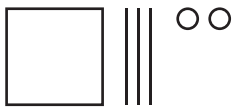

___ H ___ T ___ O

___ = ___ + ___ + ___

7. 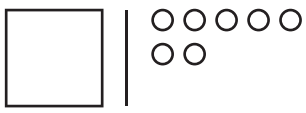

___ H ___ T ___ O

___ = ___ + ___ + ___

© Houghton Mifflin Harcourt Publishing Company

2-3 Name

Remembering

Write the unknown addend (partner).

1. $5 + \square = 15$ $17 - 9 = \square$ $7 + \square = 11$

2. $6 + \square = 14$ $16 - 7 = \square$ $3 + \square = 11$

3. $7 + \square = 15$ $12 - 7 = \square$ $6 + \square = 15$

Complete the addition doubles equation.

4. $\square + \square = 16$

5. $\square + \square = 10$

6. $\square + \square = 8$

7. $\square + \square = 14$

8. $\square + \square = 12$

9. $\square + \square = 18$

10. **Stretch Your Thinking** Show 194 two different ways.

_____

_____

© Houghton Mifflin Harcourt Publishing Company

2-4

Homework

Name _____

Solve. Make a proof drawing.

Show your work.

1. Mina picks 63 flowers from her garden. She can put 10 flowers in each vase. How many vases can she fill? How many extra flowers will she have?

   ☐ vases ☐ extra flowers

2. Luisa has 85 coupons. She can trade in 10 of them for a toy. How many toys can Luisa get for her coupons? How many coupons will she have left over?

   ☐ toys ☐ coupons left over

3. Dr. Turk wants to buy books that cost 10 dollars each. He has 145 dollars. How many books can he buy? How many dollars will he have left over?

   ☐ books ☐ dollars left over

4. The track team has 72 water bottles. They pack them 10 to a box. How many boxes do they fill? How many water bottles are left over?

   ☐ boxes ☐ water bottles left over

© Houghton Mifflin Harcourt Publishing Company

2-4 Name

Remembering

Make a drawing. Write an equation.
Solve the problem. **Show your work.**

1. Amir had 9 books. He went to the library and got 4 more. How many does he have now?

   ☐ _____
   label

2. Bella had 15 balloons. Some of the balloons flew away. Now she has 8 balloons left. How many balloons flew away?

   ☐ _____
   label

3. What number is 10 more than 9? Explain or show how you know.

   _____

4. Write the numbers from 34 to 44.

   _____

5. **Stretch Your Thinking** Make a math drawing to solve the word problem. There are 47 children in Ali's gym class. They need to stand in groups of 10. How many groups of children will there be? How many children will not be in a group of 10?

   ☐ groups ☐ children not in a group of 10

© Houghton Mifflin Harcourt Publishing Company

2-5

Homework

Name _____

Make a drawing for each number. Write <, >, or =.

1. 131 ◯ 141

2. 29 ◯ 28

3. 56 ◯ 56

4. 132 ◯ 38

Write <, >, or =.

5. 157 ◯ 175

6. 103 ◯ 107

7. 80 ◯ 18

8. 100 ◯ 100

9. 148 ◯ 149

10. 116 ◯ 99

11. 122 ◯ 150

12. 73 ◯ 111

13. 64 ◯ 64

14. 188 ◯ 186

© Houghton Mifflin Harcourt Publishing Company

2-5 Name _____

Remembering

Add.

1. 40 + 30 = _____ 60 + 20 = _____ 90 + 10 = _____
   4 + 3 = _____ 6 + 2 = _____ 9 + 1 = _____

2. 50 + 50 = _____ 70 + 20 = _____ 80 + 20 = _____
   5 + 5 = _____ 7 + 2 = _____ 8 + 2 = _____

3. 20 + 50 = _____ 30 + 20 = _____ 40 + 50 = _____
   2 + 5 = _____ 3 + 2 = _____ 4 + 5 = _____

Draw the number using hundred boxes, ten sticks, and circles. Then write the expanded form.

4.	5.
153	118
_____ + _____ + _____	_____ + _____ + _____

6. **Stretch Your Thinking** Which number is greater, 134 or 143? Explain. Draw a picture if you like.

_____

_____

© Houghton Mifflin Harcourt Publishing Company

2-6

Homework

Name _____

Add ones, tens, or a hundred.

1. 9 + 8 = _____ 7 + 7 = _____ 9 + 5 = _____

90 + 80 = _____ 70 + 70 = _____ 90 + 50 = _____

2. 6 + 8 = _____ 8 + 3 = _____ 9 + 7 = _____

60 + 80 = _____ 80 + 30 = _____ 90 + 70 = _____

3. 7 + 5 = _____ 6 + 9 = _____ 8 + 8 = _____

70 + 50 = _____ 60 + 90 = _____ 80 + 80 = _____

4. 8 + 7 = _____ 6 + 5 = _____ 9 + 4 = _____

80 + 70 = _____ 60 + 50 = _____ 90 + 40 = _____

5. 100 + 48 = _____ 21 + 100 = _____ 100 + 2 = _____

10 + 48 = _____ 21 + 10 = _____ 10 + 2 = _____

1 + 48 = _____ 21 + 1 = _____ 1 + 2 = _____

© Houghton Mifflin Harcourt Publishing Company

2-6 Name

Remembering

1. Start with 10. Count by tens to 100.

_____

2. Write the numbers from 56 to 66.

_____

3. Write the numbers from 81 to 91.

_____

Draw the number using hundred boxes, ten sticks, and circles. Then write the expanded form.

4.	5.	6.
127	109	133
100 + 20 + 7	____ + ____ + ____	____ + ____ + ____

7. **Stretch Your Thinking** Add ones or tens.

4 + 4 = ____ 3 + 6 = ____

40 + 40 = ____ 30 + 60 = ____

140 + 40 = ____ 130 + 60 = ____

© Houghton Mifflin Harcourt Publishing Company

2-7

Homework

Name _____

Solve. Make a proof drawing. **Show your work.**

1. Kivy makes 34 baskets. Her father makes 58 baskets. How many baskets do they make in all?

☐ _____
label

2. Glen printed 67 posters yesterday and 86 more today. How many posters did he print altogether?

☐ _____
label

Add.

3.
$$\begin{array}{r} 39 \\ +\ 44 \\ \hline \end{array} \qquad \begin{array}{r} 67 \\ +\ 56 \\ \hline \end{array} \qquad \begin{array}{r} 47 \\ +\ 98 \\ \hline \end{array}$$

4.
$$\begin{array}{r} 48 \\ +\ 33 \\ \hline \end{array} \qquad \begin{array}{r} 85 \\ +\ 68 \\ \hline \end{array} \qquad \begin{array}{r} 94 \\ +\ 57 \\ \hline \end{array}$$

© Houghton Mifflin Harcourt Publishing Company

2-7 Name

Remembering

Make a drawing. Write an equation.
Solve the problem. **Show your work.**

1. Elena set the table for 9 people. Three more people came for dinner. How many people were there in all?

   ☐ _____
   label

2. Hector had 12 pennies. He lost 4 of them. How many does he have now?

   ☐ _____
   label

3. Oni ate 3 cookies that she baked. She now has 9 left. How many did she bake?

   ☐ _____
   label

4. Aisha found 9 shells at the beach. She now has 17 shells. How many did she have before she went to the beach?

   ☐ _____
   label

5. **Stretch Your Thinking** Tisa collects animal stickers. She had 96 stickers. She found 4 more stickers. Then her cousin gave her 16 more. How many stickers does she have now? Explain how you found your answer.

   _____

   _____

© Houghton Mifflin Harcourt Publishing Company

2-8

Homework

Name _____

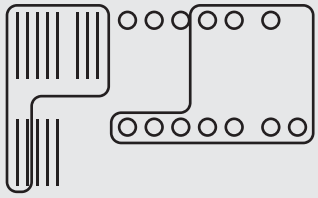

$$\begin{array}{r} 86 \\ +\,57 \\ \hline 130 \\ +\,13 \\ \hline 143 \end{array} \quad \text{or} \quad \begin{array}{r} 86 \\ +\,57 \\ \hline 143 \end{array}$$

130 + 13 = 143

Add. Use any method.

1. $\begin{array}{r} 97 \\ +\,45 \\ \hline \end{array}$ $\begin{array}{r} 54 \\ +\,39 \\ \hline \end{array}$ $\begin{array}{r} 35 \\ +\,47 \\ \hline \end{array}$

2. $\begin{array}{r} 56 \\ +\,77 \\ \hline \end{array}$ $\begin{array}{r} 76 \\ +\,88 \\ \hline \end{array}$ $\begin{array}{r} 86 \\ +\,65 \\ \hline \end{array}$

3. $\begin{array}{r} 47 \\ +\,73 \\ \hline \end{array}$ $\begin{array}{r} 87 \\ +\,49 \\ \hline \end{array}$ $\begin{array}{r} 57 \\ +\,48 \\ \hline \end{array}$

© Houghton Mifflin Harcourt Publishing Company

2-8 Name

Remembering

Draw the number using hundred boxes, ten sticks, and circles. Then write the expanded form.

1.	2.
185	132
_____ + _____ + _____	_____ + _____ + _____

Make a drawing for each number. Write <, >, or =.

3.	4.
143 ◯ 151	87 ◯ 87

Add ones or tens.

5. 9 + 9 = _____ 8 + 4 = _____ 8 + 6 = _____

90 + 90 = _____ 80 + 40 = _____ 80 + 60 = _____

6. Solve the word problem. Ida had a box of 39 crayons. Juan gave her another 28 crayons. How many crayons does she have now?

Show your work.

☐ _____
label

7. **Stretch Your Thinking** Add. Explain your method.

_____

$$\begin{array}{r} 74 \\ +\ 67 \\ \hline \end{array}$$

© Houghton Mifflin Harcourt Publishing Company

2-9

Homework

Name _____

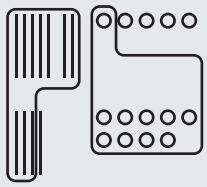

$$\begin{array}{r} 75 \\ +\ 49 \\ \hline 110 \\ +\ 14 \\ \hline 124 \end{array}$$

or

$$\begin{array}{r} 75 \\ +\ 49 \\ \hline 124 \end{array}$$

110 + 14 = 124

Add. Use any method.

1. $\begin{array}{r} 83 \\ +\ 79 \\ \hline \end{array}$ $\begin{array}{r} 65 \\ +\ 47 \\ \hline \end{array}$ $\begin{array}{r} 78 \\ +\ 34 \\ \hline \end{array}$

2. $\begin{array}{r} 74 \\ +\ 99 \\ \hline \end{array}$ $\begin{array}{r} 48 \\ +\ 87 \\ \hline \end{array}$ $\begin{array}{r} 92 \\ +\ 59 \\ \hline \end{array}$

3. $\begin{array}{r} 63 \\ +\ 77 \\ \hline \end{array}$ $\begin{array}{r} 75 \\ +\ 48 \\ \hline \end{array}$ $\begin{array}{r} 86 \\ +\ 32 \\ \hline \end{array}$

© Houghton Mifflin Harcourt Publishing Company

2-9 Name _____

Remembering

Add.

1. 7 + 9 = ____ 5 + 8 = ____ 4 + 6 = ____

70 + 90 = ____ 50 + 80 = ____ 40 + 60 = ____

2. 100 + 36 = ____ 41 + 100 = ____ 100 + 67 = ____

10 + 36 = ____ 41 + 10 = ____ 10 + 67 = ____

1 + 36 = ____ 41 + 1 = ____ 1 + 67 = ____

Solve. Make a proof drawing. **Show your work.**

3. Mrs. Martin makes 36 sandwiches for a school fair. Her friend makes 24 sandwiches. How many sandwiches do they make in all?

☐ _____

label

4. Luis has a collection of 58 rocks. He finds 44 more. How many rocks does he have now?

☐ _____

label

Add. Use any method.

5.
```
  74        58        45
+ 96      + 69      + 87
```

6. **Stretch Your Thinking** Find the unknown addend.

```
  57
+ ☐
 125
```

© Houghton Mifflin Harcourt Publishing Company

2-10

Homework

Name _____

Be the helper. Is the answer OK? Write *Yes* or *No.*
If *No,* fix the mistakes and write the correct answer.

43 + 28 = 71	OK? Yes	45 + 23 = 78	OK? No	→	45 + 23 = ~~78~~ **68**

1. 27 + 45 = 72 OK? ☐

2. 68 + 26 = 84 OK? ☐

3. 32 + 29 = 511 OK? ☐

4. 16 + 67 = 91 OK? ☐

5. 59 + 25 = 74 OK? ☐

6. 51 + 44 = 95 OK? ☐

7. 85 + 56 = 141 OK? ☐

8. 58 + 99 = 147 OK? ☐

9. 73 + 82 = 165 OK? ☐

© Houghton Mifflin Harcourt Publishing Company

2-10 Name _____

Remembering

Solve. Make a proof drawing. **Show your work.**

1. Sara has 58 flower seeds to plant in her garden. Her father has 49 seeds. How many seeds do they have altogether?

   ☐ _____
   label

2. Oliver has a collection of 79 coins. A friend gives him 25 more coins. How many coins does he have in all?

   ☐ _____
   label

Add. Use any method.

3. $\begin{array}{r} 88 \\ +\ 56 \\ \hline \end{array}$ $\begin{array}{r} 75 \\ +\ 49 \\ \hline \end{array}$ $\begin{array}{r} 64 \\ +\ 28 \\ \hline \end{array}$

4. $\begin{array}{r} 99 \\ +\ 88 \\ \hline \end{array}$ $\begin{array}{r} 77 \\ +\ 44 \\ \hline \end{array}$ $\begin{array}{r} 69 \\ +\ 83 \\ \hline \end{array}$

5. **Stretch Your Thinking** Write a 2-digit addition exercise and find the sum.

   Example: $\begin{array}{r} 47 \\ +\ 56 \\ \hline 103 \end{array}$

© Houghton Mifflin Harcourt Publishing Company

2-11 Name

Homework

Here are some more fruits and vegetables from the Farm Stand. Answer the questions below. Then draw the money amount. The first one is done for you.

Apples 79¢	Eggplant 96¢	Pears 58¢	Green Onions 67¢	Oranges 85¢
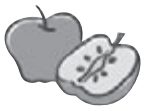	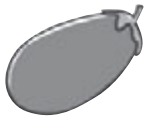	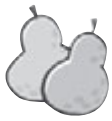	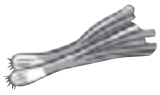	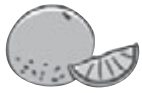

How much would you spend if you wanted to buy

1. apples and oranges? 164 ¢

$ 1.64

1 dollar

10 10 10 10 10 10

1 1 1 1

2. apples and green onions? _____ ¢

$ _____

3. pears and green onions? _____ ¢

$ _____

4. eggplant and oranges? _____ ¢

$ _____

© Houghton Mifflin Harcourt Publishing Company

2-11 Name

Remembering

Add. Use any method.

1. $\begin{array}{r} 76 \\ +\ 38 \\ \hline \end{array}$ $\begin{array}{r} 52 \\ +\ 39 \\ \hline \end{array}$ $\begin{array}{r} 67 \\ +\ 88 \\ \hline \end{array}$

2. $\begin{array}{r} 28 \\ +\ 96 \\ \hline \end{array}$ $\begin{array}{r} 74 \\ +\ 39 \\ \hline \end{array}$ $\begin{array}{r} 51 \\ +\ 89 \\ \hline \end{array}$

Be the helper. Is the answer OK? Write *yes* or *no*.
If *no*, fix the mistakes and write the correct answer.

3. $\begin{array}{r} 28 \\ +\ 66 \\ \hline 94 \end{array}$ OK? ☐

4. $\begin{array}{r} 61 \\ +\ 38 \\ \hline 109 \end{array}$ OK? ☐

5. $\begin{array}{r} 57 \\ +\ 89 \\ \hline 147 \end{array}$ OK? ☐

6. $\begin{array}{r} 33 \\ +\ 67 \\ \hline 90 \end{array}$ OK? ☐

7. $\begin{array}{r} 82 \\ +\ 79 \\ \hline 161 \end{array}$ OK? ☐

8. $\begin{array}{r} 54 \\ +\ 95 \\ \hline 159 \end{array}$ OK? ☐

9. **Stretch Your Thinking** Doris buys some apples for 69¢ and some pears for 78¢. She gives the cashier $1.50. Does she give the cashier enough money? Explain.

_____

© Houghton Mifflin Harcourt Publishing Company

2-12 Name

Homework

Under the coins, write the total amount of money so far.
Then write the total using $. The first one is done for you.

1.

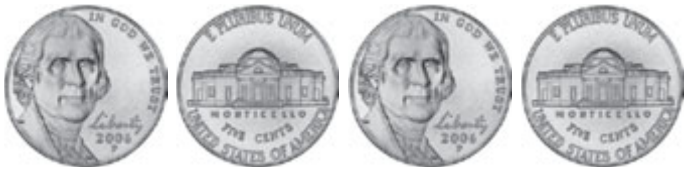

5¢ 5¢ 5¢ 5¢

5¢ 10¢ 15¢ 20¢ $ 0 . 2 0 total

2.

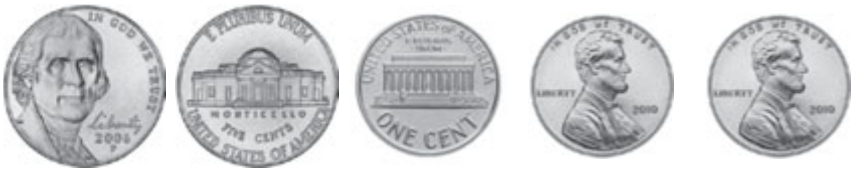

5¢ 5¢ 1¢ 1¢ 1¢

_____ _____ _____ _____ _____ $ ___ . ___ ___ total

3.

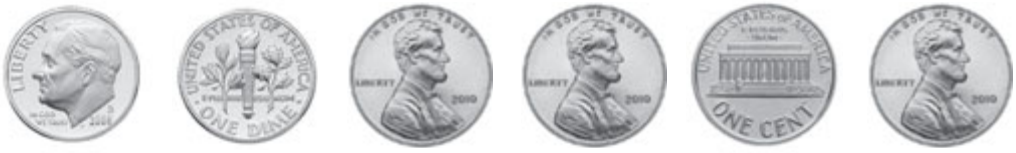

10¢ 10¢ 1¢ 1¢ 1¢ 1¢

_____ _____ _____ _____ _____ _____ $ ___ . ___ ___ total

4.

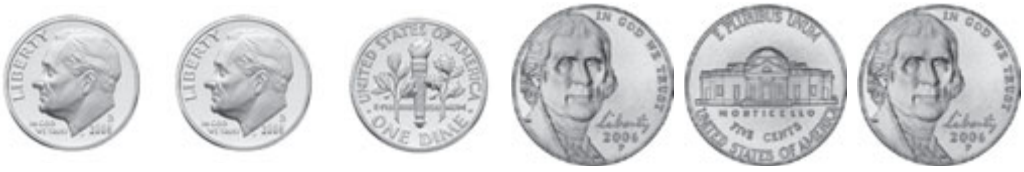

10¢ 10¢ 10¢ 5¢ 5¢ 5¢

_____ _____ _____ _____ _____ _____ $ ___ . ___ ___ total

5. Troy has 1 dime, 5 nickels, and 4 pennies.
Draw (10)s, (5)s, and (1)s.

Write the total amount of money. $ ___ . ___ ___ total

© Houghton Mifflin Harcourt Publishing Company

2-12 Name

Remembering

Add. Use any method.

1. $\begin{array}{r} 68 \\ +\ 57 \\ \hline \end{array}$ $\begin{array}{r} 85 \\ +\ 29 \\ \hline \end{array}$ $\begin{array}{r} 94 \\ +\ 76 \\ \hline \end{array}$

Be the helper. Is the answer OK? Write *yes* or *no*.
If *no*, fix the mistakes and write the correct answer.

2. $\begin{array}{r} 52 \\ +\ 74 \\ \hline 126 \end{array}$ OK? ☐

3. $\begin{array}{r} 84 \\ +\ 46 \\ \hline 140 \end{array}$ OK? ☐

4. $\begin{array}{r} 63 \\ +\ 69 \\ \hline 122 \end{array}$ OK? ☐

Answer the questions below. Then draw the money amount.

5. Dino bought a bunch of carrots for 89¢ and some celery for 78¢. How much did he spend?

_____

6. Tina bought a bunch of carrots for 88¢ and some celery for 58¢. How much did she spend?

_____

7. **Stretch Your Thinking** Draw 10 coins to show an amount between 50¢ and $1.00. Use only (10), (5), and (1). Make sure it is the fewest number of coins for that amount.

© Houghton Mifflin Harcourt Publishing Company

2-13

Homework

Name _____

Add.

1. $\begin{array}{r} 42 \\ +\ 54 \\ \hline \end{array}$

2. $\begin{array}{r} 19 \\ +\ 64 \\ \hline \end{array}$

3. $\begin{array}{r} 58 \\ +\ 32 \\ \hline \end{array}$

4. $\begin{array}{r} 70 \\ +\ 23 \\ \hline \end{array}$

5. $\begin{array}{r} 29 \\ +\ 29 \\ \hline \end{array}$

6. $\begin{array}{r} 47 \\ +\ 34 \\ \hline \end{array}$

7. $\begin{array}{r} 38 \\ +\ 62 \\ \hline \end{array}$

8. $\begin{array}{r} 51 \\ +\ 20 \\ \hline \end{array}$

9. $\begin{array}{r} 82 \\ +\ 17 \\ \hline \end{array}$

10. Explain how you found the sum for Exercise 7.

_____

_____

_____

© Houghton Mifflin Harcourt Publishing Company

2-13 Name

Remembering

Solve. Make a proof drawing. **Show your work.**

1. Sal goes to a plant nursery and sees 57 apple trees and 79 pear trees. How many trees does he see in all?

☐ _____
label

2. Carol has a bag of red and yellow marbles. 48 of them are red and 63 of them are yellow. How many marbles does she have in total?

☐ _____
label

Add. Use any method.

3. $\begin{array}{r} 47 \\ +\ 77 \\ \hline \end{array}$ $\begin{array}{r} 91 \\ +\ 29 \\ \hline \end{array}$ $\begin{array}{r} 38 \\ +\ 67 \\ \hline \end{array}$

Be the helper. Is the answer OK? Write *yes* or *no*. If *no*, fix the mistakes and write the correct answer.

4. $\begin{array}{r} 57 \\ +\ 49 \\ \hline 106 \end{array}$ OK? ☐

5. $\begin{array}{r} 72 \\ +\ 39 \\ \hline 101 \end{array}$ OK? ☐

6. $\begin{array}{r} 63 \\ +\ 78 \\ \hline 142 \end{array}$ OK? ☐

7. **Stretch Your Thinking** Write an addition word problem using two 2-digit numbers. Solve the problem. Show your work.

_____

_____

© Houghton Mifflin Harcourt Publishing Company

2-14

Homework

Name _____

Add.

1. 19 + 26 + 31 = _____

2. 25 + 36 + 27 = _____

3. 28 + 35 + 23 + 38 = _____

4. 17 + 44 + 56 + 30 = _____

© Houghton Mifflin Harcourt Publishing Company

2-14 Name

Remembering

Add. Use any method.

1. $\begin{array}{r} 90 \\ +\ 80 \\ \hline \end{array}$ $\begin{array}{r} 69 \\ +\ 59 \\ \hline \end{array}$ $\begin{array}{r} 65 \\ +\ 38 \\ \hline \end{array}$

2. $\begin{array}{r} 35 \\ +\ 89 \\ \hline \end{array}$ $\begin{array}{r} 53 \\ +\ 66 \\ \hline \end{array}$ $\begin{array}{r} 77 \\ +\ 91 \\ \hline \end{array}$

Be the helper. Is the answer OK? Write *yes* or *no*.
If *no*, fix the mistakes and write the correct answer.

3. $\begin{array}{r} 58 \\ +\ 86 \\ \hline 144 \end{array}$ OK? ☐

4. $\begin{array}{r} 71 \\ +\ 68 \\ \hline 149 \end{array}$ OK? ☐

5. $\begin{array}{r} 87 \\ +\ 99 \\ \hline 185 \end{array}$ OK? ☐

6. Add. Explain how you found the sum.

$\begin{array}{r} 64 \\ +\ 36 \\ \hline \end{array}$ _____

_____

_____

7. **Stretch Your Thinking** Write an addition exercise using three 2-digit numbers. Find the sum.

© Houghton Mifflin Harcourt Publishing Company

2-15

Homework

Name _____

Solve each word problem. **Show your work.**

1. Violet returns 4 bottles to the Recycle Center. She gets one nickel for each bottle. How much money does she get?

_____

2. Jesse gets 40¢ for cans he brings to the Recycle Center. He gets 5¢ for each can. How many cans does he bring?

☐ _____
label

3. Rosa brings 25 cans to the Recycling Center. Jorge brings 39 cans. How many cans do they bring altogether?

☐ _____
label

4. Write a word problem of your own that is about recycling and has the answer *85 bottles*.

_____

_____

_____

© Houghton Mifflin Harcourt Publishing Company

2-15 Name _____

Remembering

Under the coins, write the total amount of money so far.
Then write the total using $.

1. 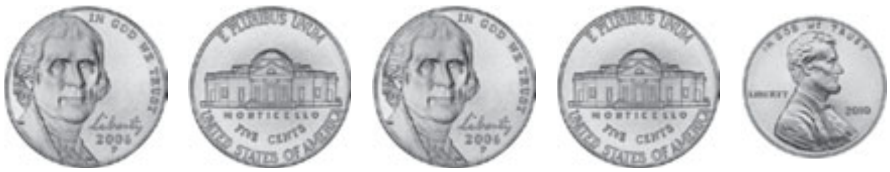

_____ _____ _____ _____ _____ $ ____ . ____ ____

2. 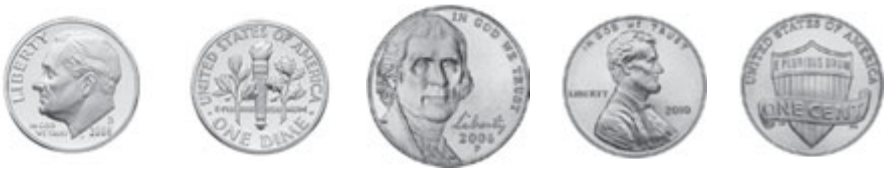

_____ _____ _____ _____ _____ $ ____ . ____ ____

Add.

3. 45
+ 19

4. 76
+ 20

5. 67
+ 23

Add.

6. 22 + 17 + 35 = ☐

7. 15 + 39 + 31 + 49 = ☐

8. **Stretch Your Thinking** Darif wants to buy 3 tickets for a ride at the fair. Each ticket costs 39¢. Darif has $1.28.

How many tickets can he buy? _____

How much money will he spend? _____

© Houghton Mifflin Harcourt Publishing Company

3-1 Name

Homework

Use your centimeter ruler. Measure each horizontal line segment below by marking and counting 1-cm lengths.

1. _____ ☐ cm

2. _____ ☐ cm

3. _____ ☐ cm

4. Draw a line segment 8 cm long. Mark and count 1-cm lengths to check the length.

Measure each vertical line segment below by marking and counting 1-cm lengths.

5. ☐ cm

6. ☐ cm

7. ☐ cm

© Houghton Mifflin Harcourt Publishing Company

3-1 Name _____

Remembering

Make a ten to find the total.

1. 4 + 7 = ☐ 4 + 8 = ☐ 9 + 5 = ☐

2. 8 + 5 = ☐ 7 + 9 = ☐ 6 + 7 = ☐

Draw lines to make pairs.
Write odd or even.

3. 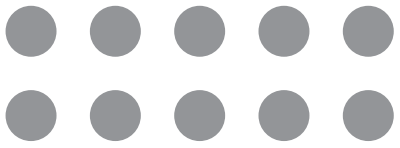

_____

4. 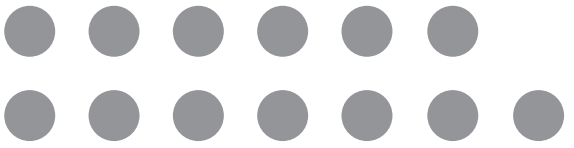

_____

Add.

5. 30 + 60 = _____ 50 + 20 = _____ 10 + 90 = _____

3 + 6 = _____ 5 + 2 = _____ 1 + 9 = _____

6. **Stretch Your Thinking** Ryan measures the length of his pen. He places the end of the pen at the 1-inch mark of a ruler. Tell why the measurement will be wrong.

_____

_____

_____

© Houghton Mifflin Harcourt Publishing Company

3-2

Homework

Name _____

Look for shapes in your home and neighborhood.

1. List or draw objects that show squares.

2. List or draw objects that show rectangles.

3. List or draw objects that show triangles.

4. List or draw objects that show pentagons.

5. List or draw objects that show hexagons.

© Houghton Mifflin Harcourt Publishing Company

3-2 Name

Remembering

Find the unknown addend (unknown partner).

1. $4 + \square = 12$ $8 + \square = 15$ $14 - \square = 9$

2. $6 + \square = 12$ $5 + \square = 11$ $13 - \square = 7$

Find the total or partner.

3.

7	6	9	16	12	17
+ 4	+ 8	+ 4	− 8	− 3	− 9

What numbers are shown?

H = Hundreds, T = Tens, O = Ones

4. 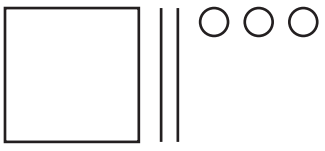

____ H ____ T ____ O

____ = ____ + ____ + ____

5. 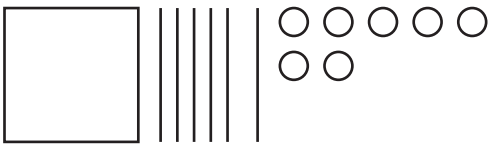

____ H ____ T ____ O

____ = ____ + ____ + ____

6. **Stretch Your Thinking** Ian has 2 long straws and 2 short straws. How can he use all of the straws to make a triangle?

_____

_____

_____

© Houghton Mifflin Harcourt Publishing Company

3-3 Name

Homework

Use a centimeter ruler. Find the distance around each shape.

1.

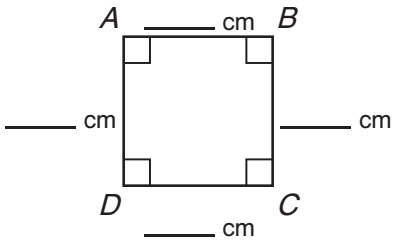

_____ cm + _____ cm + _____ cm + _____ cm

= _____ cm

2.

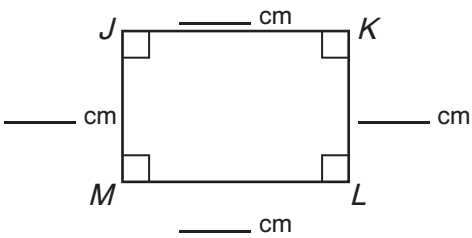

_____ cm + _____ cm + _____ cm + _____ cm

= _____ cm

Estimate and then measure each side.
Then find the distance around the rectangle.

3. a.

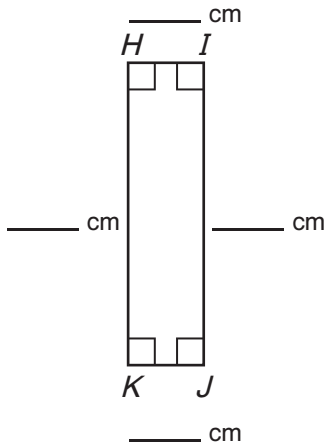

Complete the table. Use a centimeter ruler to measure.

Side	Estimate	Measure
HI		
IJ		
JK		
KH		

b. Find the distance around the rectangle.

_____ cm + _____ cm + _____ cm + _____ cm = _____ cm

© Houghton Mifflin Harcourt Publishing Company

3-3 Name

Remembering

Write the unknown addend (unknown partner).

1. $5 + \square = 13$ $4 + \square = 12$ $13 - \square = 7$

2. $8 + \square = 14$ $8 + \square = 17$ $16 - \square = 7$

Solve. Make a proof drawing. **Show your work.**

3. Coach Walker gets a shipment of 153 uniforms. He puts them in boxes of 10. How many boxes can he fill? How many uniforms will be left over?

$\square$ boxes $\square$ uniforms left over

4. Draw a line segment 7 cm long. Mark and count 1-cm lengths to check the length.

5. **Stretch Your Thinking** Alex has a small notebook that is shaped like a rectangle. She knows one side is 6 cm and another side is 4 cm. Explain how to find the distance around the notebook without using a ruler.

© Houghton Mifflin Harcourt Publishing Company

3-4 Name

Homework

Estimate and measure each side. Then find the distance around the triangle.

1. a.

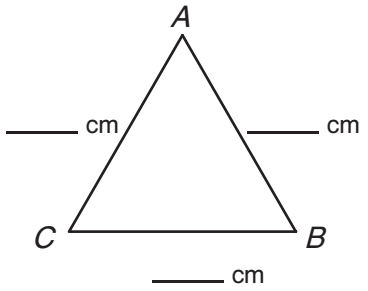

Complete the table.

Side	Estimate	Measure
AB		
BC		
CA		

b. Find the distance around the triangle.

_____ cm + _____ cm + _____ cm = _____ cm

2. a.

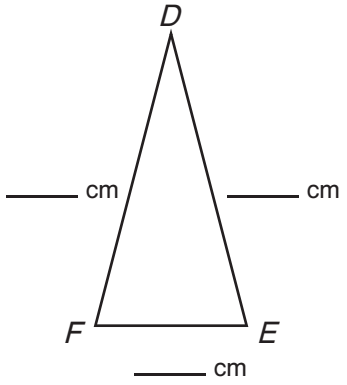

Complete the table.

Side	Estimate	Measure
DE		
EF		
FD		

b. Find the distance around the triangle.

_____ cm + _____ cm + _____ cm = _____ cm

3. a.

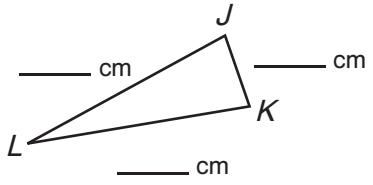

Complete the table.

Side	Estimate	Measure
JK		
KL		
LJ		

b. Find the distance around the triangle.

_____ cm + _____ cm + _____ cm = _____ cm

© Houghton Mifflin Harcourt Publishing Company

3-4 Name

Remembering

Find the total or partner.

1.

8	4	6	14	13	16
+ 5	+ 7	+ 6	− 5	− 7	− 9

Make a drawing for each number. Write <, >, or =.

2. 131 ◯ 122

3. 27 ◯ 35

4. List or draw objects that show rectangles.

5. **Stretch Your Thinking** Draw and label two different triangles. Each shape should have a distance around it of 12 cm.

© Houghton Mifflin Harcourt Publishing Company

3-5

Homework

Name _____

Name the shapes using the words in the box.

cube	quadrilateral	pentagon	hexagon

1. 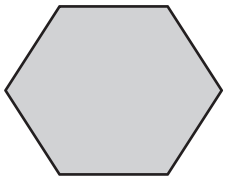

_____

2. 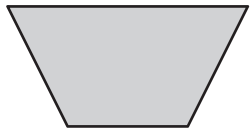

_____

3. 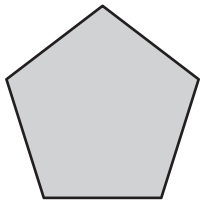

_____

4. 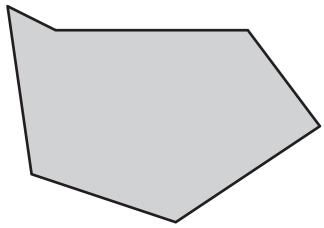

_____

5. 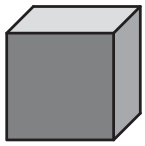

_____

6. 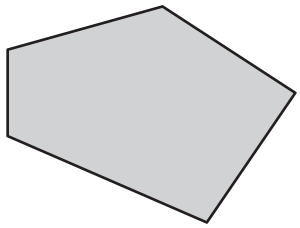

_____

7. 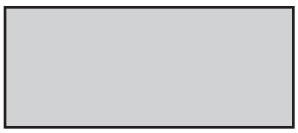

_____

8. 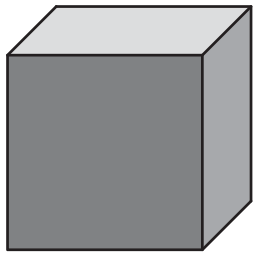

_____

© Houghton Mifflin Harcourt Publishing Company

3-5 Name

Remembering

Make a drawing. Write an equation. Solve the problem. **Show your work.**

1. Tanya bakes 12 muffins. She sells 9 of them at the bake sale. How many muffins does she have now?

☐ _____
label

Add.

2. $\begin{array}{r} 53 \\ +\ 28 \\ \hline \end{array}$

3. $\begin{array}{r} 87 \\ +\ 45 \\ \hline \end{array}$

4. $\begin{array}{r} 36 \\ +\ 79 \\ \hline \end{array}$

Estimate and then measure each side.
Then find the distance around the rectangle.

5. a.

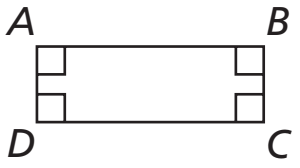

Complete the table. Use a centimeter ruler to measure.

Side	Estimate	Measure
AB		
BC		
CD		
DA		

b. Find the distance around the rectangle.

_____ cm + _____ cm + _____ cm + _____ cm = _____ cm

6. **Stretch Your Thinking** Write all the names you can think of that could describe a four-sided shape.

_____

_____

© Houghton Mifflin Harcourt Publishing Company

3-6

Homework

Name _____

Complete the table. Estimate the height of six people, pets, or objects. Find the actual heights. Choose the nearest centimeter endpoint. Then, measure the difference between your estimate and the actual measurement.

Person, Pet, or Object	Estimated Height (cm)	Actual Height (cm)	Difference Between Estimated and Actual Height (cm)

© Houghton Mifflin Harcourt Publishing Company

3-6 Name

Remembering

Make a drawing. Write an equation. Solve the problem. **Show your work.**

1. Chase has some music CDs. 9 of them are rock music. The other 8 are pop music. How many CDs does Chase have?

☐ _____
label

Add. Use any method.

2. $\begin{array}{r} 68 \\ +\ 35 \\ \hline \end{array}$

3. $\begin{array}{r} 52 \\ +\ 79 \\ \hline \end{array}$

4. $\begin{array}{r} 84 \\ +\ 86 \\ \hline \end{array}$

Estimate and then measure each side.
Then find the distance around the triangle.

5.

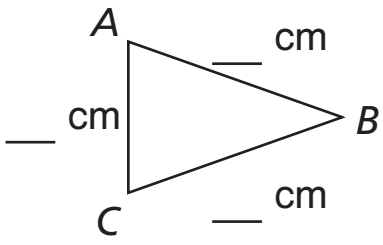

a. Complete the table.

Side	Estimate	Measure
AB		
BC		
CA		

b. Find the distance around the triangle.

_____ cm + _____ cm + _____ cm = _____ cm

6. **Stretch Your Thinking** Find two items in the classroom whose lengths you estimate to have a difference of 3 cm. Then measure each item.

Item 1 Estimate: _____ cm Measure: _____ cm

Item 2 Estimate: _____ cm Measure: _____ cm

Difference between Item 1 and Item 2: _____ cm

© Houghton Mifflin Harcourt Publishing Company

3-7 Name

Homework

1. Find five objects at home to measure in inches.
Choose objects that are less than 1 yard (36 in.) long.
Estimate and measure the length of each object.
Measure to the nearest inch. Complete the table.

Object	Estimated Length (in.)	Measured Length (in.)

2.

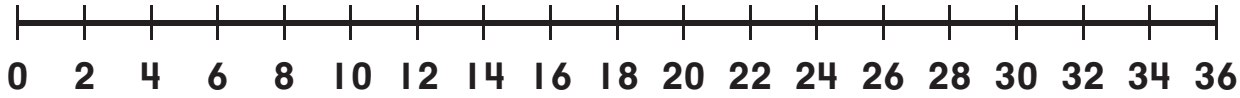

Plot the data from the last column in Exercise 1 on the line plot.

Length of Objects (inches)

3. Find five objects at home to measure in feet or yards.
Complete the table. Remember to include units with your measurements.

Object	Estimated Length	Measured Length

© Houghton Mifflin Harcourt Publishing Company

3-7 Name

Remembering

Make a matching drawing or draw comparison bars. Solve the problem. **Show your work.**

1. Erin has 6 grapes. Cody has 8 more grapes than Erin. How many grapes does Cody have?

☐ _____

label

Under the coins, write the total amount of money so far. Then write the total using $.

2.

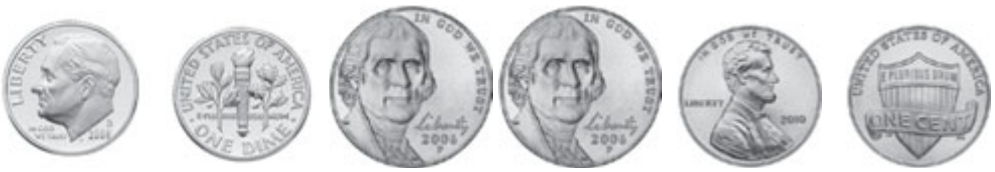

10¢ 10¢ 5¢ 5¢ 1¢ 1¢

_____ _____ _____ _____ _____ _____ $ ___ . ___ ___

total

Label the shapes using the words in the box.

cube	quadrilateral	pentagon	hexagon

3.

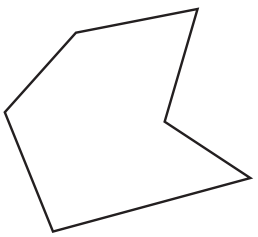

_____

4.

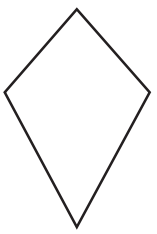

_____

5. Stretch Your Thinking Explain why we use rulers instead of hands or fingers to measure things.

_____

_____

_____

© Houghton Mifflin Harcourt Publishing Company

3-8 Name

Homework

1.

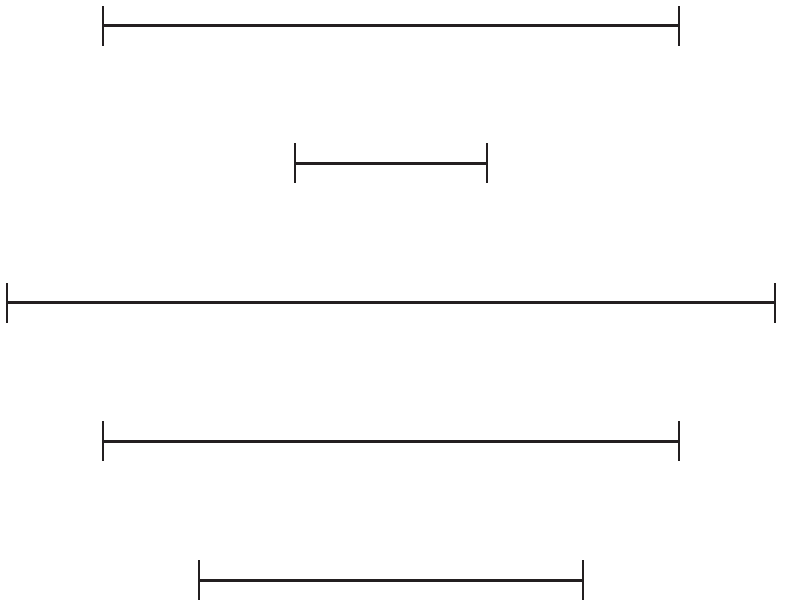

Measure each line segment.

_____ in.

_____ in.

_____ in.

_____ in.

_____ in.

2.

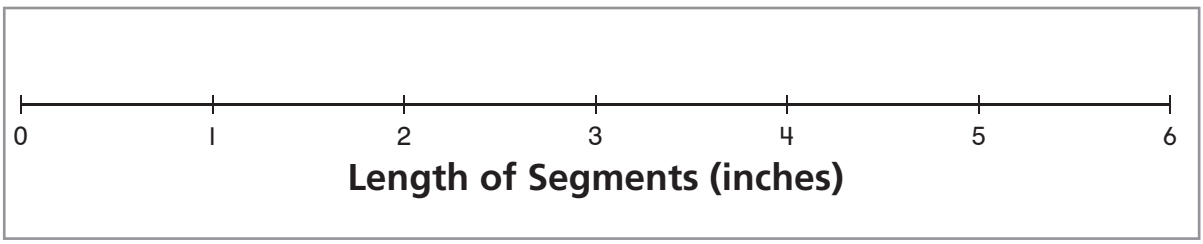

Show the data from Exercise 1 on this line plot.

3.

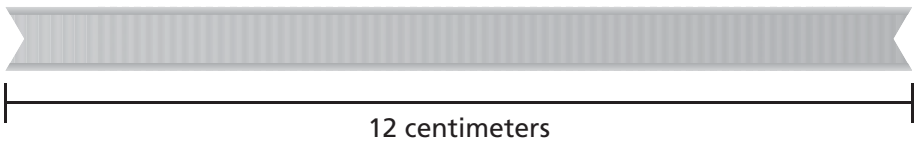

Ring *more* or *less*.

The number of inches will be *more less* than the number of centimeters.

© Houghton Mifflin Harcourt Publishing Company

3-8 Name

Remembering

Solve the problem. **Show your work.**

1. Mya has a stack of 15 cups. There are 7 short cups and some tall cups in the stack. She uses 3 tall cups. How many tall cups are in the stack now?

☐ _____
label

Add.

2. $\begin{array}{r} 74 \\ +\ 15 \\ \hline \end{array}$

3. $\begin{array}{r} 47 \\ +\ 26 \\ \hline \end{array}$

4. $\begin{array}{r} 58 \\ +\ 34 \\ \hline \end{array}$

5. Find two objects to measure in inches. Estimate and measure the length of each object. Measure to the nearest inch. Complete the table.

Object	Estimated length (in.)	Measured length (in.)

6. **Stretch Your Thinking** Juan and Brooke each measured the length of the same paper clip correctly. Juan says the paper clip is about 5. Brooke says it is about 2. Explain how they can both be correct.

_____

_____

© Houghton Mifflin Harcourt Publishing Company

3-9

Homework

Name _____

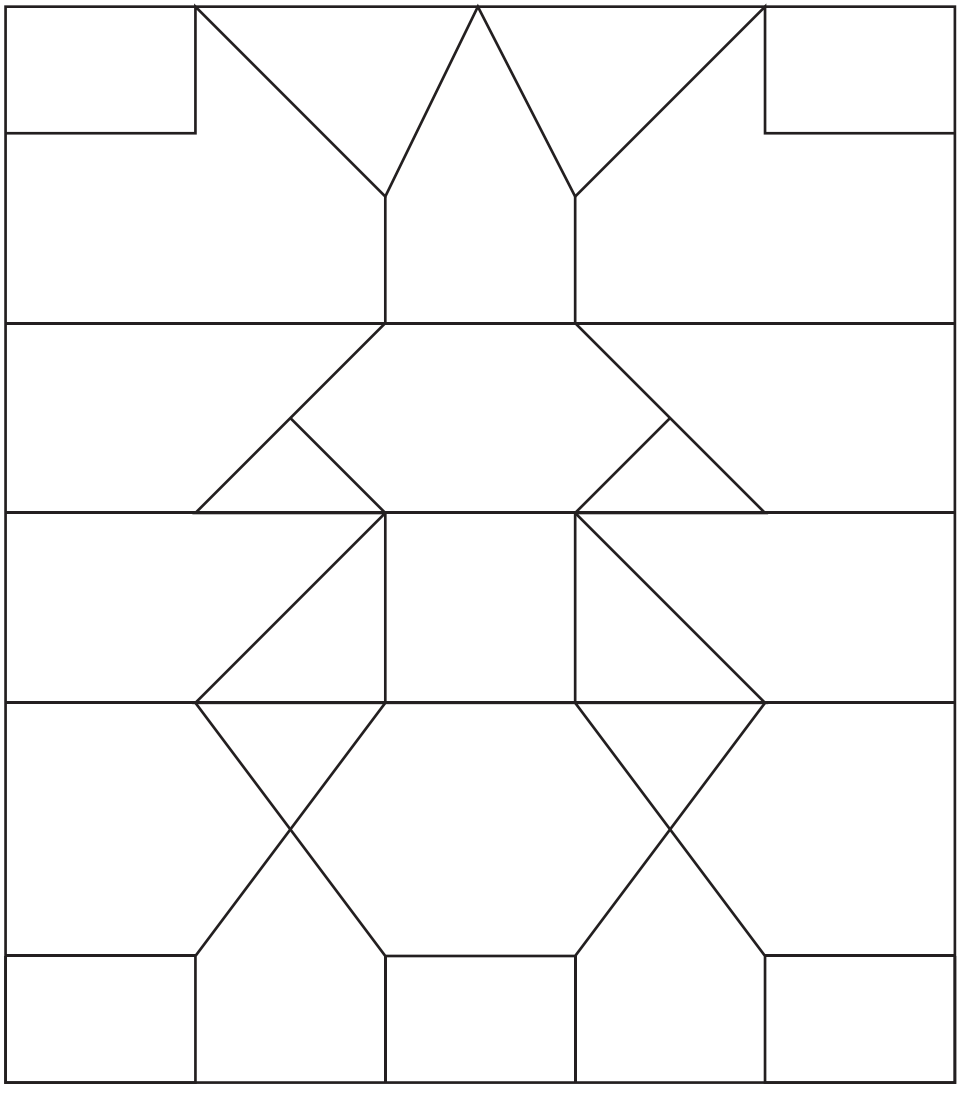

Color the quilt pattern. Use the table below.

Shape	Color
triangle	green
quadrilateral	red
pentagon	purple
hexagon	yellow

© Houghton Mifflin Harcourt Publishing Company

3-9 Name

Remembering

Make a drawing. Write an equation.
Solve the problem. **Show your work.**

1. Evan has 4 markers. That is 7 fewer markers than Jenna has. How many markers does Jenna have?

☐ _____
label

Add.

2. 14 + 22 + 57 = ☐

3. 36 + 18 + 24 = ☐

4.

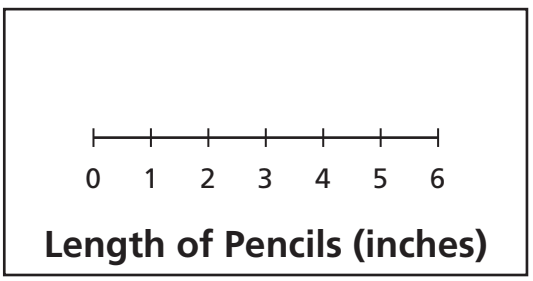

Show the data from the table on the line plot.

Length of Pencils (inches)
5 inches
2 inches
4 inches
3 inches
5 inches

5. **Stretch Your Thinking** Show an example of how you could put two triangles together to make a larger triangle. Show an example of how you can put two triangles together to make a quadrilateral.

© Houghton Mifflin Harcourt Publishing Company

4-1

Homework

Name _____

Draw coins to show 6 different ways to make 25¢ with pennies, nickels, and dimes.

1. 25¢	2. 25¢	3. 25¢
4. 25¢	5. 25¢	6. 25¢

Write how to count the money.

7. 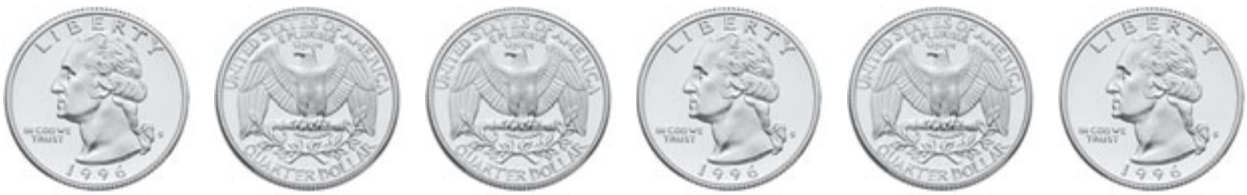

25¢ _____ 50¢ _____ _____ _____ _____ _____

8. 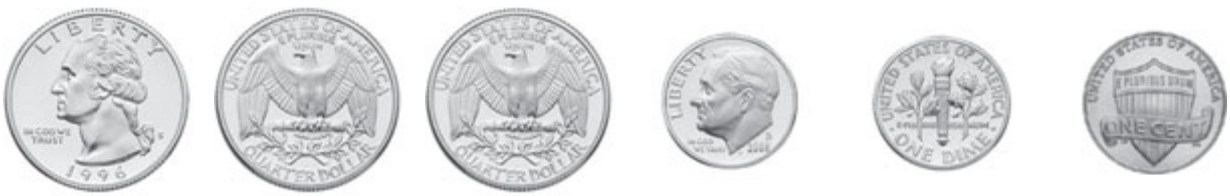

25¢ _____ 50¢ _____ _____ _____ _____ _____

© Houghton Mifflin Harcourt Publishing Company

Name _____

Remembering

1.

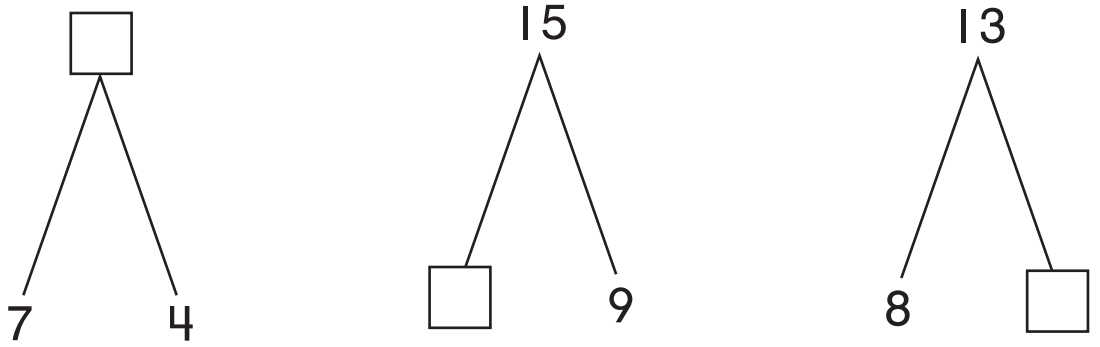

Write two equations for each Math Mountain.

_____ _____ _____

_____ _____ _____

Add.

2. 40 + 60 = _____ 50 + 30 = _____ 10 + 40 = _____

4 + 6 = _____ 5 + 3 = _____ 1 + 4 = _____

3. Draw a line segment 6 cm long.
Mark and count 1-cm lengths to check the length.

4. **Stretch Your Thinking** Elliot counts a group of coins starting with the quarters. His sister counts the same coins. She starts counting the pennies. Will they get the same amount? Explain.

_____

_____

_____

© Houghton Mifflin Harcourt Publishing Company

4-2

Homework

Name _____

Under each picture, write the total amount of money so far.
Then write the total using $.

1.

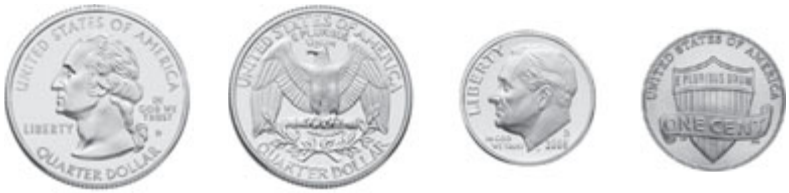

25¢ 25¢ 10¢ 1¢

_____ _____ _____ _____ $ ___.___
total

2.

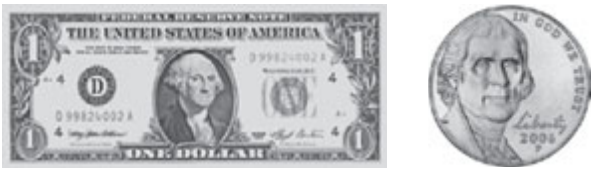

100¢ 5¢

_____ _____ $ ___.___
total

3. Hope has 1 dollar, 1 quarter, 5 dimes, 3 nickels, and 2 pennies. Draw 100 s, 25 s, 10 s, 5 s, and 1 s.

Write the total amount of money. $ ___.___
total

© Houghton Mifflin Harcourt Publishing Company

Name _____

Remembering

1.

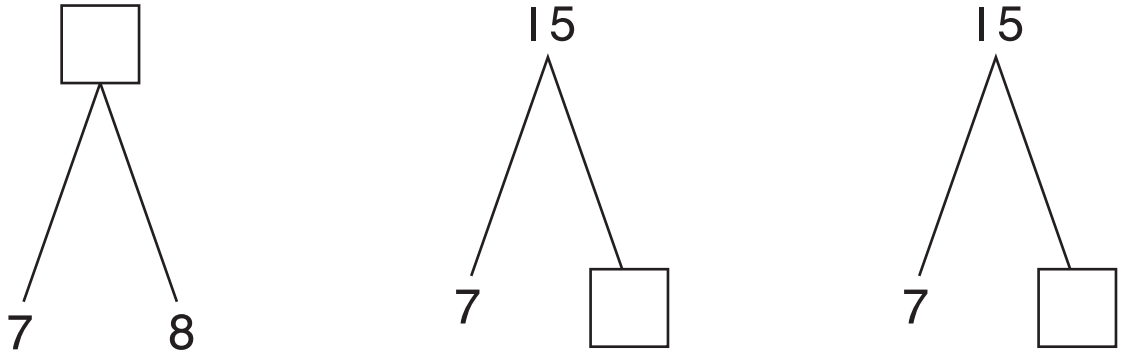

Complete the Math Mountains and equations.

$7 + 8 = \square$ $\quad$ $7 + \square = 15$ $\quad$ $15 - 7 = \square$

Solve. Make a proof drawing. **Show your work.**

2. Susan wins 78 tickets. She needs 10 tickets for each prize. How many prizes can she get? How many tickets will she have left over?

$\square$ prizes $\square$ tickets left over

3.

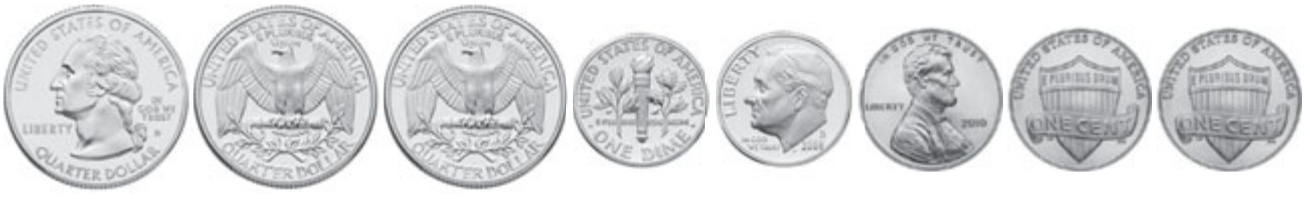

Write how to count the money.

25¢ _____ _____ _____ _____ _____ _____ _____

4. Stretch Your Thinking Maria has $1.35. She has only quarters and nickels. Draw two possible groups of coins Maria could have. Use (25)s to show quarters and (5)s to show nickels.

© Houghton Mifflin Harcourt Publishing Company

4-3

Homework

Name _____

Solve the word problems. Rewrite the 100 or make a drawing. Add to check your answer.

$100 = \overset{90}{\cancel{100}} + \overset{10}{\cancel{0}}$

Tens	Ones
~~10~~ 9	~~0~~ 10

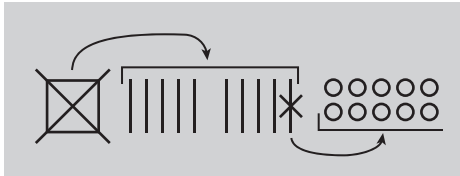

1. There were 100 rubber ducks in the store. The shopkeeper sold 19 of them. How many ducks are in the store now?

Show your work.

☐ _____

label

2. Ben bought 100 napkins for the picnic. There are 26 napkins left after the picnic. How many napkins were used?

☐ _____

label

Find the unknown addend. Check by adding.

3.

100	100	100	100
85 ☐	67 ☐	58 ☐	23 ☐

© Houghton Mifflin Harcourt Publishing Company

4-3 Name

Remembering

Add or subtract.

1.

7	8	12	14	7	17
+ 9	+ 5	− 6	− 6	+ 4	− 9

What number is shown? H = Hundreds, T = Tens, O = Ones

2.

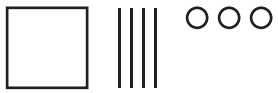

____ H ____ T ____ O

____ = ____ + ____ + ____

3.

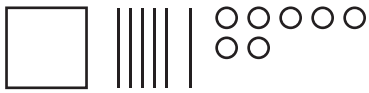

____ H ____ T ____ O

____ = ____ + ____ + ____

Under each picture, write the total amount of money so far. Then write the total using $.

4.

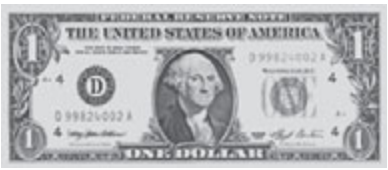

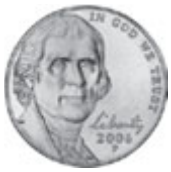

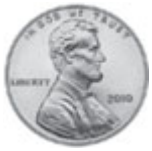

100¢ 5¢ 1¢

_____ _____ _____ $____.____ ____
total

5. Stretch Your Thinking Ed knows this answer is wrong right away. How could he know this?

_____

_____

_____

$$\begin{array}{r} 100 \\ -\ 38 \\ \hline 64 \end{array}$$

© Houghton Mifflin Harcourt Publishing Company

4-4

Homework

Name _____

Solve each word problem. Make a proof drawing if you need to.

Show your work.

1. Amon has 94 tomato seeds. He uses 27 of them for a science project. How many seeds does he have left?

   ☐ _____
   label

2. Benita makes 56 leaf prints. She gives 29 prints to her cousins. How many prints does Benita have now?

   ☐ _____
   label

3. Denise has 71 straws. She uses 33 of them to make a bridge. How many straws does she have left?

   ☐ _____
   label

4. Cedric has 70 sports cards. He gives away 24 cards to his friends. How many cards does Cedric have now?

   ☐ _____
   label

© Houghton Mifflin Harcourt Publishing Company

Name _____

Remembering

Estimate and then measure each side.
Then find the distance around the rectangle.

1.

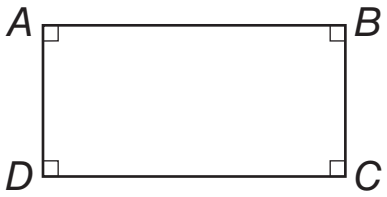

a. Complete the table. Use a centimeter ruler to measure.

Side	Estimate	Measure
AB		
BC		
CD		
DA		

b. Find the distance around the rectangle.

_____ cm + _____ cm + _____ cm + _____ cm = _____ cm

Solve the word problem. Rewrite the 100 or make a drawing. Add to check your answer. **Show your work.**

2. Amy has a box with 100 craft sticks in it. She uses some of them to make a project. There are 64 craft sticks left in the box. How many craft sticks did she use?

☐ _____
label

---

3. Stretch Your Thinking Write a subtraction word problem with 29 as the answer.

_____

_____

_____

© Houghton Mifflin Harcourt Publishing Company

4-5

Homework

Name _____

Expanded Method

$$\begin{array}{rcl} & & 80 + 13 \\ 93 & = & \cancel{90} + \cancel{3} \\ -\ 57 & = & 50 + 7 \\ \hline & & 30 + 6 = 36 \end{array}$$

Ungroup First Method

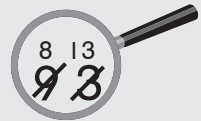

$$\begin{array}{r} 9\ 3 \\ -\ 5\ 7 \\ \hline 3\ 6 \end{array}$$

Proof Drawing

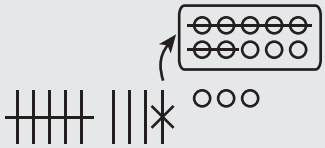

Subtract using any method.

1. $\begin{array}{r} 3\ 8 \\ -\ 2\ 1 \\ \hline \end{array}$

2. $\begin{array}{r} 5\ 7 \\ -\ 3\ 9 \\ \hline \end{array}$

3. $\begin{array}{r} 9\ 5 \\ -\ 6\ 4 \\ \hline \end{array}$

4. $\begin{array}{r} 5\ 0 \\ -\ 1\ 3 \\ \hline \end{array}$

5. $\begin{array}{r} 6\ 8 \\ -\ 1\ 5 \\ \hline \end{array}$

6. $\begin{array}{r} 7\ 7 \\ -\ 2\ 9 \\ \hline \end{array}$

7. $\begin{array}{r} 7\ 4 \\ -\ 4\ 8 \\ \hline \end{array}$

8. $\begin{array}{r} 8\ 4 \\ -\ 4\ 9 \\ \hline \end{array}$

© Houghton Mifflin Harcourt Publishing Company

4-5 Name

Remembering

Write the unknown addend (partner).

1. 5 + ☐ = 13 15 − 9 = ☐ 4 + ☐ = 11

2. 6 + ☐ = 10 13 − 6 = ☐ 12 − 7 = ☐

3.

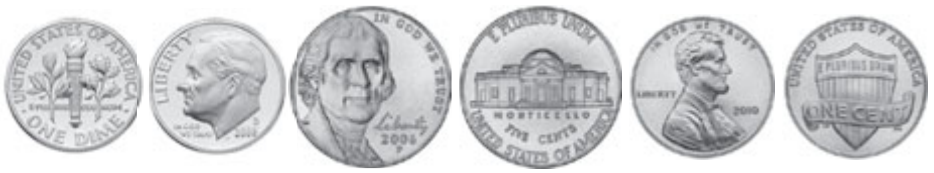

Under the coins, write the total amount of money so far. Then write the total using $.

_____ _____ _____ _____ _____ _____ total $ ____ . ____ ____ total

Solve the word problem. Make a proof drawing if you need to.

Show your work.

4. Jackson has 62 pennies in his jar. He spends 38 of them. How many pennies does he have now?

☐ _____ label

5. **Stretch Your Thinking** How do you know if you need to ungroup a ten for ones when subtracting?

_____

_____

_____

_____

© Houghton Mifflin Harcourt Publishing Company

4-6

Homework

Name _____

Subtract.

1. $\begin{array}{r} 87 \\ -\ 59 \\ \hline \end{array}$

2. $\begin{array}{r} 63 \\ -\ 14 \\ \hline \end{array}$

3. $\begin{array}{r} 55 \\ -\ 18 \\ \hline \end{array}$

4. $\begin{array}{r} 73 \\ -\ 17 \\ \hline \end{array}$

5. $\begin{array}{r} 83 \\ -\ 12 \\ \hline \end{array}$

6. $\begin{array}{r} 99 \\ -\ 35 \\ \hline \end{array}$

7. $\begin{array}{r} 62 \\ -\ 55 \\ \hline \end{array}$

8. $\begin{array}{r} 71 \\ -\ 49 \\ \hline \end{array}$

9. $\begin{array}{r} 45 \\ -\ 26 \\ \hline \end{array}$

10. $\begin{array}{r} 50 \\ -\ 11 \\ \hline \end{array}$

11. $\begin{array}{r} 92 \\ -\ 44 \\ \hline \end{array}$

12. $\begin{array}{r} 75 \\ -\ 52 \\ \hline \end{array}$

© Houghton Mifflin Harcourt Publishing Company

4-6 Name

Remembering

Make a drawing. Write an equation. Solve the problem. **Show your work.**

1. Lily has 14 markers. Her sister took some. Now Lily has 8 markers. How many did Lily's sister take?

_____ label

Add.

2. $\begin{array}{r} 57 \\ +\ 35 \\ \hline \end{array}$ $\begin{array}{r} 73 \\ +\ 48 \\ \hline \end{array}$ $\begin{array}{r} 89 \\ +\ 61 \\ \hline \end{array}$

Subtract using any method.

3. $\begin{array}{r} 64 \\ -\ 27 \\ \hline \end{array}$ $\begin{array}{r} 95 \\ -\ 37 \\ \hline \end{array}$ $\begin{array}{r} 70 \\ -\ 41 \\ \hline \end{array}$

4. **Stretch Your Thinking** Write and solve a subtraction exercise where you do not ungroup. Write and solve a subtraction exercise where you must ungroup.

	Ungroup

© Houghton Mifflin Harcourt Publishing Company

4-7 Name

Homework

Solve each word problem. Draw a proof drawing if you need to.

Show your work.

1. There are 200 water bottles on a table. The runners in a race take 73 of them. How many water bottles are left on the table?

_____ _____
label

2. There are 200 weeds in Kelly's garden. Her little sister pulls out 44 of them. How many weeds are still in the garden?

_____ _____
label

Subtract.

3. 200 − 66

4. 200 − 82

5. 200 − 54

6. 200 − 95

7. 200 − 38

8. 200 − 47

© Houghton Mifflin Harcourt Publishing Company

4-7 Name

Remembering

Make a drawing. Write an equation. Solve the problem.

Show your work.

1. Sean finds 5 orange leaves and some yellow leaves. He finds 14 leaves in all. How many yellow leaves does he find?

☐ _____
label

Add. Use any method.

2. $\begin{array}{r} 48 \\ +\ 75 \\ \hline \end{array}$ $\begin{array}{r} 64 \\ +\ 46 \\ \hline \end{array}$ $\begin{array}{r} 74 \\ +\ 89 \\ \hline \end{array}$

Subtract.

3. $\begin{array}{r} 56 \\ -\ 19 \\ \hline \end{array}$ $\begin{array}{r} 82 \\ -\ 53 \\ \hline \end{array}$ $\begin{array}{r} 61 \\ -\ 46 \\ \hline \end{array}$

4. **Stretch Your Thinking** Suppose you subtract a 2-digit number from 200. Will you have to ungroup hundreds or tens? Explain. Give an example.

_____

_____

_____

_____

_____

© Houghton Mifflin Harcourt Publishing Company

4-8

Homework

Name _____

Decide if you need to ungroup. Then subtract.

1. 147 − 32

2. 147 − 38

3. 147 − 48

4. 126 − 54

5. 126 − 57

6. 126 − 97

7. 187 − 46

8. 187 − 49

9. 187 − 99

10. 172 − 35

11. 172 − 85

12. 172 − 31

© Houghton Mifflin Harcourt Publishing Company

Name _____

Remembering

Make a drawing. Write an equation. Solve the problem.

Show your work.

1. The coach gives out 8 large water bottles and 8 small water bottles. How many water bottles does the coach give out?

☐ _____
label

Add. Use any method.

2. $\begin{array}{r} 66 \\ +\ 77 \\ \hline \end{array}$ $\begin{array}{r} 97 \\ +\ 84 \\ \hline \end{array}$ $\begin{array}{r} 53 \\ +\ 79 \\ \hline \end{array}$

Subtract.

3. $\begin{array}{r} 200 \\ -\ 41 \\ \hline \end{array}$ $\begin{array}{r} 200 \\ -\ 73 \\ \hline \end{array}$ $\begin{array}{r} 200 \\ -\ 57 \\ \hline \end{array}$

4. **Stretch Your Thinking** Use the numbers below to complete the subtraction problem. Place the numbers so that you must ungroup two times. Then subtract.

3 **6** **9** **5**

$$\begin{array}{r} 1\ \square\ \square \\ -\ \square\ \square \\ \hline \square\ \square \end{array}$$

© Houghton Mifflin Harcourt Publishing Company

4-9 Name

Homework

Decide if you need to ungroup. Then subtract.

1. 130 − 99

2. 150 − 39

3. 160 − 67

4. 108 − 88

5. 120 − 83

6. 101 − 72

Solve each word problem. **Show your work.**

7. There were 120 nickels in a jar. Janice took out 49 nickels. How many nickels are in the jar now?

☐ _____
label

8. Last week, there were 109 books at the bookstore. So far, 25 books have been sold. How many books have not been sold?

☐ _____
label

© Houghton Mifflin Harcourt Publishing Company

4-9 Name

Remembering

Add. Use doubles.

1. 6 + 7 = ☐ 8 + 7 = ☐ 6 + 5 = ☐

2. 9 + 7 = ☐ 11 + 9 = ☐ 8 + 6 = ☐

Estimate and then measure each side.
Then find the distance around the triangle.

3.

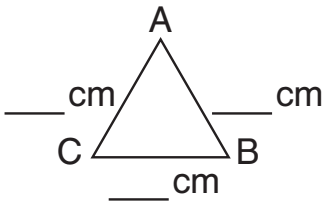

a. Complete the table.

Side	Estimate	Measure
AB		
BC		
CA		

b. Find the distance around the triangle.

_____ cm + _____ cm + _____ cm = _____ cm

Decide if you need to ungroup. Then subtract.

4. 169 − 44 185 − 79 132 − 68

5. **Stretch Your Thinking** Look at Evan's subtraction problem. What did he do wrong? Find the correct answer.

107
− 68
49

_____

_____

© Houghton Mifflin Harcourt Publishing Company

4-10 **Homework**

Name _____

What would you like to buy? First, see how much money you have. Pay for the item. How much money do you have left?

Yard Sale

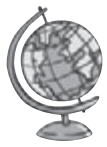

Globe
85¢

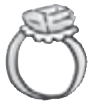

Ring
67¢

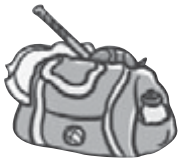

Sports Bag
98¢

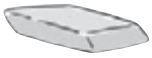

Eraser
79¢

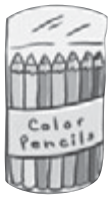

Color Pencils
66¢

1. I have 124¢ in my pocket.

I bought the _____.

$$\begin{array}{r} 124¢ \\ - \quad ¢ \\ \hline \end{array}$$

I have _____ ¢ left.

2. I have 152¢ in my pocket.

I bought the _____.

$$\begin{array}{r} 152¢ \\ - \quad ¢ \\ \hline \end{array}$$

I have _____ ¢ left.

3. I have 145¢ in my pocket.

I bought the _____.

$$\begin{array}{r} 145¢ \\ - \quad ¢ \\ \hline \end{array}$$

I have _____ ¢ left.

4. I have 131¢ in my pocket.

I bought the _____.

$$\begin{array}{r} 131¢ \\ - \quad ¢ \\ \hline \end{array}$$

I have _____ ¢ left.

© Houghton Mifflin Harcourt Publishing Company

4-10 Name

Remembering

Find the total or partner.

1.

7	9	8	15	12	16
+ 6	+ 5	+ 9	− 6	− 8	− 9

Label the shapes using the words in the box.

cube	quadrilateral	pentagon	hexagon

2.

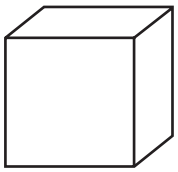

_____

3.

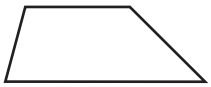

_____

Solve the word problem. **Show your work.**

4. Logan buys a notebook with 106 pages. He uses 29 of the pages. How many pages are not used?

_____
label

5. **Stretch Your Thinking** Kayla has 135¢. She buys a toy and has 78¢ left. What is the price of the toy she buys?

_____

© Houghton Mifflin Harcourt Publishing Company

4-11

Homework

Name _____

Subtract.

1. $\begin{array}{r} 29 \\ -\ 13 \\ \hline \end{array}$

2. $\begin{array}{r} 54 \\ -\ 26 \\ \hline \end{array}$

3. $\begin{array}{r} 75 \\ -\ 25 \\ \hline \end{array}$

4. $\begin{array}{r} 48 \\ -\ 38 \\ \hline \end{array}$

5. $\begin{array}{r} 90 \\ -\ 57 \\ \hline \end{array}$

6. $\begin{array}{r} 17 \\ -\ 8 \\ \hline \end{array}$

7. $\begin{array}{r} 100 \\ -\ 42 \\ \hline \end{array}$

8. $\begin{array}{r} 63 \\ -\ 22 \\ \hline \end{array}$

9. $\begin{array}{r} 97 \\ -\ 59 \\ \hline \end{array}$

10. Explain how you found the difference for Exercise 7.

_____

_____

_____

© Houghton Mifflin Harcourt Publishing Company

4-11 Name _____

Remembering

Make a matching drawing or draw comparison bars. Solve the problem.

Show your work.

1. Jayden has 8 grapes. Ashley has 6 more grapes than Jayden has. How many grapes does Ashley have?

☐ _____
label

Which sticker would you like to buy? First, see how much money you have. Pay for the sticker. How much money do you have left?

Sticker Sale

Smile	Heart	Sun	Moon
78¢	89¢	76¢	97¢

2. I have 132¢ in my pocket.

I bought the _____.

132¢
− ¢

I have _____ ¢ left.

3. I have 164¢ in my pocket.

I bought the _____.

164¢
− ¢

I have _____ ¢ left.

---

4. Stretch Your Thinking Subtract. Which subtraction takes longer to do? Explain.

A 64 − 31

B 92 − 47

_____

© Houghton Mifflin Harcourt Publishing Company

4-12

Homework

Name _____

Draw a Math Mountain to solve each word problem. Show how you add or subtract.

Show your work.

1. Papi has 148 slices of pizza in his shop. He sells 56 slices. How many slices does Papi have left?

☐ _____
label

2. There are 34 children at the park. Then 16 children join them. How many children are at the park now?

☐ _____
label

3. Bella has 19 crayons. She gives 12 of them to her friend. How many crayons does she have left?

☐ _____
label

4. Seventy-nine girls and forty-eight boys are in Grade 2 at Center School. How many children are in Grade 2?

☐ _____
label

© Houghton Mifflin Harcourt Publishing Company

Name _____

Remembering

Make a drawing. Write an equation. Solve the problem.

Show your work.

1. Luke has 7 trucks. Zoe has 6 more trucks than Luke. How many trucks does Zoe have?

☐ _____
label

2.

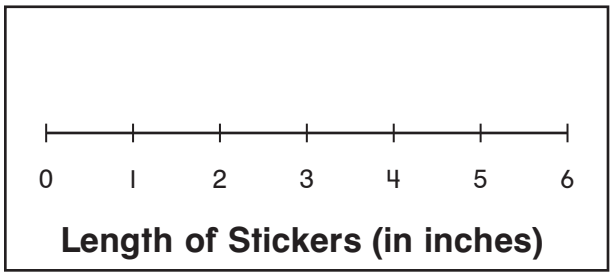

Show the data from the table on the line plot.

Length of Stickers (in inches)
5 inches
3 inches
4 inches
2 inches
3 inches

Subtract.

3. $\begin{array}{r} 54 \\ -\ 31 \\ \hline \end{array}$

4. $\begin{array}{r} 81 \\ -\ 26 \\ \hline \end{array}$

5. $\begin{array}{r} 74 \\ -\ 7 \\ \hline \end{array}$

6. **Stretch Your Thinking** Write and solve a subtraction word problem that starts with 146. The answer should be less than 100.

_____

_____

_____

© Houghton Mifflin Harcourt Publishing Company

4-13

Homework

Name _____

1.

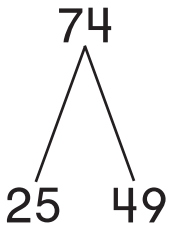

Write all of the equations for 74, 25, and 49.

$25 + 49 = 74$

$74 = 25 + 49$

2.

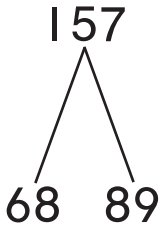

Write all of the equations for 157, 68, and 89.

$68 + 89 = 157$

$157 = 68 + 89$

© Houghton Mifflin Harcourt Publishing Company

Name _____

Remembering

Add in any order. Write the total.

1. 6 + 3 + 5 = ☐ 9 + 2 + 9 = ☐ 3 + 5 + 7 = ☐

2. 8 + 7 + 2 = ☐ 7 + 3 + 8 = ☐ 5 + 8 + 4 = ☐

Make a drawing for each number. Write <, >, or =.

3. 122 ◯ 131

4. 35 ◯ 28

Draw a Math Mountain to solve the word problem. Show how you add or subtract.

Show your work.

5. Berry Elementary School has 127 children. 69 of the children are girls. How many children are boys?

☐ _____
label

6. **Stretch Your Thinking** When would there be only four different equations for a set of Math Mountain numbers? Give an example.

_____

© Houghton Mifflin Harcourt Publishing Company

4-14

Homework

Name _____

Add or subtract. Watch the sign!

1. $\begin{array}{r} 75 \\ +\ 25 \\ \hline \end{array}$

2. $\begin{array}{r} 14 \\ +\ 6 \\ \hline \end{array}$

3. $\begin{array}{r} 47 \\ +\ 38 \\ \hline \end{array}$

4. $\begin{array}{r} 87 \\ -\ 48 \\ \hline \end{array}$

5. $\begin{array}{r} 34 \\ +\ 18 \\ \hline \end{array}$

6. $\begin{array}{r} 27 \\ -\ 8 \\ \hline \end{array}$

7. $\begin{array}{r} 100 \\ -\ 85 \\ \hline \end{array}$

8. $\begin{array}{r} 67 \\ -\ 29 \\ \hline \end{array}$

9. $\begin{array}{r} 58 \\ +\ 37 \\ \hline \end{array}$

10. $\begin{array}{r} 81 \\ -\ 53 \\ \hline \end{array}$

11. $\begin{array}{r} 47 \\ +\ 37 \\ \hline \end{array}$

12. $\begin{array}{r} 99 \\ -\ 39 \\ \hline \end{array}$

© Houghton Mifflin Harcourt Publishing Company

4-14 Name _____

Remembering

Make a drawing. Write an equation. Solve the problem.

Show your work.

1. Mayumi shops with her mom. She puts 8 oranges in the basket. Her mom puts in 7 more oranges. How many oranges are in the basket now?

☐ _____
label

2.

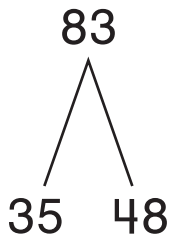

Write all of the equations for 83, 35, 48.

35 + 48 = 83

83 = 35 + 48

3. **Stretch Your Thinking** Allison solved this problem. Is she correct? If not, explain and solve.

$$\begin{array}{r} 46 \\ +\ 17 \\ \hline 53 \end{array}$$

_____

_____

© Houghton Mifflin Harcourt Publishing Company

4-15

Homework

Name _____

Mr. Green wants to buy some things at a flea market. He will pay for the items with one dollar (100 cents). How much change will he get back?

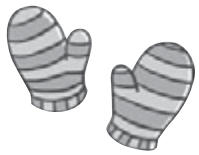

Mittens
17¢

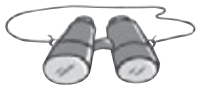

Toy Binoculars
39¢

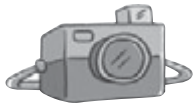

Toy Camera
46¢

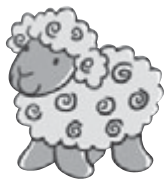

Toy Lamb
28¢

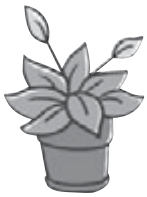

Plant
52¢

1. Mr. Green buys the mittens and the plant.

_____ ¢

+ _____ ¢

Total: _____

100¢ − _____ = _____

His change will be _____ ¢.

2. Mr. Green buys the toy lamb and the toy camera.

_____ ¢

+ _____ ¢

Total: _____

100¢ − _____ = _____

His change will be _____ ¢.

3. Mr. Green buys the toy binoculars and the toy lamb.

_____ ¢

+ _____ ¢

Total: _____

100¢ − _____ = _____

His change will be _____ ¢.

4. Mr. Green buys the toy camera and the plant.

_____ ¢

+ _____ ¢

Total: _____

100¢ − _____ = _____

His change will be _____ ¢.

© Houghton Mifflin Harcourt Publishing Company

4-15 Name

Remembering

Add or subtract.

1. $\begin{array}{r} 5 \\ +\ 4 \\ \hline \end{array}$ $\begin{array}{r} 9 \\ +\ 6 \\ \hline \end{array}$ $\begin{array}{r} 6 \\ +\ 8 \\ \hline \end{array}$ $\begin{array}{r} 13 \\ -\ 8 \\ \hline \end{array}$ $\begin{array}{r} 18 \\ -\ 9 \\ \hline \end{array}$ $\begin{array}{r} 14 \\ -\ 9 \\ \hline \end{array}$

Cross out the extra information or write hidden or missing information. Then solve the problem.

Show your work.

2. Latisha has some apples. She buys 5 more. How many apples does she have now?

_____

☐ _____

label

Add or subtract. Watch the sign!

3. $\begin{array}{r} 73 \\ -\ 38 \\ \hline \end{array}$ $\begin{array}{r} 56 \\ +\ 27 \\ \hline \end{array}$ $\begin{array}{r} 100 \\ -\ 47 \\ \hline \end{array}$

4. **Stretch Your Thinking** Rashid has one dollar (100 cents). He wants to buy a ball for 50 cents. He also wants to buy two other toys and still have money left over. Explain what Rashid needs to do when choosing the two toys.

_____

_____

_____

© Houghton Mifflin Harcourt Publishing Company

4-16

Homework

Name _____

Add up to solve each word problem. **Show your work.**

1. Rudy has 45 ants in his ant farm. He adds some more ants to the ant farm. Now there are 69 ants. How many ants does Rudy add to the ant farm?

   ☐ _____
   label

2. Tina has 92 flowers in her garden this morning. After she takes some flowers to school, there are 33 flowers in her garden. How many flowers does Tina take to school?

   ☐ _____
   label

3. Lia collects 86 buttons. Then she gives some to Matt. Now Lia has 61 buttons. How many buttons does Lia give to Matt?

   ☐ _____
   label

4. There were 73 cars in the garage this morning. Now there are 24 cars in the garage. How many cars left the garage?

   ☐ _____
   label

© Houghton Mifflin Harcourt Publishing Company

4-16 Name

Remembering

Add. Use doubles.

1. 5 + 6 = ☐ 9 + 7 = ☐ 10 + 8 = ☐

2. 7 + 8 = ☐ 8 + 8 = ☐ 7 + 6 = ☐

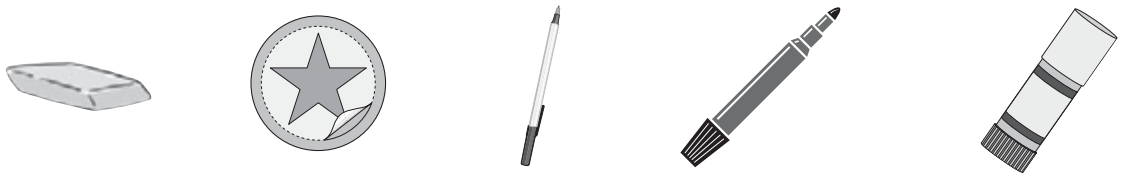

Mia and Tom buy things at the school store. They will each pay for the items with one dollar (100 cents). How much change will they each get back?

Eraser	Sticker	Pen	Marker	Glue stick
37¢	16¢	34¢	51¢	48¢

3. Mia buys the marker and the sticker.

_____ ¢

+ _____ ¢

Total: _____ ¢

100¢ − _____ = _____

Her change will be _____ ¢.

4. Tom buys the eraser and the glue stick.

_____ ¢

+ _____ ¢

Total: _____ ¢

100¢ − _____ = _____

His change will be _____ ¢.

5. **Stretch Your Thinking** Use the pictures and prices above. Suppose Mia has another 100 cents and buys one item. If she has 66¢ left, how can you tell which item she bought? Explain.

_____

_____

© Houghton Mifflin Harcourt Publishing Company

4-17 Homework

Name _____

Solve each word problem. **Show your work.**

1. Alma and Larry have stickers to put on their poster. Alma has 28 stickers. They have 84 stickers in all. How many stickers does Larry have?

☐ _____
label

2. There are 61 magazines in the library. Then more magazines are delivered. Now there are 100 magazines. How many new magazines are delivered to the library?

☐ _____
label

3. Mori puts 95 pretzels in a bowl. Her friends eat some. Now there are 72 pretzels in the bowl. How many pretzels do her friends eat?

☐ _____
label

4. Eric's basketball team scores 36 points in the first game. They score some points in the second game. In the two games, they score 52 points in all. How many points do they score in the second game?

☐ _____
label

4-17 Name _____

Remembering

Use your centimeter ruler. Measure the horizontal line segment below by marking and counting 1-cm lengths.

1. _____ ☐ cm

Add ones or tens.

2. 5 + 6 = ☐ 8 + 7 = ☐ 9 + 4 = ☐

50 + 60 = ☐ 80 + 70 = ☐ 90 + 40 = ☐

Add up to solve the word problem. **Show your work.**

3. Austin has 65 United States stamps. He gets more stamps from other countries. Now he has 84 stamps. How many stamps are from other countries?

☐ _____
label

4. **Stretch Your Thinking** Look at Problem 3. Did you add to solve the problem? Explain.

_____

_____

_____

© Houghton Mifflin Harcourt Publishing Company

4-18

Homework

Name _____

Write an equation. Solve the word problem.

1. Abigail's mother gives her some carrots to sell at the state fair. Abigail picks 16 more carrots from the garden. Now Abigail has 73 carrots to sell. How many carrots did her mother give her?

☐ _____
label

2. Stanley the grocer has lots of onions. He sells 44 onions in the morning. Now he has 48 onions left to sell. How many onions did Stanley have to begin with?

☐ _____
label

3. At the end of the first half of the basketball game, Carmen's team has 23 points. At the end of the second half, they have 52 points. How many points did Carmen's team score in the second half of the game?

☐ _____
label

4. Mr. Art has 88 sheets of paper in his cabinet. He gives some paper to his students. Then he has 61 sheets of paper left. How many sheets of paper did Mr. Art give to his students?

☐ _____
label

4-18 Name _____

Remembering

Find the unknown addend (unknown partner).

1. 5 + ☐ = 13 16 − 7 = ☐ 6 + ☐ = 14

2. 9 + ☐ = 16 15 − 8 = ☐ 13 − 7 = ☐

3. **Draw a Picture and Explain** Draw two different Math Mountains with a total of 13. Explain why you can make two different Math Mountains.

_____

_____

_____

_____

Solve the word problem. **Show your work.**

4. Erin has 56 crayons. She gets some new ones. Now she has 82 crayons. How many new crayons did she get?

☐ _____
label

5. **Stretch Your Thinking** Write and solve a word problem that has an unknown start number. Use 2-digit numbers.

_____

_____

_____

_____

© Houghton Mifflin Harcourt Publishing Company

4-19 Name

Homework

Draw comparison bars and write an equation to solve each problem.

1. Tran has 29 seashells. Vimi has 63 seashells. How many fewer seashells does Tran have than Vimi?

_____ _____
label

2. Justine and Morgan are buying feathers at the craft store. Morgan buys 17 more feathers than Justine. Morgan buys 76 feathers. How many feathers does Justine buy?

_____ _____
label

3. Ali has 54 guppies in her fish tank. Peter has 28 more guppies than Ali. How many guppies does Peter have in his fish tank?

_____ _____
label

4. Stanley the grocer buys 91 bags of flour for his store. Ted buys 46 fewer bags of flour than Stanley. How many bags of flour does Ted buy?

_____ _____
label

4-19 Name _____

Remembering

Draw lines to make pairs. Write odd or even.

1. 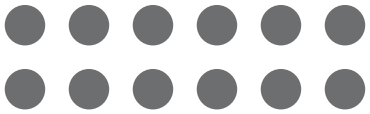

_____

2. 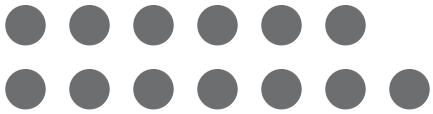

_____

Be the helper. Is the answer OK? Write *yes* or *no*.
If *no*, fix the mistake and write the correct answer.

3. $\begin{array}{r} 59 \\ +\ 23 \\ \hline 82 \end{array}$ OK? ☐

4. $\begin{array}{r} 16 \\ +\ 58 \\ \hline 64 \end{array}$ OK? ☐

5. $\begin{array}{r} 37 \\ +\ 49 \\ \hline 716 \end{array}$ OK? ☐

Write an equation. Solve the word problem.

6. Mrs. Patel has some plates. She uses 37 of them at the picnic. She has 58 plates left. How many plates were in the stack to start with?

☐ _____
label

7. **Stretch Your Thinking** Write and solve a word problem that matches the drawing.

_____ 63

_____ ? 29

_____

_____

_____

© Houghton Mifflin Harcourt Publishing Company

4-20

Homework

Name _____

Make a drawing. Write an equation. Solve.

1. Mariko has 63 photos in her photo book. That is 23 fewer photos than Sharon has. How many photos does Sharon have?

☐ _____
label

2. Fred has some crayons. He gives Drew 26 crayons. Now Fred has 42 crayons. How many crayons did Fred start with?

☐ _____
label

3. Marisa brings out 60 bowls for the party. Thirty-five of the bowls are large. The rest are small. How many small bowls does Marisa bring out?

☐ _____
label

4. Sean sells 35 tickets for the school play. If he sells 24 more tickets, he will sell all the tickets he had at the start. How many tickets did Sean start with?

☐ _____
label

© Houghton Mifflin Harcourt Publishing Company

Name _____

Remembering

Add.

1. 15 + 29 + 34 = _____

2. 23 + 38 + 27 + 59 = _____

Solve the word problem. **Show your work.**

3. Carter has 5 jersey shirts, 4 solid shirts, and some plaid shirts. He has 15 shirts altogether. How many plaid shirts does he have?

☐ _____
label

Draw comparison bars and write an equation to solve the problem.

4. Max has 72 pennies. Jada has 34 fewer pennies than Max. How many pennies does Jada have?

☐ _____
label

5.

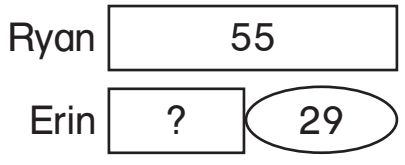

Stretch Your Thinking Write and solve a word problem that matches the drawing.

_____

_____

_____

© Houghton Mifflin Harcourt Publishing Company

4-21 Name

Homework

Think about the first-step question.
Then solve the problem.

1. Luisa has 35 building blocks. Jack gives her 18 more blocks. Luisa uses 26 blocks to build a castle. How many blocks are not used in the castle?

☐ _____
label

2. There are 45 red apples and 24 green apples for sale at a farm stand. The farmer sells some apples. Now she has 36 apples left. How many apples does the farmer sell?

☐ _____
label

3. Maria has 16 more beads than Gus. Gus has 24 beads. Denise has 12 more beads than Maria. How many beads does Denise have?

☐ _____
label

© Houghton Mifflin Harcourt Publishing Company

4-21 Name _____

Remembering

Find the total or partner.

1.

7	6	9	16	12	17
+ 8	+ 8	+ 6	− 8	− 7	− 9

2. Look for shapes in your classroom and school.
List or draw objects that show triangles.

Make a drawing. Write an equation. Solve.

3. Eric has 53 baseball cards.
17 cards are new. The rest are old.
How many baseball cards are old?

☐ _____
label

4. **Stretch Your Thinking** Write a 2-step word problem that uses subtraction then addition. Solve.

_____

_____

_____

© Houghton Mifflin Harcourt Publishing Company

4-22 Name

Homework

Think about the first-step question.
Then solve the problem.

1. There are 45 children at the park in the morning. 25 are boys and the rest are girls. Some more girls come to the park in the afternoon. Now there are 30 girls at the park. How many girls come to the park in the afternoon?

☐ _____
label

2. Jonah has 36 sheets of green paper and 26 sheets of blue paper. He gives some sheets of green paper to Tova. Now he has 42 sheets of paper. How many sheets of green paper does he give Tova?

☐ _____
label

3. There are 16 mystery books, 22 history books, and 21 science books in a large bookcase. A smaller bookcase has 30 fewer books. How many books are in the smaller bookcase?

☐ _____
label

Name _____

Remembering

Estimate and then measure each side.
Then find the distance around the rectangle.

1.

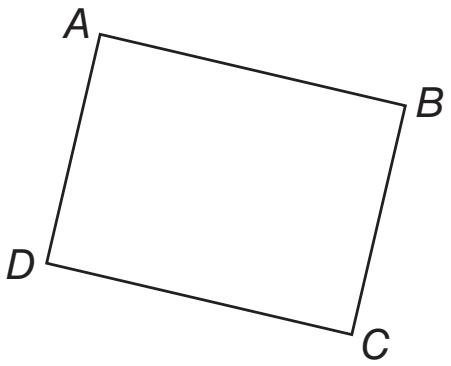

a. Complete the table. Use a centimeter ruler to measure.

Side	Estimate	Measure
AB		
BC		
CD		
DA		

b. Find the distance around the rectangle.

_____ cm + _____ cm + _____ cm + _____ cm = _____ cm

Think about the first-step question. Then solve the problem.

2. Kate has 37 old crayons and 45 new crayons. She gives some crayons to Sam. Now she has 56 crayons. How many crayons did she give to Sam?

☐ _____
label

---

3. Stretch Your Thinking Use the information in the table to write a 2-step word problem. Then solve.

Points Scored	
Will	47
Ava	29
Cody	35

_____

_____

© Houghton Mifflin Harcourt Publishing Company

4-23 Name

Homework

The children on the math team each measured the length of one of their feet. They made a table to show their data.

Length of Foot

Name	Length
Marta	19 cm
Pete	18 cm
Alberto	20 cm
Miko	13 cm
Sasha	16 cm

Use the table to solve each word problem. **Show your work.**

1. How much longer is Alberto's foot than Pete's?

   ☐ _____
   label

2. Which child has a foot that is 3 cm longer than Sasha's?

   _____

3. Miko's foot is 2 cm shorter than Jon's. What is the length of Jon's foot?

   ☐ _____
   label

4. Use the information in the table to write your own problem. Solve the problem.

   _____

   _____

   _____

© Houghton Mifflin Harcourt Publishing Company

Name _____

Remembering

Complete the addition doubles equation.

1. ☐ + ☐ = 14	2. ☐ + ☐ = 8
3. ☐ + ☐ = 6	4. ☐ + ☐ = 18

Add.

5.
```
  46        34        69
+ 28      + 57      + 52
```

Think about the first-step question. Then solve the problem.

6. The coach gets a delivery of 24 large uniforms, 18 medium uniforms, and 25 small uniforms. He returns 19 of the uniforms. How many uniforms does the coach have now?

☐ _____
label

7. **Stretch Your Thinking** Use a centimeter ruler to measure four objects. Record each length. Then write a question and solve.

Object	Length

_____

_____

_____

_____

© Houghton Mifflin Harcourt Publishing Company

5-1

Homework

Name _____

Write the time in two different ways.

1. 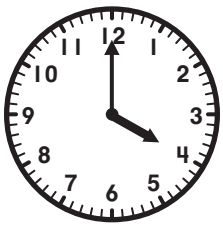

_____ o'clock

4:00

2. 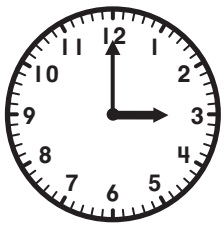

_____ o'clock

:

3. 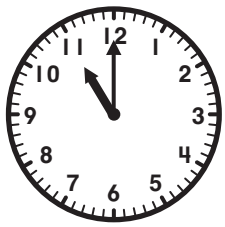

_____ o'clock

:

Draw the hands on each analog clock and write the time on each digital clock below.

4. 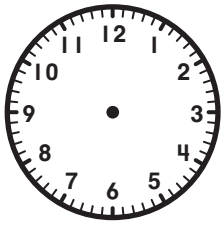

1 o'clock

:

5. 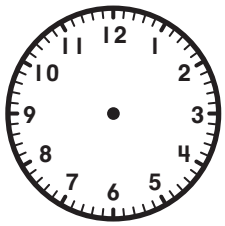

6 o'clock

:

6. 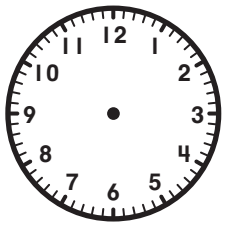

12 o'clock

:

For each activity, ring the appropriate time.

7. eat an afternoon snack

3:00 A.M. 2:00 P.M. 6:00 P.M.

8. go to a movie after dinner

8:00 A.M. 12:00 NOON 7:00 P.M.

© Houghton Mifflin Harcourt Publishing Company

5-1 Name

Remembering

Add.

1.

4	6	3	5	8	9
+ 7	+ 9	+ 7	+ 2	+ 8	+ 1

What number is shown?

H = Hundreds, T = Tens, O = Ones

2.

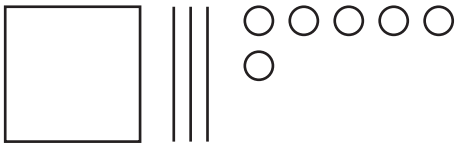

____ H ____ T ____ O

____ = ____ + ____ + ____

3.

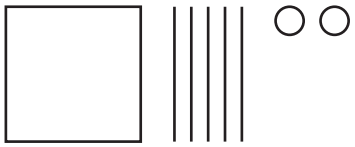

____ H ____ T ____ O

____ = ____ + ____ + ____

Label the shapes using the words in the box.

cube	quadrilateral	pentagon	hexagon

4.

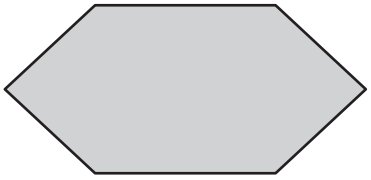

_____

5.

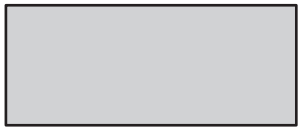

_____

6. **Stretch Your Thinking** Name the same activity you might do at 9:00 A.M. and at 9:00 P.M.

_____

© Houghton Mifflin Harcourt Publishing Company

5-2

Homework

Name _____

Write the time on the digital clocks.

1. 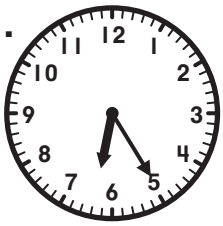

2. 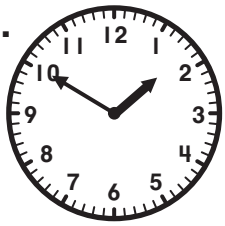

3. 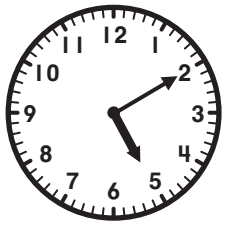

4. 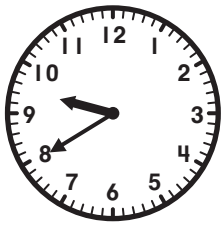

Draw hands on each clock to show the time.

5. 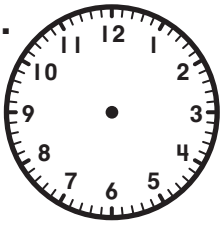

8:15

6. 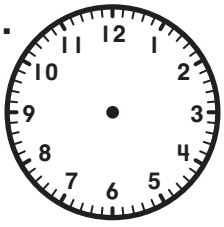

11:20

7. 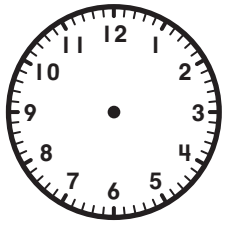

12:30

8. 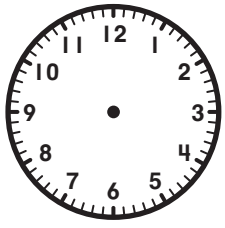

1:45

For each activity, ring the appropriate time.

9. trip to the zoo

11:10 A.M.

11:10 P.M.

10. building sand castles

10:00 A.M.

10:00 P.M.

11. bedtime story

8:15 A.M.

8:15 P.M.

12. shadow puppets

9:30 A.M.

9:30 P.M.

© Houghton Mifflin Harcourt Publishing Company

5-2 Name

Remembering

Complete the addition doubles equation.

1. ☐ + ☐ = 8

2. ☐ + ☐ = 18

3. ☐ + ☐ = 12

4. ☐ + ☐ = 16

Add. Use any method.

5. 53 + 89 = ___

6. 72 + 48 = ___

7. 95 + 66 = ___

Write the time in two different ways.

8. 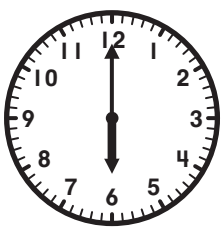

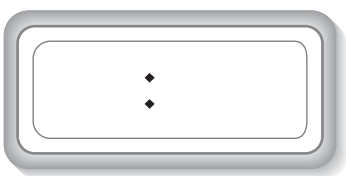

_____ o'clock

9. 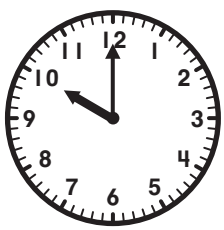

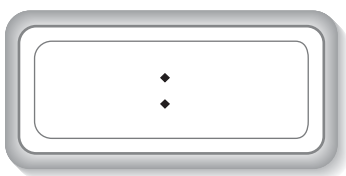

_____ o'clock

10. 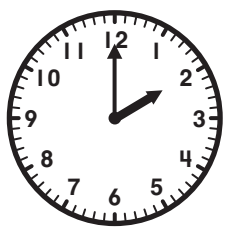

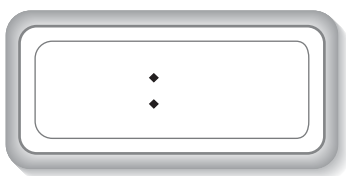

_____ o'clock

11. **Stretch Your Thinking** Name three different times when both hands are between the 12 and the 3 on the clock.

_____

© Houghton Mifflin Harcourt Publishing Company

5-3 Name

Homework

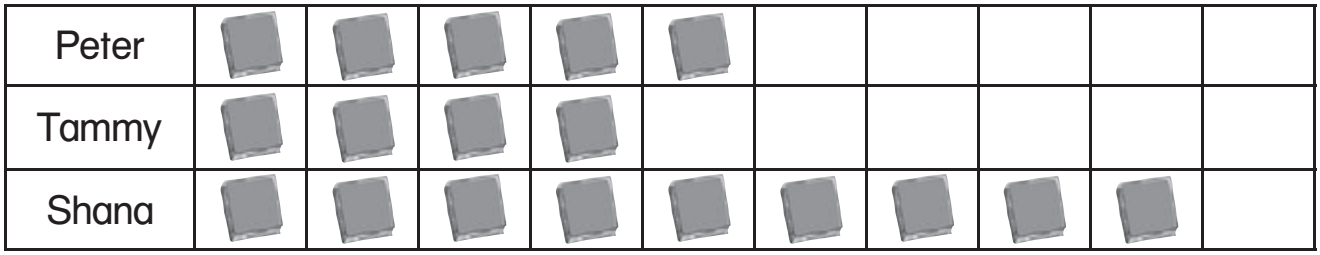

Use the picture graph to answer the questions.

Book Sales

1. Who sold the most books? _____

2. Who sold the fewest books? _____

3. How many more books did Shana sell than Tammy?

   [ ] _____
   label

4. How many fewer books did Peter sell than Shana?

   [ ] _____
   label

5. How many more books did Peter sell than Tammy?

   [ ] _____
   label

6. How many books did the children sell altogether?

   [ ] _____
   label

7. **Write Your Own** Write and solve your own question about the graph.

   _____

   _____

© Houghton Mifflin Harcourt Publishing Company

5-3 Name

Remembering

Add ones or tens.

1. $5 + 9 = \square$ $4 + 7 = \square$ $6 + 7 = \square$

$50 + 90 = \square$ $40 + 70 = \square$ $60 + 70 = \square$

Solve the word problem. Rewrite the 100 or make a drawing. Add to check your work.

2. Savanna had 100 pennies in a jar. She spent some of them. She has 27 in the jar now. How many pennies did she spend?

$\square$ _____

label

Draw hands on each clock to show the time.

3. 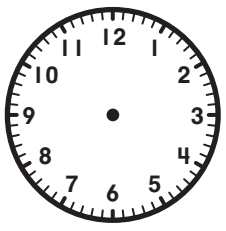

4. 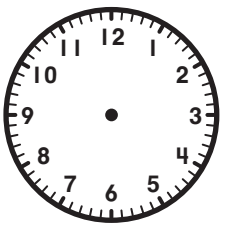

5. 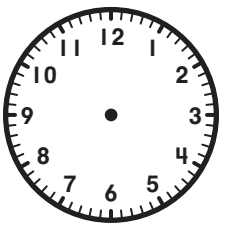

6. 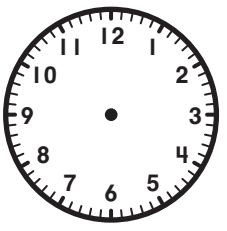

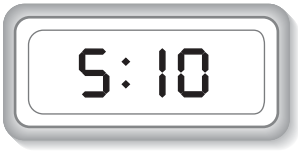

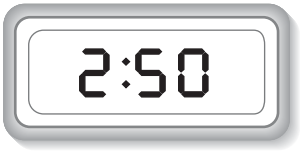

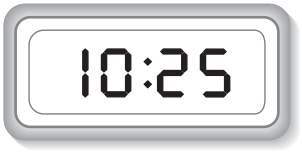

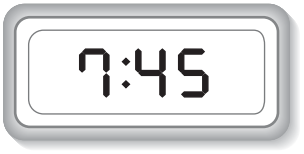

7. **Stretch Your Thinking** Without counting, how can you tell which item has the most on a picture graph?

_____

_____

© Houghton Mifflin Harcourt Publishing Company

5-4 Name

Homework

Read the picture graph.
Write the number. Ring *more* or *fewer*.

Number of Goldfish

Mina	
Emily	
Raj	

1. Mina has ☐ *more* *fewer* goldfish than Emily.

2. Raj needs ☐ *more* *fewer* fish to have as many as Emily has.

Solve.

Number of Bells

Dan	
Tani	
Loren	

3. How many bells do the children have altogether?

☐ _____
label

4. Dan has 6 red bells. The rest are yellow. How many of Dan's bells are yellow?

☐ _____
label

© Houghton Mifflin Harcourt Publishing Company

5-4 Name _____

Remembering

Add in any order. Write the total.

1. 1 + 5 + 9 = ☐

2. 6 + 6 + 5 = ☐

3. 2 + 4 + 3 + 3 = ☐

4. 3 + 8 + 5 + 7 = ☐

Use the picture graph to answer the questions.

Pens

Sophia										
Jeremy										
David										

5. Who has the most pens? _____

6. Who has the fewest pens? _____

7. How many more pens does Sophia have than David?

☐ _____
label

---

8. **Stretch Your Thinking** Without counting all of the pens, explain how you can find how many fewer pens Jeremy has than David.

_____

_____

_____

© Houghton Mifflin Harcourt Publishing Company

5-5 Name

Homework

1. The park has 9 oak trees, 2 maple trees, and 6 elm trees in it. Complete the data table.

Trees in the Park

Oak	
Maple	
Elm	

2.

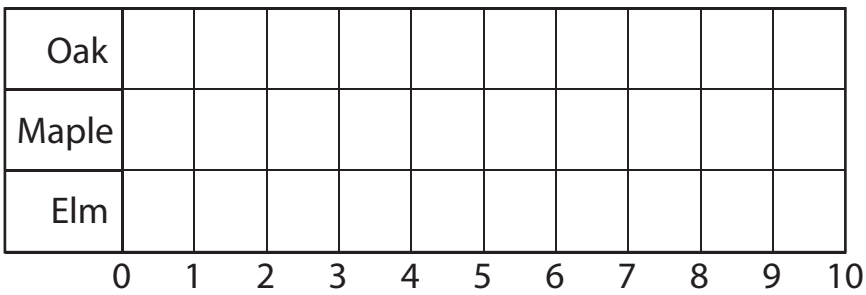

Use the data table to complete the bar graph.

Trees in the Park

Use your bar graph. Write the number and ring *more* or *fewer*.

3. There are ☐ *more* *fewer* oak trees than maple trees in the park.

4. There are ☐ *more* *fewer* maple trees than elm trees in the park.

5. We need to plant ☐ *more* *fewer* elm trees to have as many elm trees as oak trees.

© Houghton Mifflin Harcourt Publishing Company

5-5 Name _____

Remembering

Add.

1. 20 + 40 = ____ 10 + 90 = ____ 50 + 30 = ____

2 + 4 = ____ 1 + 9 = ____ 5 + 3 = ____

Read the picture graph.
Write the number. Ring *more* or *fewer.*

Number of Crayons

Ellen	
Brad	
Yoko	

2. Brad has ☐ *more fewer* crayons than Yoko.

3. Ellen needs ☐ *more fewer* crayons to have as many crayons as Brad.

4. Five of Yoko's crayons are new. The rest of her crayons are old. How many are old?

☐ _____
label

5. Stretch Your Thinking Explain how a bar graph and a picture graph are alike.

_____

_____

_____

_____

© Houghton Mifflin Harcourt Publishing Company

5-6

Homework

Name _____

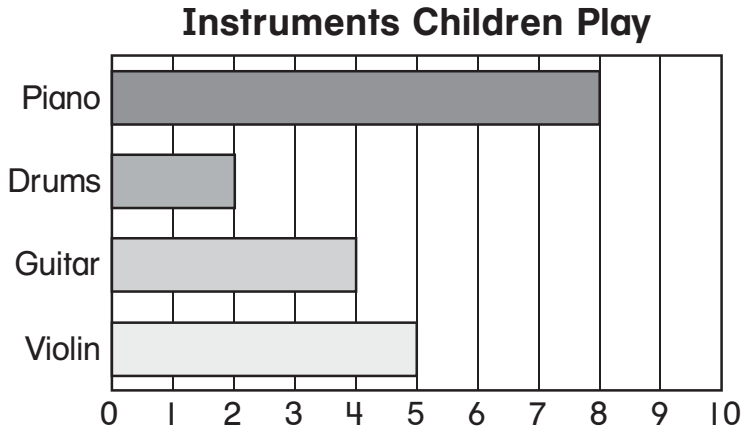

Nineteen children each play a musical instrument.

Use the bar graph to complete the sentences.

1. Two fewer children play the _____ than the guitar.

2. Nine children play the _____ or the _____.

3. ☐ more children have to play the guitar to have the same number as the children who play the piano.

4. ☐ fewer children play the violin than play the piano.

5. ☐ children play the piano or the drums.

6. ☐ children play the piano, the guitar, or the violin.

© Houghton Mifflin Harcourt Publishing Company

5-6 Name

Remembering

Solve. Make a proof drawing. **Show your work.**

1. Megan bakes 57 biscuits. Each bag holds 10 biscuits. How many bags will be full? How many biscuits will be left over?

☐ bags ☐ biscuits left over

Estimate and then measure each side.
Then find the distance around the triangle.

2.

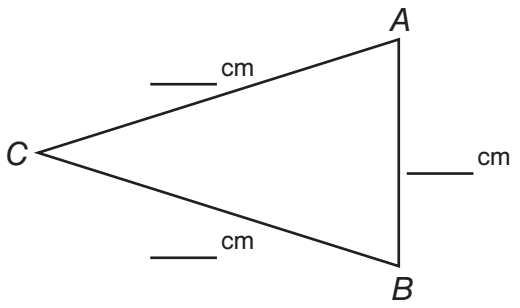

a. Complete the table.

Side	Estimate	Measure
AB		
BC		
CA		

b. Find the distance around the triangle.

_____ cm + _____ cm + _____ cm = _____ cm

3. Nathan has 6 cars, 4 trucks, and 8 buses in his toy garage. Complete the table to show this.

Nathan's Garage

Cars	
Trucks	
Buses	

4. **Stretch Your Thinking** Look at the completed table in Exercise 3. Explain how the bars would look if the information were in a bar graph.

_____

_____

_____

© Houghton Mifflin Harcourt Publishing Company

5-7 Name

Homework

Use the bar graph to answer the questions below.
Fill in the circle next to the correct answer.

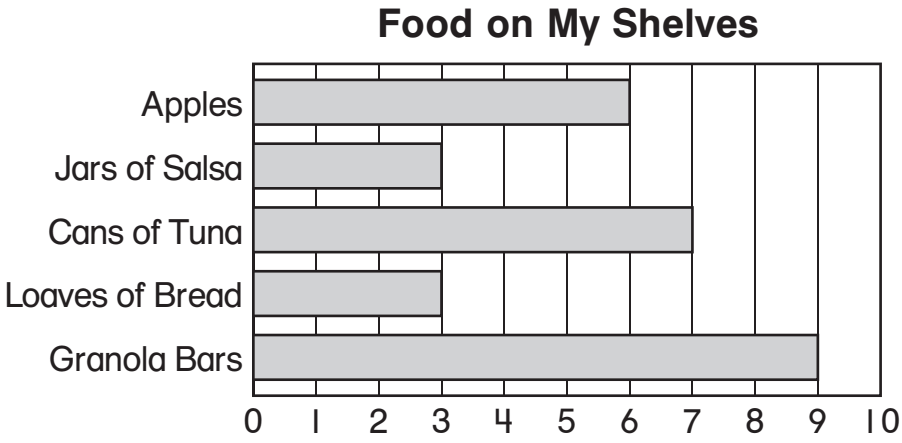

1. How many more cans of tuna are there than jars of salsa?

- ◯ 4
- ◯ 5
- ◯ 6
- ◯ 7

2. Altogether, how many apples and granola bars do I have?

- ◯ 11
- ◯ 13
- ◯ 15
- ◯ 16

3. I eat some apples. Now there are only 4 apples left. How many apples did I eat?

- ◯ 0
- ◯ 1
- ◯ 2
- ◯ 4

4. Write Your Own Write 1 question about the graph. Answer your question.

_____

_____

© Houghton Mifflin Harcourt Publishing Company

5-7 Name

Remembering

Write <, >, or =.

1. 164 ◯ 146	2. 79 ◯ 79
3. 88 ◯ 123	4. 125 ◯ 124

Use the bar graph to complete the sentences.

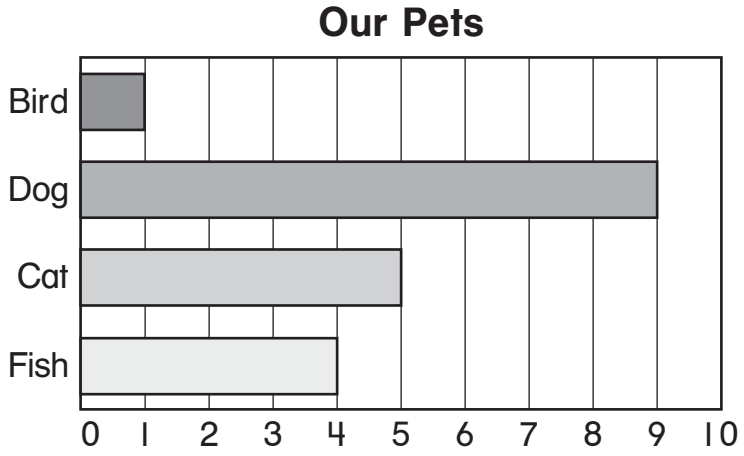

5. Three fewer children have _____ than fish.

6. Thirteen children have _____ or _____.

7. _____ more children need to have cats to have the same number as the children who have dogs.

8. **Stretch Your Thinking** Look at the bar graph. Name three ways that the information could change so that there would be the same number of birds and cats.

_____

_____

© Houghton Mifflin Harcourt Publishing Company

5-8

Homework

Name _____

1. Prince won 8 medals at the dog show. Lady won 5 medals. Muffy won 3 medals. Make a table to show this.

_____

Dog	Medals

2. Use the information in the table to make a picture graph. Use a circle for each 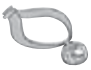 .

_____

3. Use the information in the table to make a bar graph.

_____

© Houghton Mifflin Harcourt Publishing Company

5-8 Name

Remembering

Subtract using any method.

1. $\begin{array}{r} 73 \\ -\ 42 \\ \hline \end{array}$

2. $\begin{array}{r} 60 \\ -\ 18 \\ \hline \end{array}$

Use the bar graph to answer the questions below.
Fill in the circle next to the correct answer.

Eric's Markers

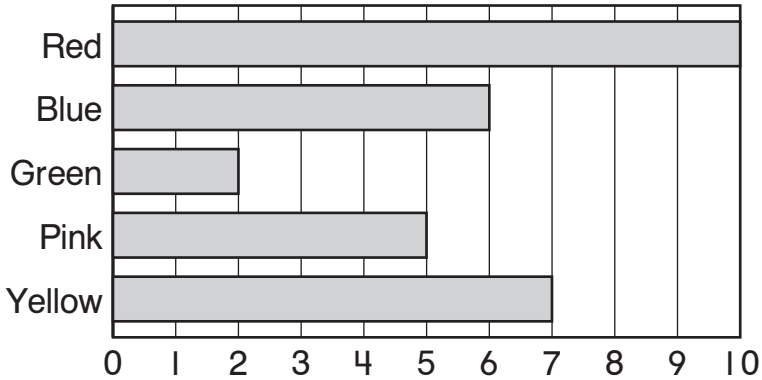

3. How many fewer green markers than pink markers does Eric have?

- ◯ 5
- ◯ 4
- ◯ 3
- ◯ 2

4. Eric loses some red markers. Now there are only 6 red markers left. How many red markers did he lose?

- ◯ 16
- ◯ 9
- ◯ 5
- ◯ 4

5. **Stretch Your Thinking** Make a table that shows the following information about trees in a park. There are twice as many oak trees as elm trees. There are 3 fewer maple trees than oak trees.

© Houghton Mifflin Harcourt Publishing Company

5-9 Homework

Name _____

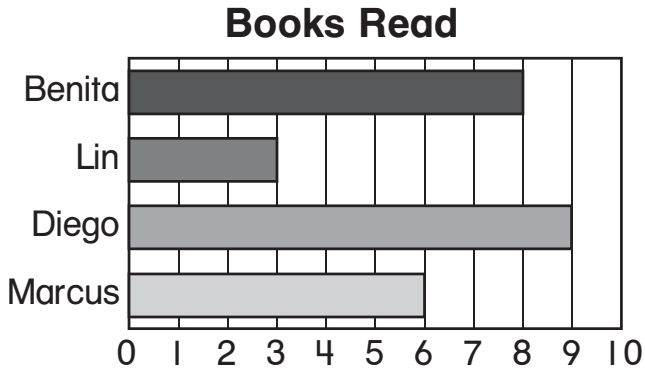

Use the bar graph to solve the problems.

1. Benita read 4 history books. The rest were science books. How many science books did she read?

   ☐ _____
   label

2. Marcus read 3 fewer books than Gina. How many books did Gina read?

   ☐ _____
   label

3. Diego read 4 more books than Eva. How many books did Eva read?

   ☐ _____
   label

4. How many more books did Marcus and Diego read than Benita and Lin?

   ☐ _____
   label

5. Ali read 4 more books than Lin and Marcus. How many books did Ali read?

   ☐ _____
   label

© Houghton Mifflin Harcourt Publishing Company

5-9 Name

Remembering

Subtract.

1.

18	14	10	15	16	11
− 9	− 8	− 3	− 9	− 7	− 5

2. Zoe makes a bracelet with 4 square beads, 1 oval bead, and 9 heart beads. Make a table to show this.

_____

3. Use the information in the table to make a picture graph. Use a circle for each bead.

_____

4. Stretch Your Thinking Tell something the graph shows.

_____

_____

© Houghton Mifflin Harcourt Publishing Company

5-10

Homework

Name _____

Ms. Morgan asked the children in her class which of these pets they liked best.

Which Is Your Favorite Pet?

Dog	○ ○ ○ ○ ○ ○ ○ ○ ○
Cat	○ ○ ○ ○ ○ ○
Bird	○ ○ ○ ○
Fish	○ ○ ○ ○ ○

1.

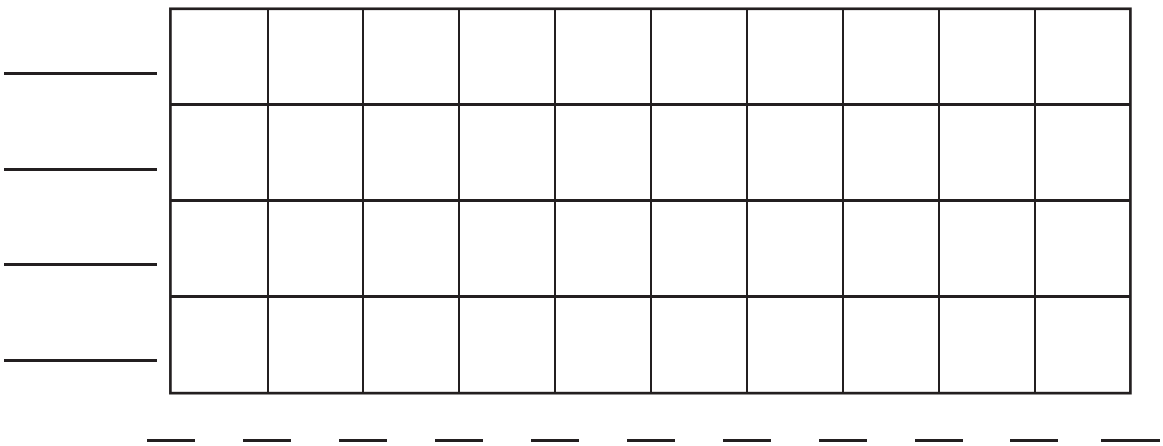

Use the information in the table to make a bar graph.

Title:_____

2. Think about your favorite pet. How would the graph change if you added your own answer to the question?

_____

_____

© Houghton Mifflin Harcourt Publishing Company

5-10 Name

Remembering

Write how to count the money.

1. 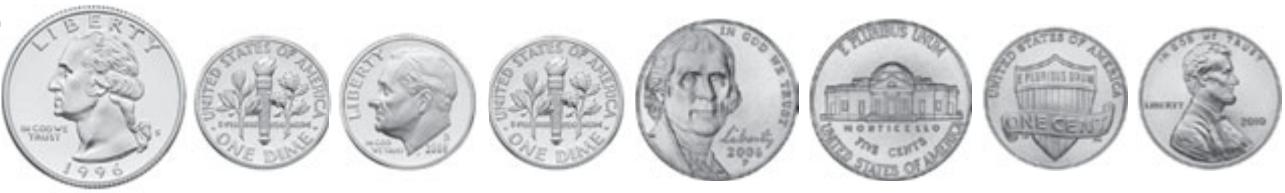

25¢ 35¢ _____ _____ _____ _____ _____ _____

Use the bar graph to solve the problems.

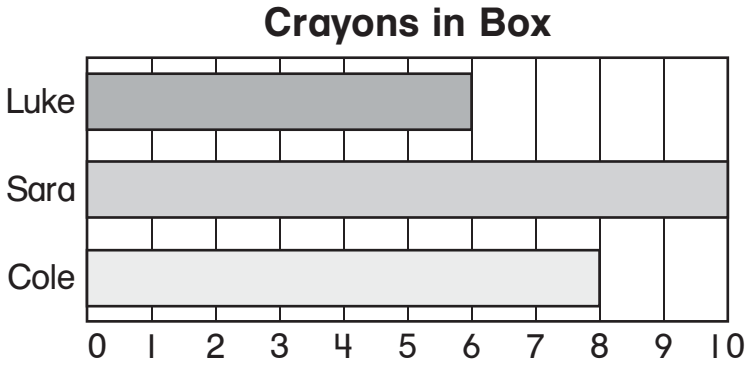

2. Five of Sara's crayons are new. The rest are old. How many crayons are old?

☐ _____

3. Alexa has 3 more crayons than Luke. How many crayons does Alexa have?

☐ _____

4. **Stretch Your Thinking** Look at the bar graph. Explain what could change so that everyone has the same number of crayons.

_____

_____

© Houghton Mifflin Harcourt Publishing Company

6-1 Name

Homework

Count the hundreds, tens, and ones.
Write the totals.

1. 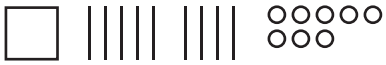

_____ Hundreds _____ Tens _____ Ones

Total _____

2. 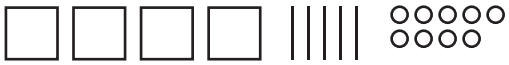

_____ Hundreds _____ Tens _____ Ones

Total _____

Draw to show the numbers. Use boxes, sticks, and circles.

3. 2 Hundreds 4 Tens 3 Ones

4. 4 Hundreds 6 Tens 8 Ones

5. 3 Hundreds 8 Tens 2 Ones

6. 1 Hundreds 7 Tens 7 Ones

© Houghton Mifflin Harcourt Publishing Company

6-1 Name

Remembering

Add.

1. $\begin{array}{r} 43 \\ +\ 28 \\ \hline \end{array}$

2. $\begin{array}{r} 65 \\ +\ 17 \\ \hline \end{array}$

3. $\begin{array}{r} 35 \\ +\ 28 \\ \hline \end{array}$

4. $\begin{array}{r} 52 \\ +\ 38 \\ \hline \end{array}$

5. $\begin{array}{r} 47 \\ +\ 29 \\ \hline \end{array}$

Write <, >, or =.

6. 153 ◯ 181	7. 113 ◯ 131
8. 56 ◯ 104	9. 59 ◯ 59
10. 84 ◯ 48	11. 151 ◯ 139

12.

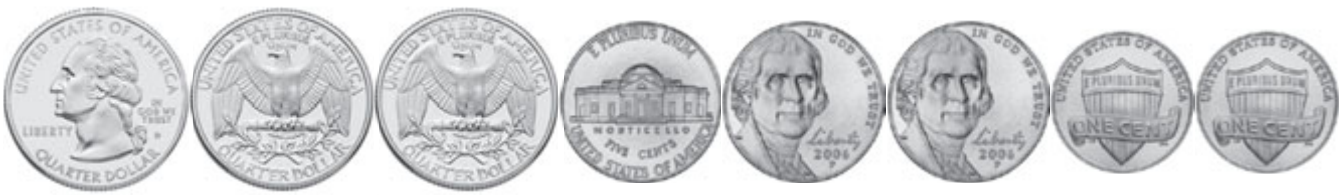

Write how to count the money.

25¢ ____ ____ ____ ____ ____ ____ ____

13.

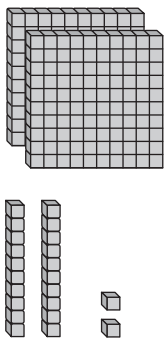

Stretch Your Thinking You have base ten blocks for 2 hundreds, 2 tens, and 2 ones. Write all of the different 3-digit numbers you could show.

_____

_____

© Houghton Mifflin Harcourt Publishing Company

6-2

Homework

Name _____

Write the hundreds, tens, and ones.

1. 675 = 600 + 70 + 5
   H T O
2. 519 = _____ + _____ + _____
3. 831 = _____ + _____ + _____
4. 487 = _____ + _____ + _____
5. 222 = _____ + _____ + _____
6. 765 = _____ + _____ + _____

Write the number.

7. 300 + 40 + 6 = 346
   H T O
8. 100 + 60 = _____
9. 700 + 4 = _____
10. 200 + 50 + 3 = _____
11. 400 + 70 + 1 = _____
12. 800 + 80 + 8 = _____

Write the number that makes the equation true.

13. _____ = 30 + 5 + 400
14. 2 + 80 + 600 = _____
15. _____ = 60 + 800
16. 900 + 7 + 40 = _____
17. _____ = 300 + 4 + 50
18. 1 + 500 = _____
19. 729 = 20 + 9 + _____
20. _____ + 6 + 200 = 296

© Houghton Mifflin Harcourt Publishing Company

6-2 Name

Remembering

Add in any order. Write the total.

1. 8 + 1 + 4 = ☐

2. 6 + 9 + 5 = ☐

3. 7 + 4 + 3 = ☐

4. 8 + 3 + 2 = ☐

Draw a Math Mountain to solve the word problem. **Show your work.**
Show how you add or subtract.

5. There are 23 girls and 49 boys standing in line. How many children are standing in line?

☐ _____
label

6.

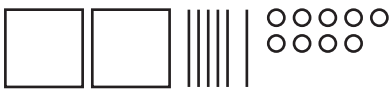

Count the hundreds, tens, and ones. Write the total.

_____ Hundreds _____ Tens _____ Ones Total _____

7. **Stretch Your Thinking** Write an addition equation. The equation must have a 1-, a 2-, and a 3-digit addend and use all of these digits.

6 6 2 2 8 8 0 0 0

_____

_____

© Houghton Mifflin Harcourt Publishing Company

6-3

Homework

Name _____

Write <, >, or =.

1. 285 ◯ 385	2. 452 ◯ 425
3. 961 ◯ 691	4. 199 ◯ 205
5. 754 ◯ 861	6. 738 ◯ 694
7. 367 ◯ 67	8. 274 ◯ 274
9. 158 ◯ 159	10. 106 ◯ 99
11. 222 ◯ 333	12. 73 ◯ 511
13. 604 ◯ 604	14. 138 ◯ 136
15. 288 ◯ 386	16. 207 ◯ 197
17. 648 ◯ 734	18. 549 ◯ 559
19. 762 ◯ 643	20. 709 ◯ 810
21. 691 ◯ 961	22. 802 ◯ 802

© Houghton Mifflin Harcourt Publishing Company

6-3 Name

Remembering

Be the helper. Is the answer OK? Write *yes* or *no*.
If *no*, fix the mistakes and write the correct answer.

1. $\begin{array}{r} 28 \\ +\ 34 \\ \hline 62 \end{array}$ OK? ☐

2. $\begin{array}{r} 58 \\ +\ 17 \\ \hline 515 \end{array}$ OK? ☐

3. $\begin{array}{r} 45 \\ +\ 26 \\ \hline 61 \end{array}$ OK? ☐

Add up to solve the word problem. **Show your work.**

4. Allison has 67 beads. She uses some beads to make a necklace. Now she has 39 beads. How many beads did Allison use for her necklace?

☐ _____
label

Write the number.

5. 400 + 10 + 5 = _____

6. 800 + 7 = _____

7. **Stretch Your Thinking** Use the digits to write pairs of 3-digit numbers. Write <, >, or = to compare the pairs of numbers you write.

6 1 3 7 2 0

_____ ◯ _____ _____ ◯ _____

_____ ◯ _____ _____ ◯ _____

© Houghton Mifflin Harcourt Publishing Company

6-4

Homework

Name _____

Count by ones. Write the numbers.

1. 396 397 398 399 400 401 402 403 404
2. 695 696 _____ _____ _____ _____ _____ _____ 703
3. 498 499 _____ _____ _____ _____ _____ _____ 506
4. 894 _____ _____ _____ _____ _____ _____ _____ 902
5. 796 _____ _____ _____ _____ _____ _____ _____ 804

Count by tens. Write the numbers.

6. 830 840 850 860 870 880 890 900 910
7. 470 480 _____ _____ _____ _____ _____ _____ 550
8. 740 _____ _____ _____ _____ _____ _____ _____ 820
9. 380 _____ _____ _____ _____ _____ _____ _____ 460
10. 560 _____ _____ _____ _____ _____ _____ _____ 640

Write the number name.

11. 597 _____
12. 640 _____

© Houghton Mifflin Harcourt Publishing Company

6-4 Name

Remembering

Find the total or partner.

1. $\begin{array}{r} 4 \\ +8 \\ \hline \end{array}$ $\begin{array}{r} 9 \\ +6 \\ \hline \end{array}$ $\begin{array}{r} 7 \\ +5 \\ \hline \end{array}$ $\begin{array}{r} 13 \\ -7 \\ \hline \end{array}$ $\begin{array}{r} 16 \\ -9 \\ \hline \end{array}$ $\begin{array}{r} 18 \\ -9 \\ \hline \end{array}$

Solve the word problem. **Show your work.**

2. Cameron reads 57 pages on Monday and 85 pages on Tuesday. How many pages does he read in all?

☐ _____
label

Write <, >, or =.

3. 675 ◯ 657

4. 198 ◯ 201

5. 86 ◯ 124

6. 36 ◯ 36

7. Stretch Your Thinking Natalie practices the piano every day. On Monday she practiced for 10 minutes. If she practices every day for 10 minutes,on which day of the week will she have practiced for 90 minutes? Explain.

_____

_____

_____

© Houghton Mifflin Harcourt Publishing Company

6-5

Homework

Name _____

Solve each word problem.

1. Maria blows up some balloons for a party. She divides them into 4 groups of one hundred and 7 groups of ten. There are 6 balloons left over. How many balloons does Maria blow up for the party?

☐ _____
label

2. Roger has 5 erasers. He buys 6 packages of one hundred and 2 packages of ten. How many erasers does Roger have altogether?

☐ _____
label

3. Add.

400 + 200 = ____	440 + 7 = ____	16 + 700 = ____
40 + 50 = ____	84 + 10 = ____	70 + 7 = ____
8 + 460 = ____	200 + 9 = ____	53 + 500 = ____
30 + 10 = ____	60 + 40 = ____	60 + 4 = ____
380 + 10 = ____	900 + 80 = ____	800 + 200 = ____

© Houghton Mifflin Harcourt Publishing Company

6-5 Name _____

Remembering

Look for shapes around you.

1. List or draw objects that show rectangles.

Solve the word problem. Draw a proof drawing if you need to. **Show your work.**

2. There are 200 people with tickets for the Fall Festival. A worker collects tickets from 62 of the people. How many tickets are still left to collect?

[ ] _____
label

Count by tens. Write the numbers.

3. 650 660 _____ _____ _____ _____ _____ _____ 730

4. **Stretch Your Thinking** Brian has some boxes of paper clips. Some boxes hold 10 clips and some boxes hold 100. He has some paper clips left over. He has three more boxes with 100 paper clips than he has boxes with 10 paper clips. He has two fewer paper clips left over than he has numbers of boxes with 100 paper clips. What number of paper clips could he have?

_____

© Houghton Mifflin Harcourt Publishing Company

6-6

Homework

Name _____

Solve each word problem.

1. Martin sells 58 tickets to the roller coaster ride. He sells 267 tickets to the boat ride. How many tickets does Martin sell altogether?

☐ _____
label

2. Justine jumps 485 times on a pogo stick. Then she jumps 329 times when she tries again. How many times does she jump altogether?

☐ _____
label

Add.

3. 18 + 549 = ☐

4. 190 + 89 = ☐

5. 76 + 570 = ☐

6. 75 + 656 = ☐

7. 348 + 162 = ☐

8. 407 + 394 = ☐

© Houghton Mifflin Harcourt Publishing Company

6-6 Name

Remembering

Add. Use any method.

1. $\begin{array}{r} 53 \\ +\ 39 \\ \hline \end{array}$

2. $\begin{array}{r} 45 \\ +\ 86 \\ \hline \end{array}$

3. $\begin{array}{r} 75 \\ +\ 68 \\ \hline \end{array}$

Label the shapes using the words in the box.

cube	quadrilateral	pentagon	hexagon

4. 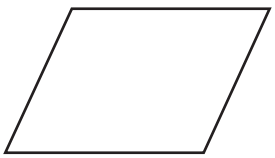

_____

5. 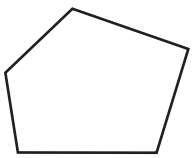

_____

Add.

6. 300 + 70 = _____ 20 + 40 = _____ 8 + 650 = _____

7. **Stretch Your Thinking** Add a 3-digit number and a 2-digit number. Use the digits 5, 6, 7, and 8 to write the addition exercise. You can use a digit more than once. Find the sum.

_____

© Houghton Mifflin Harcourt Publishing Company

6-7

Homework

Name _____

Add. Use any method.

1. 459
   + 267

   Make a new ten? _____

   Make a new hundred? _____

   Make a new thousand? _____

2. 187 + 374 = _____

   Make a new ten? _____

   Make a new hundred? _____

   Make a new thousand? _____

3. 678
   + 15

   Make a new ten? _____

   Make a new hundred? _____

   Make a new thousand? _____

4. 635 + 92 = _____

   Make a new ten? _____

   Make a new hundred? _____

   Make a new thousand? _____

5. 390
   + 610

   Make a new ten? _____

   Make a new hundred? _____

   Make a new thousand? _____

6. 64 + 936 = _____

   Make a new ten? _____

   Make a new hundred? _____

   Make a new thousand? _____

© Houghton Mifflin Harcourt Publishing Company

6-7 Name

Remembering

Measure each vertical line segment below by marking and counting 1-cm lengths.

1.

☐ cm

2.

☐ cm

3.

☐ cm

Solve the word problem.

4. A man sells 275 circus tickets on Monday morning and 369 circus tickets on Monday afternoon. How many tickets does he sell on Monday?

☐ _____
label

5. **Stretch Your Thinking** Write an addition exercise with a sum of 1,000. Use two 3-digit addends. Choose addends so that you will need to make a new ten, a new hundred, and a new thousand when you add.

_____

_____

© Houghton Mifflin Harcourt Publishing Company

6-8

Homework

Name _____

Solve each word problem. **Show your work.**

1. Angie has 648 stickers. 254 of the stickers are cat stickers. The rest are dog stickers. How many dog stickers does Angie have?

   [ ] _____
   label

2. Billy has 315 coins. 209 of the coins are silver in color. How many coins are not silver in color?

   [ ] _____
   label

3. Noah is going to plant 752 seeds. Some of the seeds are flower seeds. 547 of the seeds are vegetable seeds. How many flower seeds will Noah plant?

   [ ] _____
   label

4. Heather's dad is reading a book that is 564 pages long. So far he has read 286 pages. How many pages does he have left to read?

   [ ] _____
   label

© Houghton Mifflin Harcourt Publishing Company

6-8 Name

Remembering

Make a ten to find the total.

1. 7 + 6 = ☐ 2. 8 + 7 = ☐ 3. 8 + 9 = ☐

Write the time in two different ways.

4. 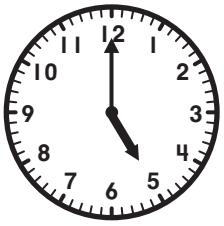

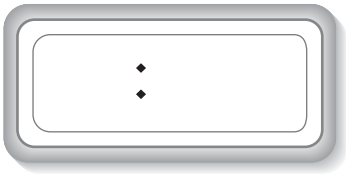

_____ o'clock

5. 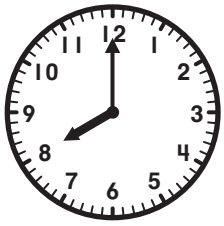

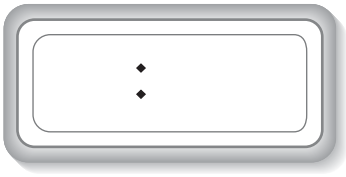

_____ o'clock

6. 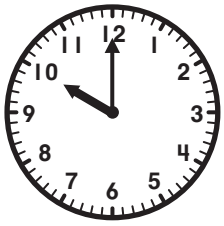

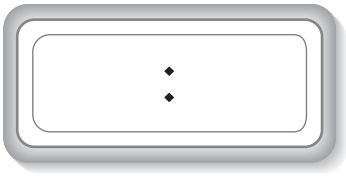

_____ o'clock

Add. Use any method.

7. 357
+ 585

Make a new ten? _____

Make a new hundred? _____

Make a new thousand? _____

8. 249 + 751 = _____

Make a new ten? _____

Make a new hundred? _____

Make a new thousand? _____

9. **Stretch Your Thinking** Explain how to solve for an unknown addend.

_____

_____

© Houghton Mifflin Harcourt Publishing Company

6-9

Homework

Name _____

Solve the word problems. Use your favorite method. Make a proof drawing.

1. Ricardo likes olives. He has 100 olives. He eats 43 of them. How many olives does he have left?

_____ label

2. Dawn has 1,000 pennies in her penny jar. She gives some to her sister. Now she has 432 left. How many pennies does Dawn give to her sister?

_____ label

3. Tory sells hockey sticks to teams in her city. She has 500 and sells 353. How many hockey sticks does she have left to sell?

_____ label

4. Randy collects magnets. Over two years he collects 400 magnets. He collects 125 magnets the first year. How many does he collect the second year?

_____ label

© Houghton Mifflin Harcourt Publishing Company

6-9 Name _____

Remembering

Add.

1. 5 + 6 = _____ 7 + 9 = _____ 100 + 35 = _____

50 + 60 = _____ 70 + 90 = _____ 10 + 35 = _____

1 + 35 = _____

Draw hands on each clock to show the time.

2. 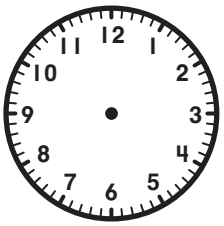

3. 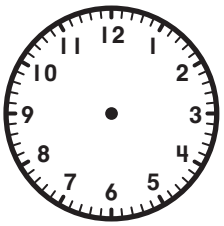

4. 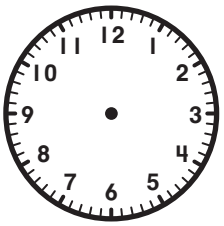

5. 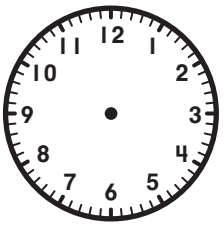

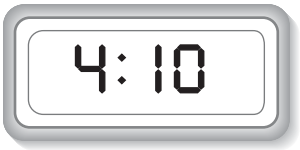

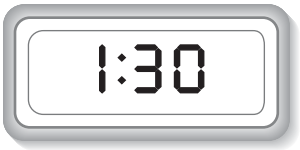

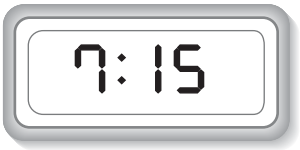

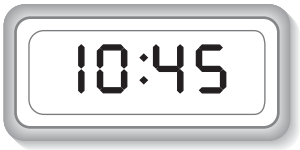

Solve the word problem.

6. The school has 537 children. 359 of the children had lunch. How many children still need to have lunch?

☐ _____
label

7. **Stretch Your Thinking** How is subtracting from a 3-digit number different from subtracting from a 2-digit number?

_____

_____

_____

© Houghton Mifflin Harcourt Publishing Company

6-10 Name

Homework

Decide if you need to ungroup. If you need to ungroup, draw a magnifying glass around the top number. Then find the answer.

1. 730
   −499

   Ungroup to get 10 ones? _____

   Ungroup to get 10 tens? _____

2. 950
   −639

   Ungroup to get 10 ones? _____

   Ungroup to get 10 tens? _____

3. 300
   −167

   Ungroup to get 10 ones? _____

   Ungroup to get 10 tens? _____

4. 404
   −188

   Ungroup to get 10 ones? _____

   Ungroup to get 10 tens? _____

5. 420
   −183

   Ungroup to get 10 ones? _____

   Ungroup to get 10 tens? _____

6. 502 − 149 = _____

   Ungroup to get 10 ones? _____

   Ungroup to get 10 tens? _____

© Houghton Mifflin Harcourt Publishing Company

6-10 Name

Remembering

Use the picture graph to answer the questions.

Crayons

Paige									
Tawana									
Colin									

1. Who has the most crayons? _____

2. Who has the fewest crayons? _____

3. How many crayons do they all have together?

[ ] _____
label

Solve the word problem. Use your favorite method.
Make a proof drawing.

4. There are 500 craft sticks in the box.
The art class uses 386 of the craft sticks.
How many craft sticks are left?

[ ] _____
label

---

5. **Stretch Your Thinking** When you are subtracting from a 3-digit number, how do you know if you will need to ungroup?

_____

_____

_____

© Houghton Mifflin Harcourt Publishing Company

6-11

Homework

Name _____

Decide if you need to ungroup. If you need to ungroup, draw a magnifying glass around the top number. Then find the answer.

1. 531
   −434

   Ungroup to get 10 ones? _____

   Ungroup to get 10 tens? _____

2. 579
   −296

   Ungroup to get 10 ones? _____

   Ungroup to get 10 tens? _____

3. 391
   −265

   Ungroup to get 10 ones? _____

   Ungroup to get 10 tens? _____

4. 238 − 177 = _____

   Ungroup to get 10 ones? _____

   Ungroup to get 10 tens? _____

5. Latoya's class picks 572 apples on a field trip. They bring 386 apples home with them. How many apples do they leave?

   [ ] _____
   label

6. Elena had 735 stickers. She gives 427 stickers to her brother. How many stickers does she have left?

   [ ] _____
   label

© Houghton Mifflin Harcourt Publishing Company

6-11 Name

Remembering

Subtract.

1. $\begin{array}{r} 61 \\ -\ 25 \\ \hline \end{array}$

2. $\begin{array}{r} 85 \\ -\ 34 \\ \hline \end{array}$

3. $\begin{array}{r} 93 \\ -\ 24 \\ \hline \end{array}$

4. $\begin{array}{r} 52 \\ -\ 23 \\ \hline \end{array}$

5. $\begin{array}{r} 91 \\ -\ 54 \\ \hline \end{array}$

Read the picture graph.
Write the number. Ring *more* or *fewer*.

Number of Marbles

Ling	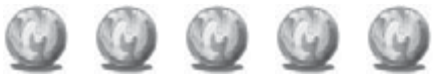
Sean	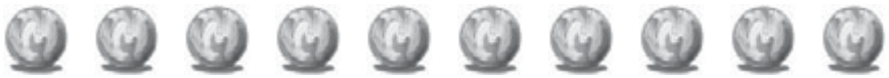
Maya	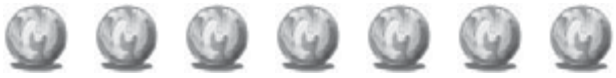

6. Sean has ☐ *more* *fewer* marbles than Ling.

7. Maya needs ☐ *more* *fewer* marbles to have as many marbles as Sean.

Decide if you need to ungroup. If you need to ungroup, draw a magnifying glass around the top number. Then find the answer.

8. $\begin{array}{r} 863 \\ -\ 245 \\ \hline \end{array}$

Ungroup to get 10 ones? _____

Ungroup to get 10 tens? _____

9. **Stretch Your Thinking** Write and solve a subtraction exercise in which you need to ungroup two times.

© Houghton Mifflin Harcourt Publishing Company

6-12 Name

Homework

Decide if you need to ungroup. If you need to ungroup, draw a magnifying glass around the top number. Then find the answer.

1. 630
   − 318

   Ungroup to get 10 ones? _____

   Ungroup to get 10 tens? _____

2. 931
   − 845

   Ungroup to get 10 ones? _____

   Ungroup to get 10 tens? _____

3. 407
   − 274

   Ungroup to get 10 ones? _____

   Ungroup to get 10 tens? _____

4. 498
   − 276

   Ungroup to get 10 ones? _____

   Ungroup to get 10 tens? _____

5. Jamal has 590 craft sticks. He uses 413 craft sticks to make a building. How many craft sticks does he have left?

   [ ] _____
   label

6. On Saturday, 290 people go to the roller skating rink. 184 of them are adults. How many are children?

   [ ] _____
   label

© Houghton Mifflin Harcourt Publishing Company

6-12 Name

Remembering

Under each picture, write the total amount of money so far. Then write the total using $.

1.

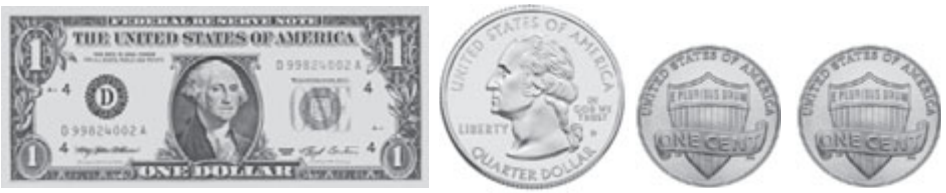

100¢ 25¢ 1¢ 1¢

_____ _____ _____ _____ $ ___.___ ___
total

Make a drawing. Write an equation. Solve.

2. Jiao has some beads. Then she buys 35 more beads. Now she has 73 beads. How many beads did Jiao start with?

☐ _____
label

Decide if you need to ungroup. If you need to ungroup, draw a magnifying glass around the top number. Then find the answer.

3. 537
− 168

Ungroup to get 10 ones? _____

Ungroup to get 10 tens? _____

4. **Stretch Your Thinking** What 3-digit number would need no ungrouping to subtract from? Explain.

_____

_____

© Houghton Mifflin Harcourt Publishing Company

6-13

Homework

Name _____

Decide if you need to add or subtract. Use the opposite operation to check your answer.

1. $\begin{array}{r} 184 \\ +\,433 \\ \hline \end{array}$

2. $\begin{array}{r} 552 \\ -\,399 \\ \hline \end{array}$

3. $\begin{array}{r} 328 \\ -\,119 \\ \hline \end{array}$

4. $\begin{array}{r} 288 \\ +\,294 \\ \hline \end{array}$

5. 967 − 548 = _____

6. 474 − 355 = _____

© Houghton Mifflin Harcourt Publishing Company

6-13 Name

Remembering

Use the bar graph to complete the sentences.

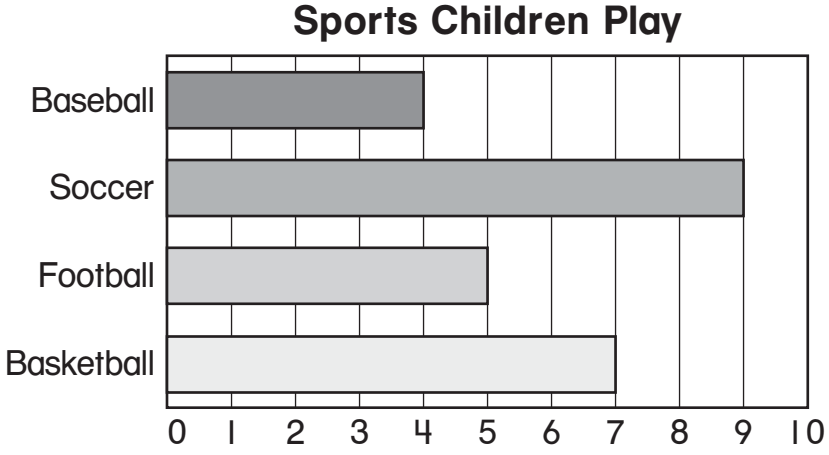

1. Four fewer children play _____ than soccer.

2. Eleven children play _____ or _____.

Decide if you need to ungroup. If you need to ungroup, draw a magnifying glass around the top number. Then find the answer.

3. $\begin{array}{r} 427 \\ -\ 159 \\ \hline \end{array}$

Ungroup to get 10 ones? _____

Ungroup to get 10 tens? _____

4. **Stretch Your Thinking** Explain why you can check subtraction by adding.

_____

_____

_____

© Houghton Mifflin Harcourt Publishing Company

6-14 Homework

Name _____

Solve each word problem.

1. Mario buys 98 plastic cups. He gives 29 to the art teacher. How many cups does he have left?

_____ _____
label

2. Joel collects baseball cards. He has 568 cards. Then he buys 329 more at a yard sale. How many cards does he have now?

_____ _____
label

3. A bird collects 392 sticks to build a nest. Then the bird collects 165 more. How many sticks does the bird collect?

_____ _____
label

4. There are 765 books in the school library. 259 are paperback, and the rest are hardcover. How many hardcover books are there in the school library?

_____ _____
label

© Houghton Mifflin Harcourt Publishing Company

6-14 Name

Remembering

Make a drawing. Write an equation. Solve the problem.

1. There are some children in the class. 8 are girls and 9 are boys. How many children are in the class?

☐ _____
label

Estimate and then measure each side.
Then find the distance around the triangle.

2.

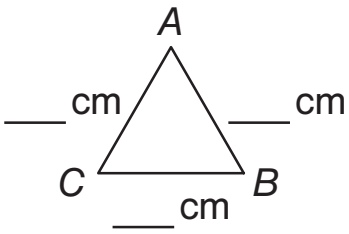

a. Complete the table.

Side	Estimate	Measure
AB		
BC		
CA		

b. Find the distance around the triangle.

_____ cm + _____ cm + _____ cm = _____ cm

Decide if you need to add or subtract. Use the opposite operation to check your answer.

3. $\begin{array}{r} 683 \\ -\ 145 \\ \hline \end{array}$

4. $\begin{array}{r} 257 \\ +\ 369 \\ \hline \end{array}$

5. **Stretch Your Thinking** Write and solve a subtraction word problem with an answer greater than 500 pennies.

_____

_____

_____

© Houghton Mifflin Harcourt Publishing Company

6-15

Homework

Name _____

The table shows the number of children who take part in different after school activities.

Use the table to solve the word problems. **Show your work.**

After School Activities	
Activity	**Number of Children**
Art Club	378
Music Lessons	205
Sports	204
Dance Class	105
Science Club	217

1. One hundred seventeen girls take music lessons after school. How many boys take music lessons?

☐ _____
label

2. How many fewer children signed up for music and dance than signed up for the art club?

☐ _____
label

3. Write a word problem using data from the table. Solve the problem.

_____

_____

_____

© Houghton Mifflin Harcourt Publishing Company

6-15 Name

Remembering

Estimate and then measure each side.
Then find the distance around the rectangle.

1.

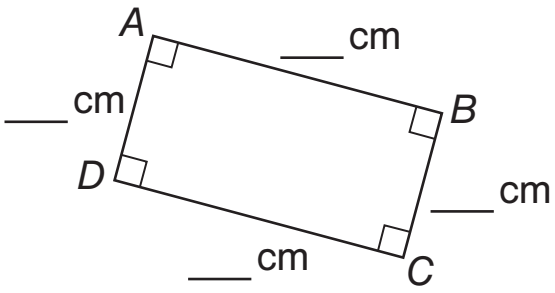

a. Complete the table.

Side	Estimate	Measure
AB		
BC		
CD		
DA		

b. Find the distance around the rectangle.

_____ cm + _____ cm + _____ cm + _____ cm = _____ cm

Solve the word problem.

2. The store has 374 CDs. A box with 258 CDs arrives at the store. How many CDs does the store have now?

☐ _____
label

3.

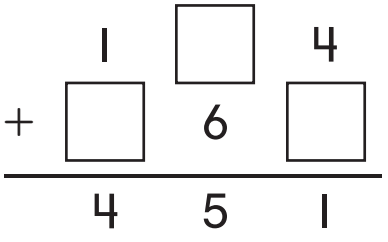

Stretch Your Thinking Fill in the digits to complete the addition exercise.

© Houghton Mifflin Harcourt Publishing Company

7-1 Homework

Name _____

Write how many in each row and in each column.
Then write two equations for each array.

1.

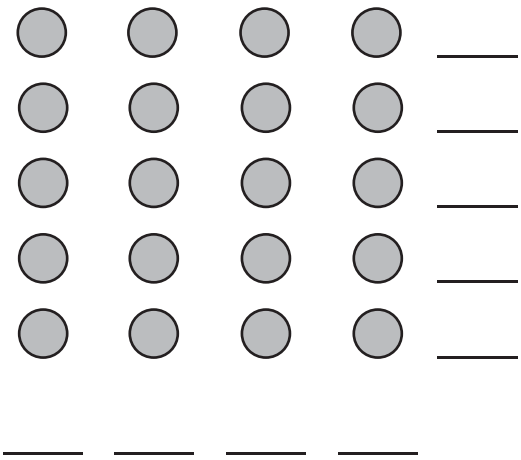

_____ _____ _____ _____

_____

_____

2.

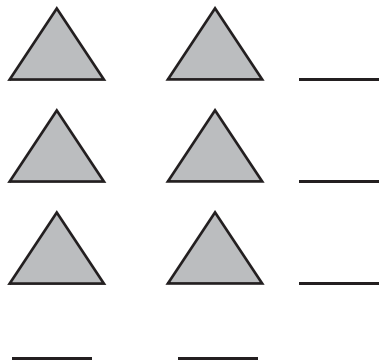

_____ _____

_____

_____

Measure in centimeters. Draw rows and columns.
Write the number of small squares.

3.

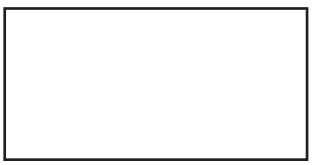

_____ squares

4.

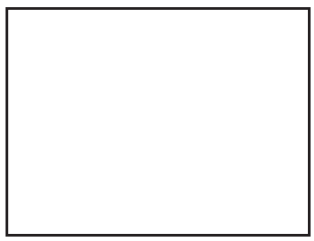

_____ squares

5.

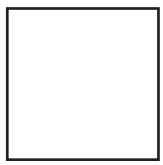

_____ squares

© Houghton Mifflin Harcourt Publishing Company

7-1 Name _____

Remembering

Make a matching drawing or draw comparison bars.
Solve the problem.

1. Al has 8 grapes. Erin has 6 more grapes than Al. How many grapes does Erin have?

☐ _____
label

Read the picture graph.
Write the number. Ring *more* or *fewer.*

Number of Books

David	
Tiffany	
Pedro	

2. Tiffany has ☐ *more* *fewer* books than David.

3. Pedro has ☐ *more* *fewer* books than Tiffany.

Count by tens. Write the numbers.

4. 650 _____ _____ _____ _____ _____ _____ _____ 730

5. **Stretch Your Thinking** Draw three different arrays that show 12.

© Houghton Mifflin Harcourt Publishing Company

7-2

Homework

Name _____

1.

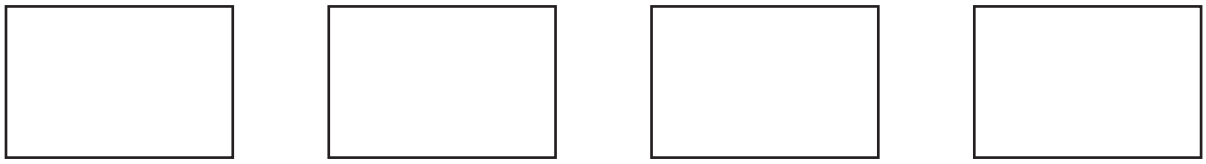

Make 2 halves. Show different ways.
   Shade half of each rectangle.

2.

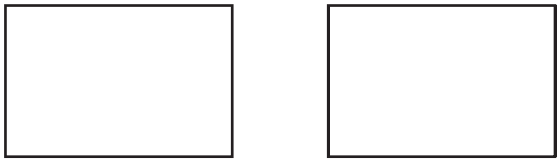

Make 3 thirds. Show different ways.
   Shade a third of each rectangle.

3.

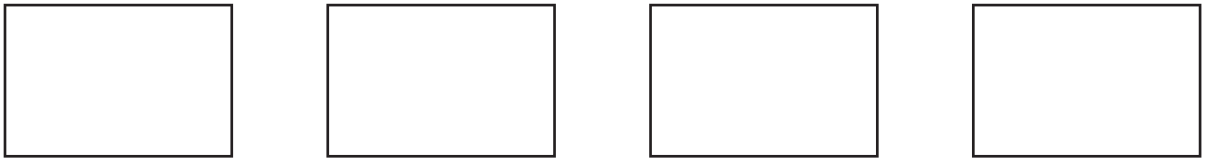

Make 4 fourths. Show different ways.
   Shade a fourth of each rectangle.

4.

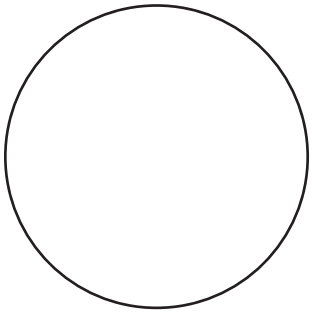

Make 2 halves.
   Shade half of
   the circle.

5.

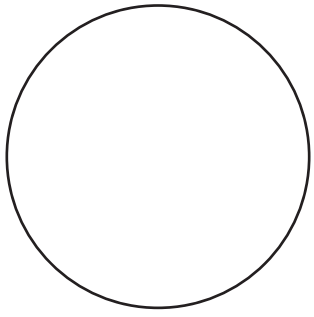

Make 3 thirds.
   Shade a third of
   the circle.

6.

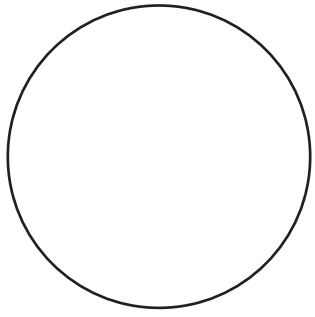

Make 4 fourths.
   Shade a fourth of
   the circle.

© Houghton Mifflin Harcourt Publishing Company

Name _____

Remembering

Add.

1. $\begin{array}{r} 73 \\ +\ 19 \\ \hline \end{array}$

2. $\begin{array}{r} 53 \\ +\ 46 \\ \hline \end{array}$

3. $\begin{array}{r} 68 \\ +\ 23 \\ \hline \end{array}$

4. $\begin{array}{r} 27 \\ +\ 35 \\ \hline \end{array}$

5. $\begin{array}{r} 46 \\ +\ 39 \\ \hline \end{array}$

Write how many in each row and in each column.
Then write two equations for each array.

6.

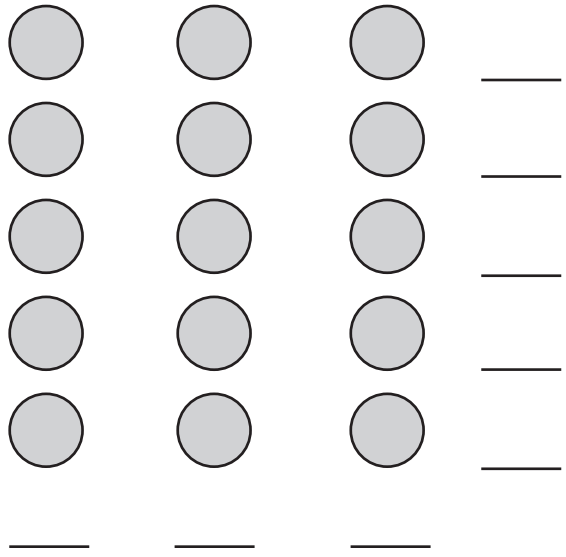

_____

_____

7.

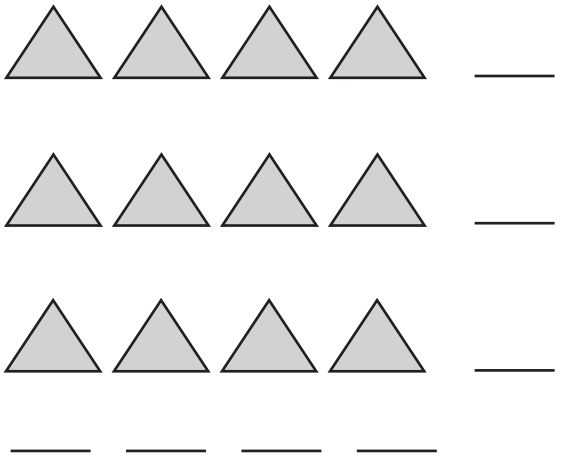

_____

_____

8. **Stretch Your Thinking** Draw a rectangle. Show 4 fourths that are all the same-size triangles, but not all the same shape.

© Houghton Mifflin Harcourt Publishing Company

7-3 Name

Homework

Solve. **Show your work.**

1. Becky's garden is 21 meters wide. Jerry's garden is 17 meters wide. How much wider is Becky's garden than Jerry's garden?

☐ _____ unit

2. Hannah's painting is 39 inches long. She adds 12 inches to it. How long is the painting now?

☐ _____ unit

Use the number line diagram to add or subtract.

3.

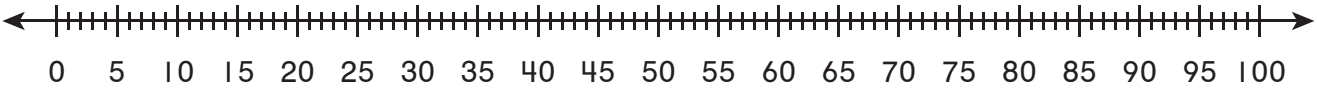

Loop 28 and 56. Loop the difference *D*.

How long is it? _____

4.

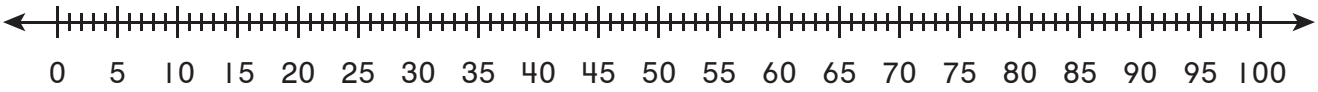

Loop 48. Add 15 to it. Loop the total *T*.

How long is it? _____

© Houghton Mifflin Harcourt Publishing Company

7-3 Name

Remembering

Add.

1. 14 + 46 + 62 + 39 = ☐

2.

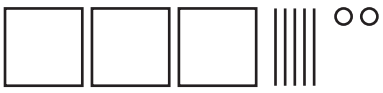

Count the hundreds, tens, and ones.

Write the total.

_____ Hundreds _____ Tens _____ Ones Total _____

3.

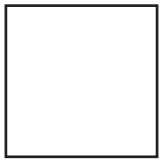

Make 2 halves.

4.

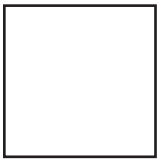

Make 3 thirds.

5.

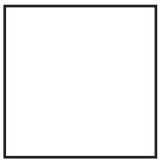

Make 4 fourths.

6. **Stretch Your Thinking** Write a subtraction word problem that has the answer *6 feet*.

_____

_____

_____

_____

© Houghton Mifflin Harcourt Publishing Company

7-4

Homework

Name _____

Solve. **Show your work.**

1.

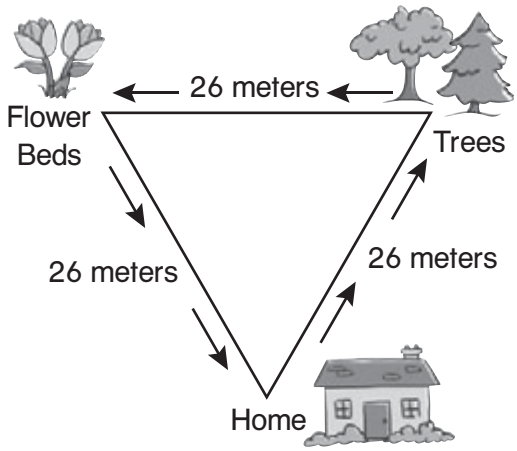

Here is the path Fluffy took on her walk today. How many meters did she walk?

_____ unit

2.

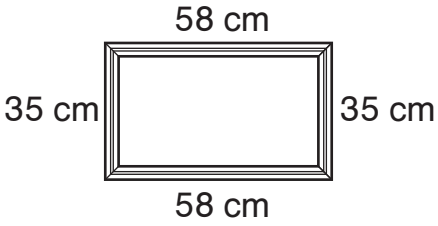

Colin wants to decorate a picture frame with gold ribbon. How long should the ribbon be if he wants to put ribbon around the whole frame?

_____ unit

3.

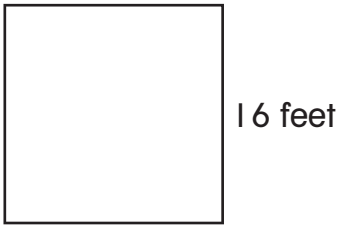

Here is a top view drawing of the new sandbox for the park. Each side is 16 feet long. A border runs along the edge. How long is the border?

_____ unit

© Houghton Mifflin Harcourt Publishing Company

7-4 Name

Remembering

Subtract.

1. 200
   − 41

2. 200
   − 55

3. 200
   − 87

Write the time in two different ways.

4. 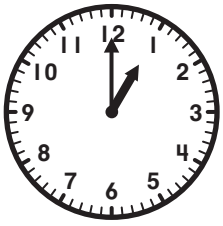

_____ o'clock

:

5. 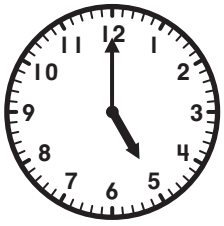

_____ o'clock

:

6. 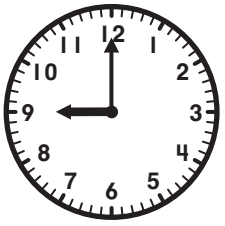

_____ o'clock

:

Solve. **Show your work.**

7. Jen's paper is 30 cm long. She cuts 12 cm from the bottom of the paper. How long is her paper now?

_____ unit

8. **Stretch Your Thinking** Michael has a triangle-shaped flower bed. The distance around the flower bed is 58 feet. What could be the length of each side?

_____

_____

© Houghton Mifflin Harcourt Publishing Company

7-5 Name

Homework

Represent each equation on the number line diagram.
Then find the difference or the total.

1.

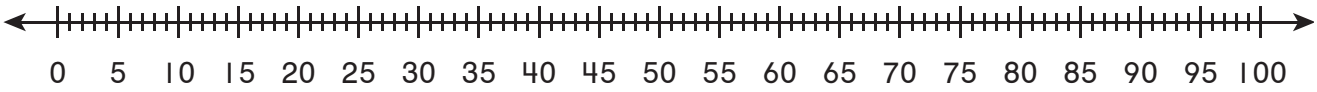

$56 + \square = 94$

2.

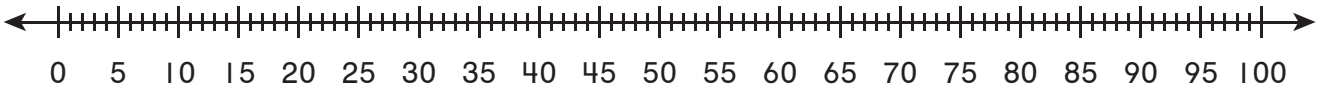

$34 + 47 = \square$

3.

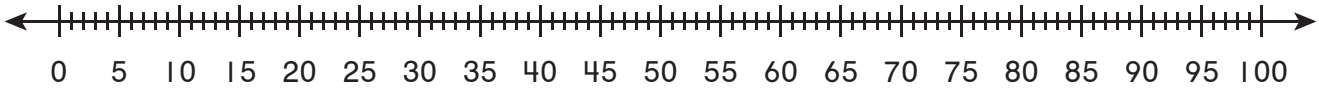

$\square + 31 = 69$

4.

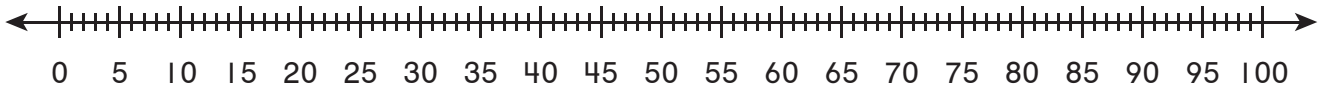

$42 + 29 = \square$

© Houghton Mifflin Harcourt Publishing Company

Name _____

Remembering

Solve. Rewrite the 100 or make a drawing. Add to check your answer.

Show your work.

1. Brian sees 100 cars in the parking lot. 36 of the cars leave. How many cars are still in the parking lot?

_____ _____
label

Solve.

2.

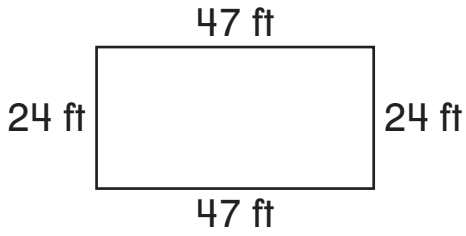

Mr. Kensey is putting a fence around his garden. How much fencing will he need if he wants to put a fence around the whole garden?

_____ _____
unit

3.

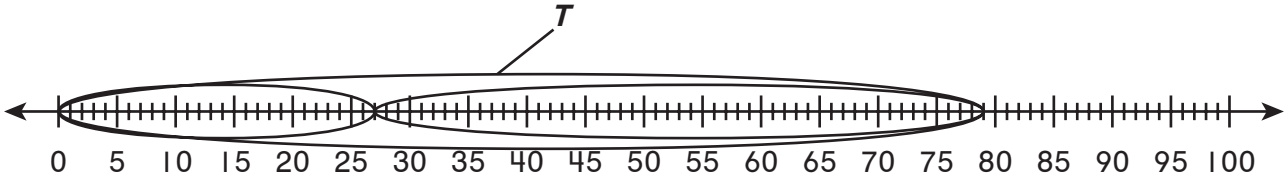

Stretch Your Thinking What equation is shown by this number line?

_____

© Houghton Mifflin Harcourt Publishing Company

7-6

Homework

Name _____

1.

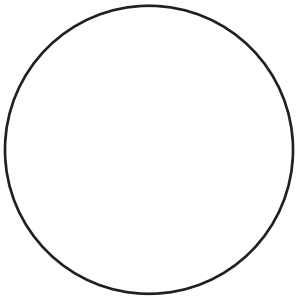

Show 2 halves.

2.

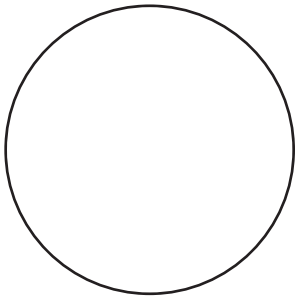

Show 3 thirds.

3.

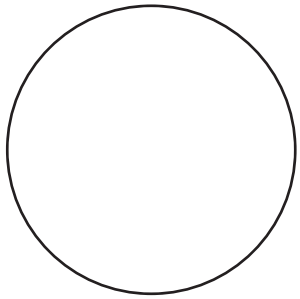

Show 4 fourths.

Roberto, Niko, and Maya each buy a pizza.
All their pizzas are the same size.

- Roberto cuts his pizza into 2 equal parts.
- Niko cuts his pizza into 3 equal parts.
- Maya cuts her pizza into 4 equal parts.

4. Roberto eats 2 halves and Maya eats 4 fourths.
Do they eat the same amount? Explain.

_____

_____

_____

5. Is half of Roberto's pizza greater than, less than, or equal to a third of Maya's pizza? Explain.

_____

_____

_____

© Houghton Mifflin Harcourt Publishing Company

7-6 Name

Remembering

Subtract.

1. $\begin{array}{r} 73 \\ -\ 45 \\ \hline \end{array}$ 2. $\begin{array}{r} 91 \\ -\ 37 \\ \hline \end{array}$ 3. $\begin{array}{r} 68 \\ -\ 34 \\ \hline \end{array}$ 4. $\begin{array}{r} 83 \\ -\ 18 \\ \hline \end{array}$ 5. $\begin{array}{r} 50 \\ -\ 37 \\ \hline \end{array}$

Estimate and then measure each side.
Then find the distance around the triangle.

6.

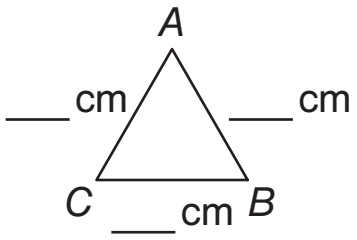

a. Complete the table.

Side	Estimate	Measure
AB		
BC		
CA		

b. Find the distance around the triangle.

_____ cm + _____ cm + _____ cm = _____ cm

Show the equation on the number line diagram.
Then find the difference or the total.

7.

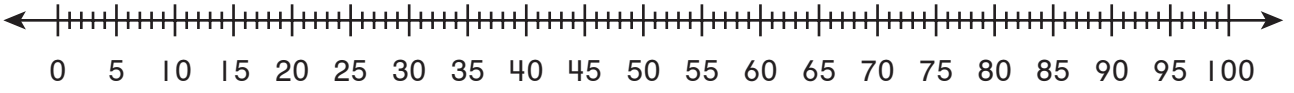

35 + $\square$ = 78

8. **Stretch Your Thinking** Dennis and Tami each make a pizza. Both pizzas are the same size and shape. Dennis eats 4 pieces. Tami eats 2 pieces. Could they each have eaten the same amount? Explain.

_____

_____

© Houghton Mifflin Harcourt Publishing Company